Unit-1

PN Junction Diode & Special Function Electronic Devices

Atomic Structure

An atom is composed of :

- Nucleus (which contains positively charged protons and neutral neutrons)
- Electrons (which are négative charged and that orbit the nucleus)

Valence Electrons

- Electrons are distributed in various shells at different distances from nucleus
- Electron energy increases as shell radius increases.
- Electrons in the outer most Shell are called as valence electrons
- Elements in the period table are grouped according to the number of valence electrons.

Valence Electrons

Table 1.1 A portion of the periodic table

III	IV	V
B	C	
Al	Si	P
Ga	Ge	As

Elemental/Compound Semiconductor

- Silicon (Si) and Germanium (Ge) are in group IV, and are **elemental semiconductors**
- Galium arsenide (GaAs) is a goup III-V **compound semiconductor**

Silicon Crystal

- → At 0°K, each electron is in its lowest possible energy state, and each covalent bounding position is filled.

- →If a small electric field is applied, the electrons will not move → silicon is an **insulator**

Silicon Atom Diagram at 0°K

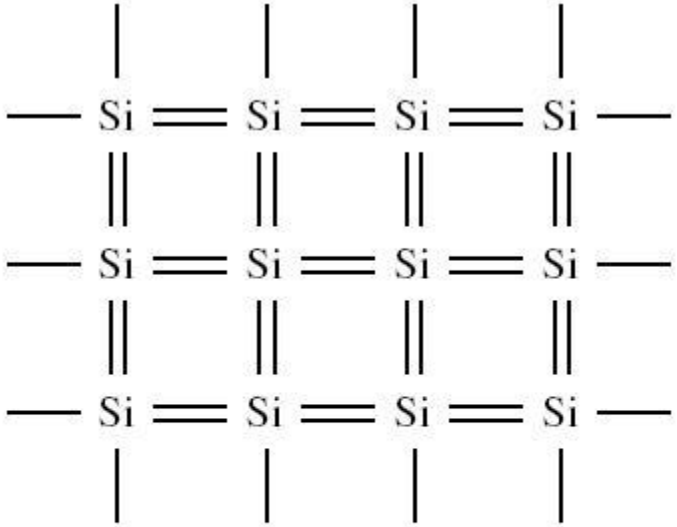

Two-dimensional representation of the silicon crystal at $T = 0\ ^{\circ}\mathrm{K}$

Intrinsic Silicon

- → If the temperature increases, the valence electrons will gain some thermal energy, and breaks free from the covalent bond → It leaves a positively charged hole
- → In order to break from the covalent bond, a valence electron must gain a minimun energy ***Eg***: **Bandgap energy**

Silicon Atom Diagram at Ambiant Temp

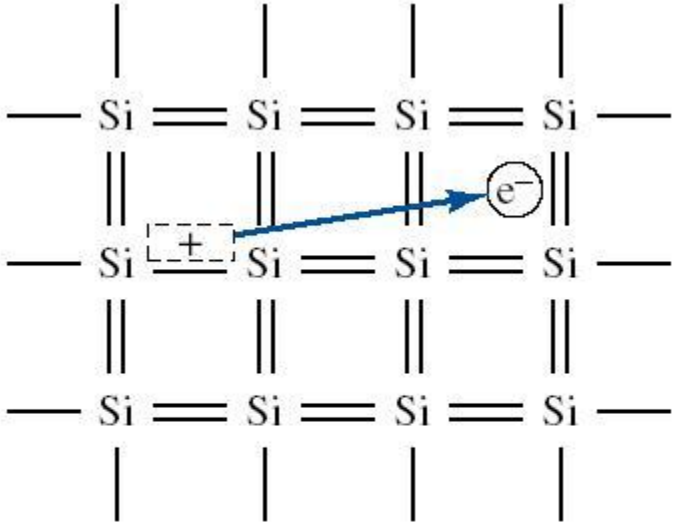

The breaking of
a covalent bond for $T > 0\,^{\circ}\mathrm{K}$

Insulators/Conductors

- Materials that have large bandgap energies (in the range of 3 to 6 electron-volts (eV)) are **insulators**, because at room temperature, essentially no free electron exists in the material
- Materials that contain very large number of free electrons at room temperature are **conductors**

Semiconductors

- → In a semiconductor, the bandgap energy is in the order of 1 eV. The net flow of free electrons causes a current.
- → In a semiconductor, two types of charged particles contribute to the current: the negatively charged electrons and the positively charged holes

Movement of Holes Movement of Holes

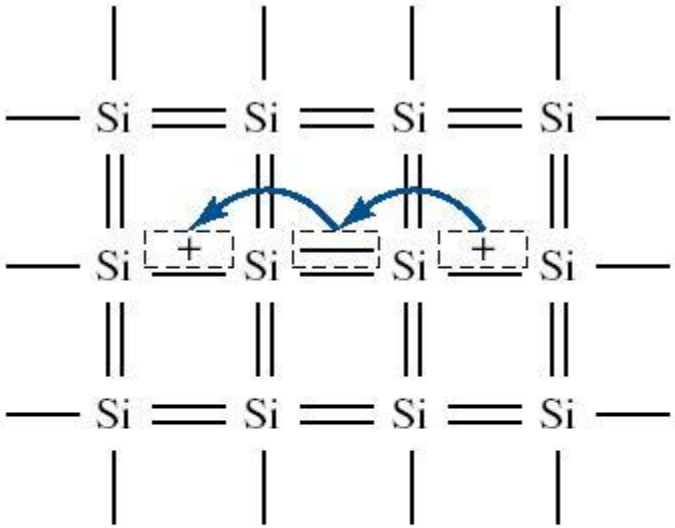

A two- dimensional representation of the silicon crystal showing the movement of the positively charged hole

Semiconductor Constants

- The concentration of electrons and holes directly influence the magnitde of the current
- In an intrinsic semiconductor (a single crystal semiconductor) the densities of holes and electrons are equal.

ni: intrinsic carrier concentration for free electrons (same for holes)

$$n_i = BT^{3/2} e^{\left(\frac{-E_g}{2kT}\right)}$$

B: constant related to specific semiconductor material

Eg: Bandgap energy (eV) T: Temperature (°K)

K: Boltzman Constant (86 E-06 eV/°K)

Semiconductor Constants

Semiconductor constants

Material	E_g (eV)	B ($cm^{-3}\,{}^{\circ}K^{-3/2}$)
Silicon (Si)	1.1	5.23×10^{15}
Gallium arsenide (GaAs)	1.4	2.10×10^{14}
Germanium (Ge)	0.66	1.66×10^{15}

Extrinsic Semiconductor / Doping

- The electron or hole concentration can be greatly increased by adding controlled amounts of certain impurities
- For silicon, it is desirable to use impurities from the group III and V.
- An N-type semiconductor can be created by adding phosphorus or arsenic

Extrinsic Semiconductor / Doping

- The phosphorus (group **V**) atom is called **donor impurity** because it donates an electron that is free to move
- The boron (group **III**) has accepted a valence electron (or donated a hole), it is therefore called **acceptor impurity**

N-Type Semiconductor

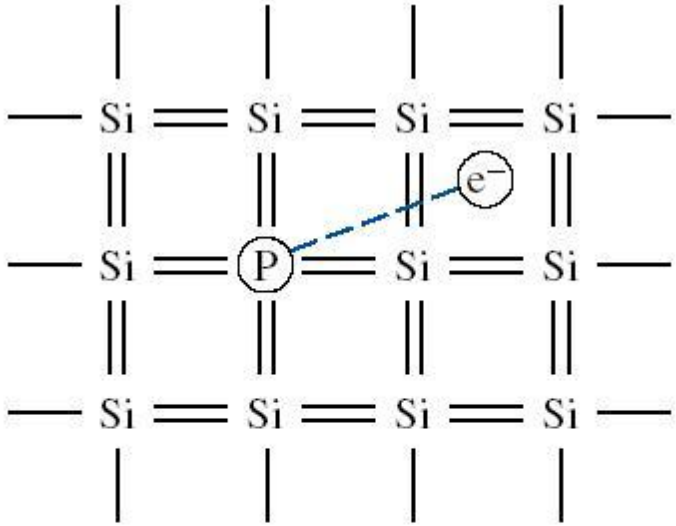

Two-dimensional representation of a silicon lattice doped with a phosphorus atom

P-Type Semiconductor

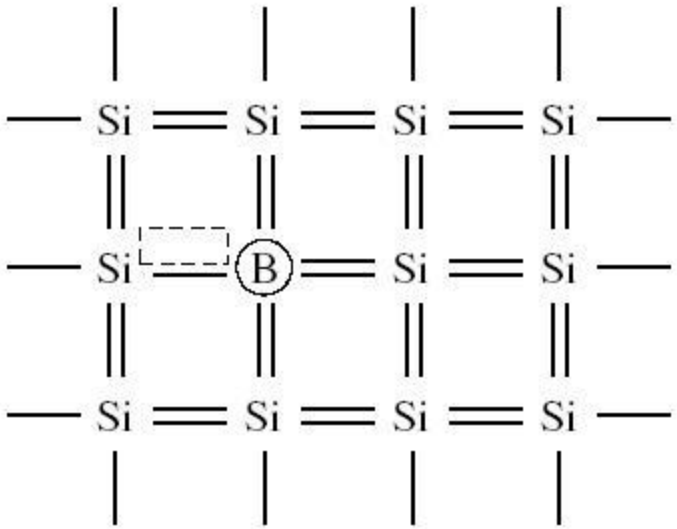

Two-dimensional representation of a silicon lattice doped with a boron atom

Introduction to Semiconductor Devices

Semiconductor p-n junction diodes

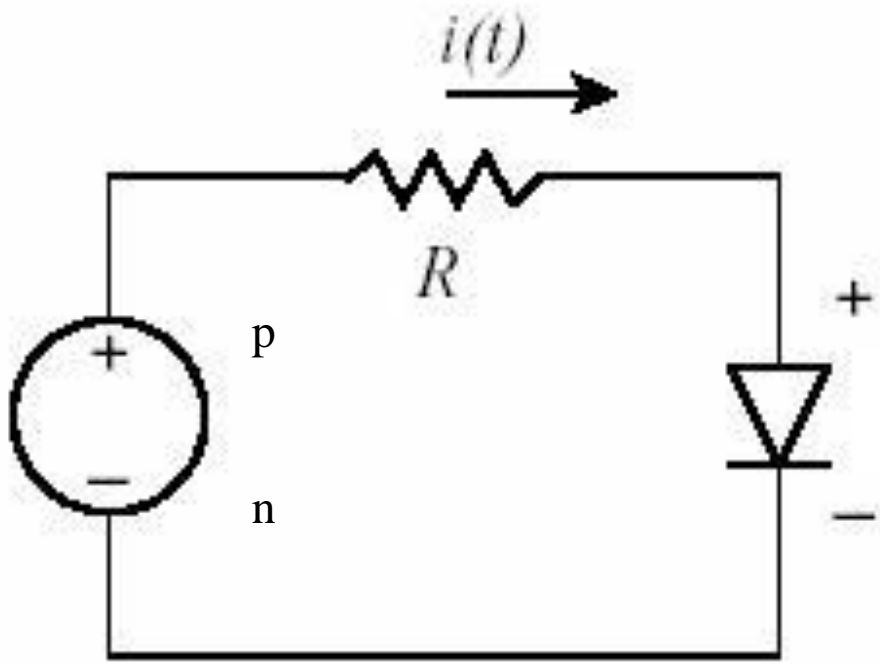

p-n junction formation

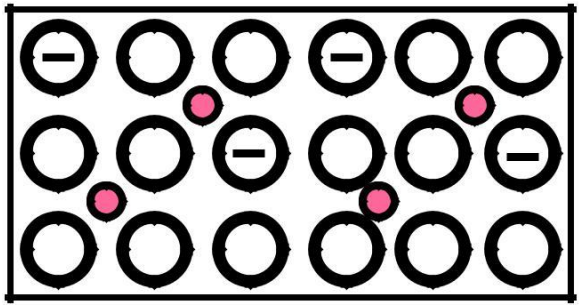

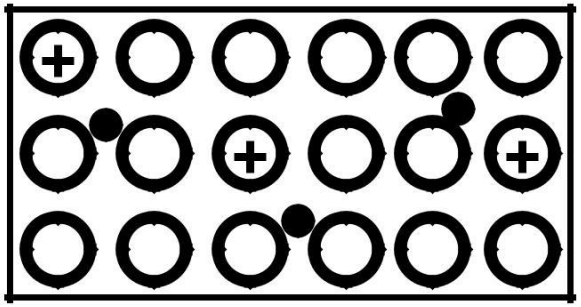

p-type material

Semiconductor material doped with **acceptors**.

Material has high hole concentration

Concentration of free electrons in p-type material is very low.

n-type material

Semiconductor material doped with **donors**.

Material has high concentration of free electrons.

Concentration of holes in n-type material is very low.

p-n junction formation

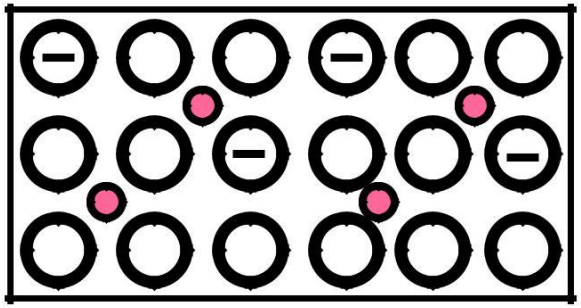

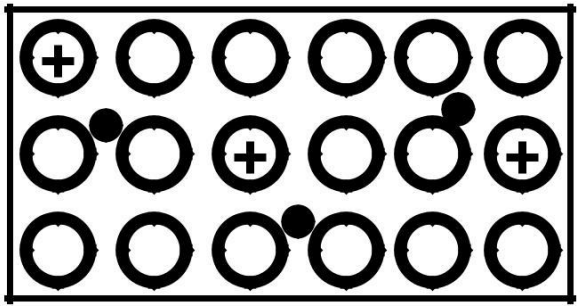

p-type material

Contains NEGATIVELY charged acceptors (immovable) and POSITIVELY charged holes (free).

Total charge = 0

n-type material

Contains POSITIVELY charged donors (immovable) and NEGATIVELY charged free electrons.

Total charge = 0

Diffusion

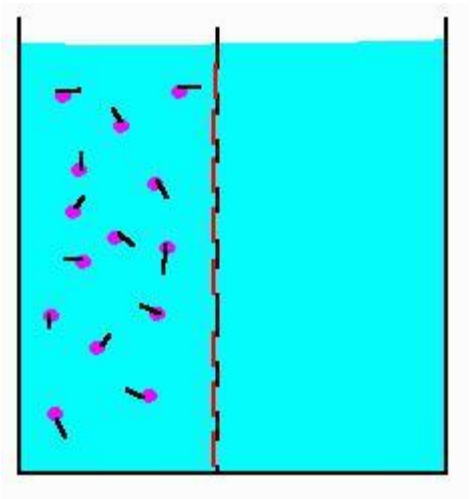

A substance, the purple dots, in solution. A membrane prevents movement of the water and the molecules from crossing from one side of the beaker to the other.

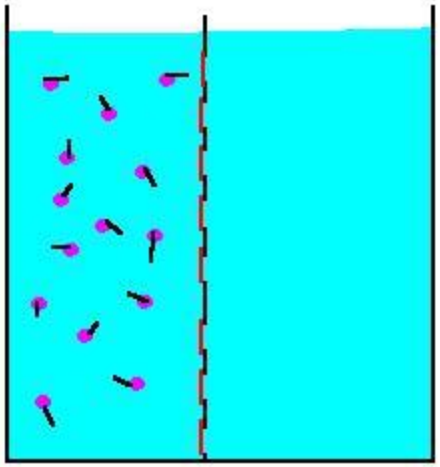

Now that the gates have been opened, the random movements of the molecules have caused, overtime, the number of molecules to be equal on the two sides of the barrier.

Diffusion

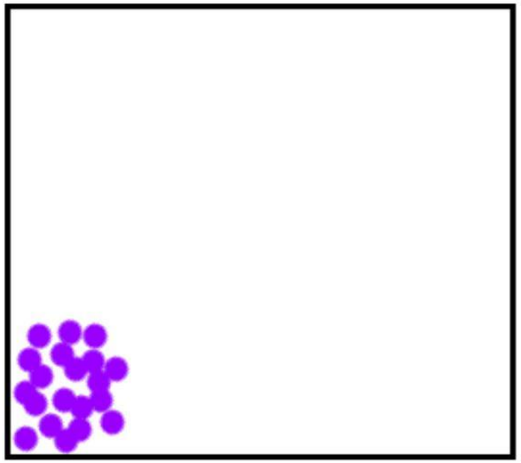

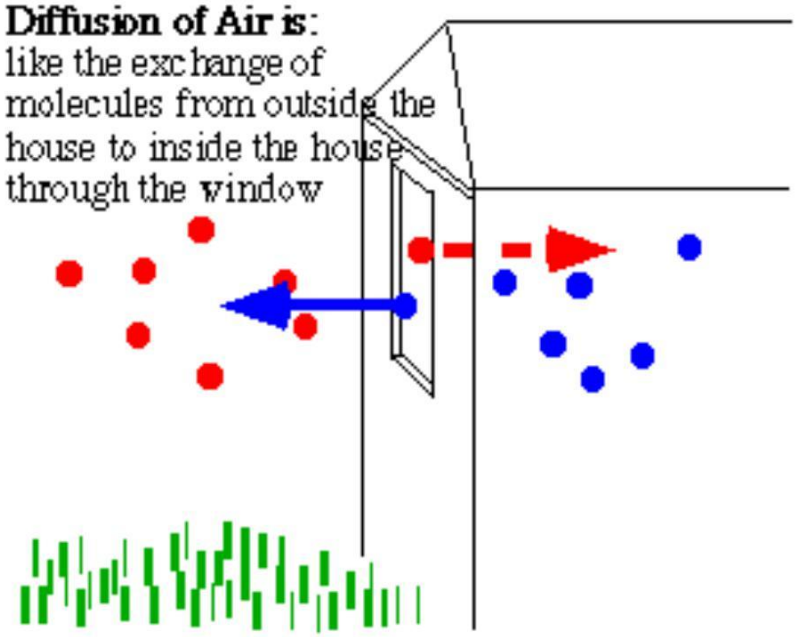

As a result of diffusion, the molecules or other free particles distribute uniformly over the entire volume

p- n junction formation

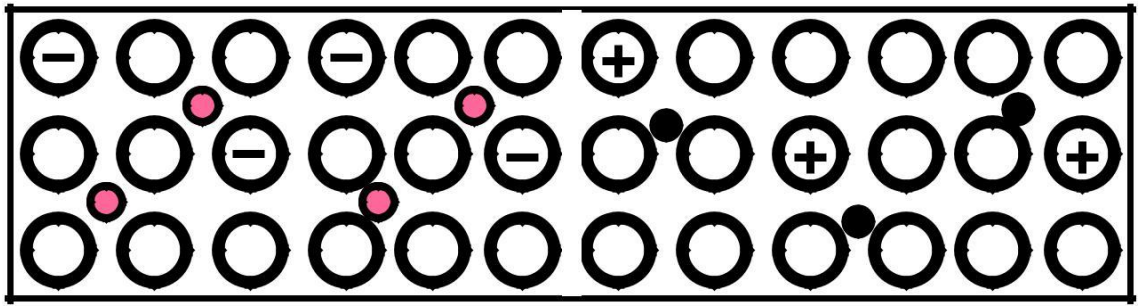

What happens if n- and p-type materials are in close contact?

Being free particles, **electrons** start diffusing from n-type material into p-material

Being free particles, **holes,** too**,** start diffusing from p-type material into n-material

Have they been NEUTRAL particles, eventually all the free electrons and holes had uniformly distributed over the entire compound crystal.

However, every electrons transfers a negative charge (-q) onto the p-side and also leaves an uncompensated (+q) charge of the donor on the n-side.

Every hole creates one positive charge (q) on the n-side and (-q) on the p-side

p- n junction formation

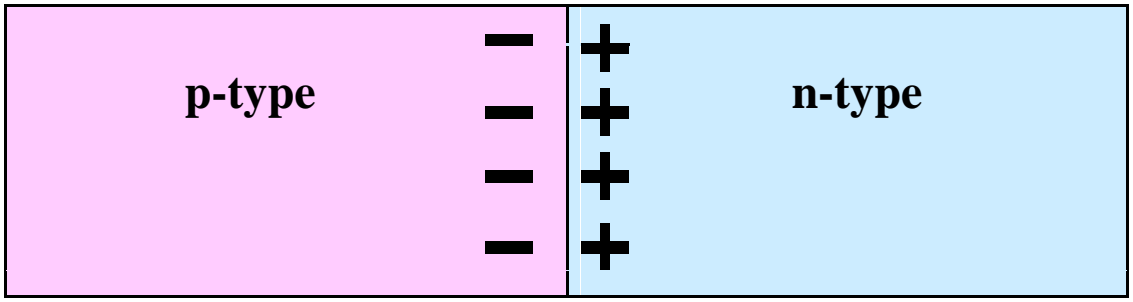

What happens if n- and p-type materials are in close contact?

Electrons and holes remain staying close to the p-n junction because negative and positive charges attract each other.

Negative charge stops electrons from further diffusion

Positive charge stops holes from further diffusion

The diffusion forms a dipole charge layer at the p-n junction interface.

There is a "built-in" VOLTAGE at the p-n junction interface that prevents penetration of electrons into the p-side and holes into the n-side.

p- n junction current – voltage characteristics

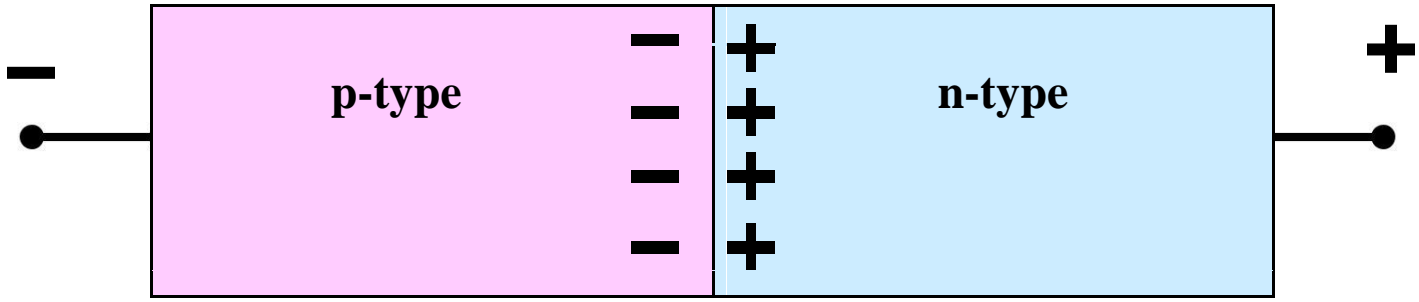

What happens when the voltage is applied to a p-n junction?

The polarity shown, attracts holes to the left and electrons to the right.

According to the **current continuity law,** the current can **only** flow if all the charged particles move forming a closed loop

However, there are very few holes in n-type material and there are very few electrons in the p-type material.
There are very few carriers available to support the current through the junction plane

For the voltage polarity shown, the current is nearly zero

p- n junction current – voltage characteristics

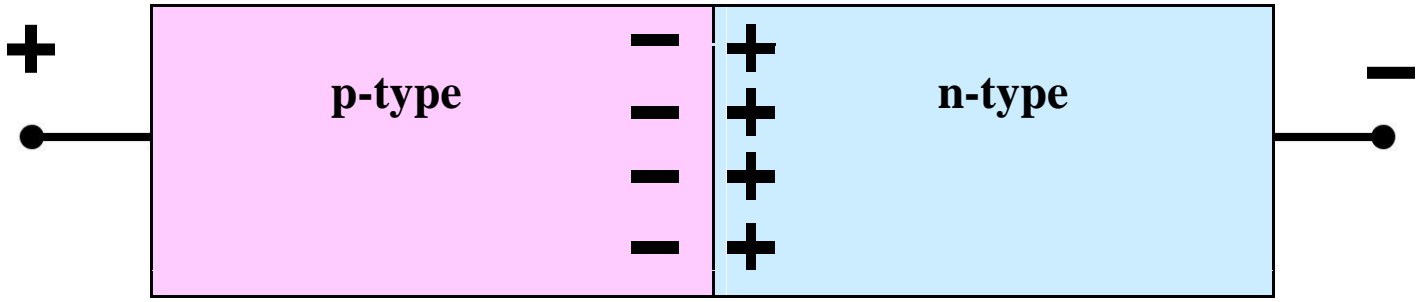

What happens if voltage of opposite polarity is applied to a p-n junction?

The polarity shown, attracts electrons to the left and holes to the right.

There are plenty of electrons in the n-type material and plenty of holes in the p-type material.

There are a lot of carriers available to cross the junction.

When the voltage applied is lower than the built-in voltage, the current is still nearly zero

When the voltage exceeds the built-in voltage, the current can flow through the p-n junction

Diode current – voltage (I-V) characteristics

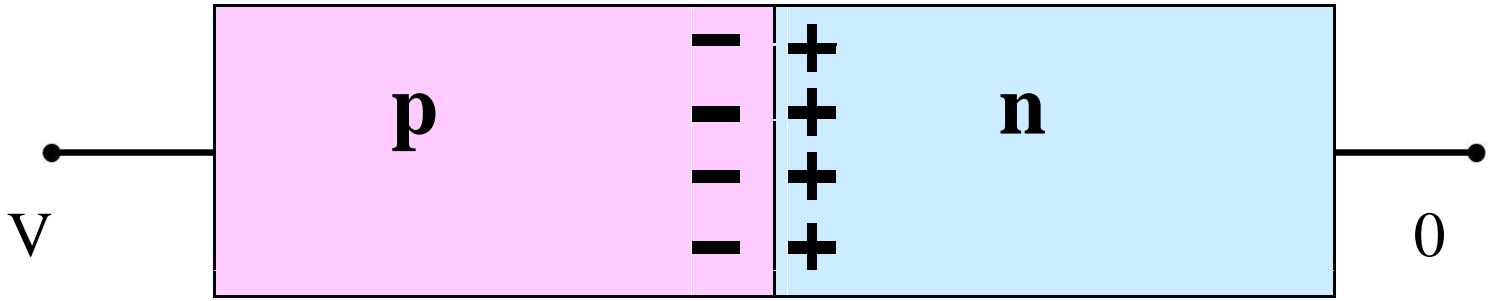

Semiconductor diode consists of a p-n junction with two contacts attached to the p- and n- sides

$$I = I_S \left[\exp\left(\frac{qV}{kT} \right) - 1 \right]$$

I_S is usually a very small current, $I_S \approx 10^{-17} \ldots 10^{-13}$ A

When the voltage V is negative ("reverse" polarity) the exponential term ≈ -1; The diode current is ≈ I_S (very small).

When the voltage V is positive ("forward" polarity) the exponential term increases rapidly with V and the current is high.

Graphing the I-V characteristics of electronic components.

The I-V plot represents is the dependence of the current I through the component on the voltage V across it.

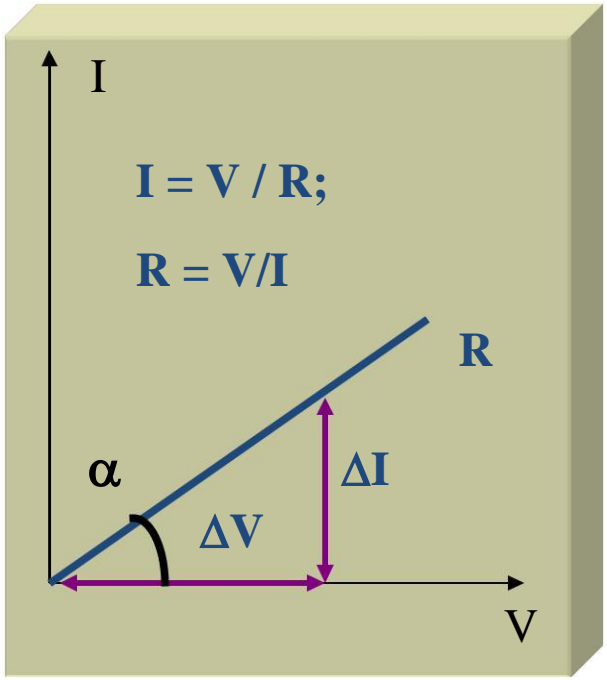

Resistor

$$V = I \times R; => I = \left(\frac{1}{R}\right) \times V$$

$$tg(\alpha) = 1/R$$

The I-V characteristic of the resistor

The I-V characteristic of the diode

$$I = I_S \left[\exp\left[\left(\frac{qV}{kT} \right) \right] - 1 \right]$$

I_S

The experimental I-V characteristic of a Si diode

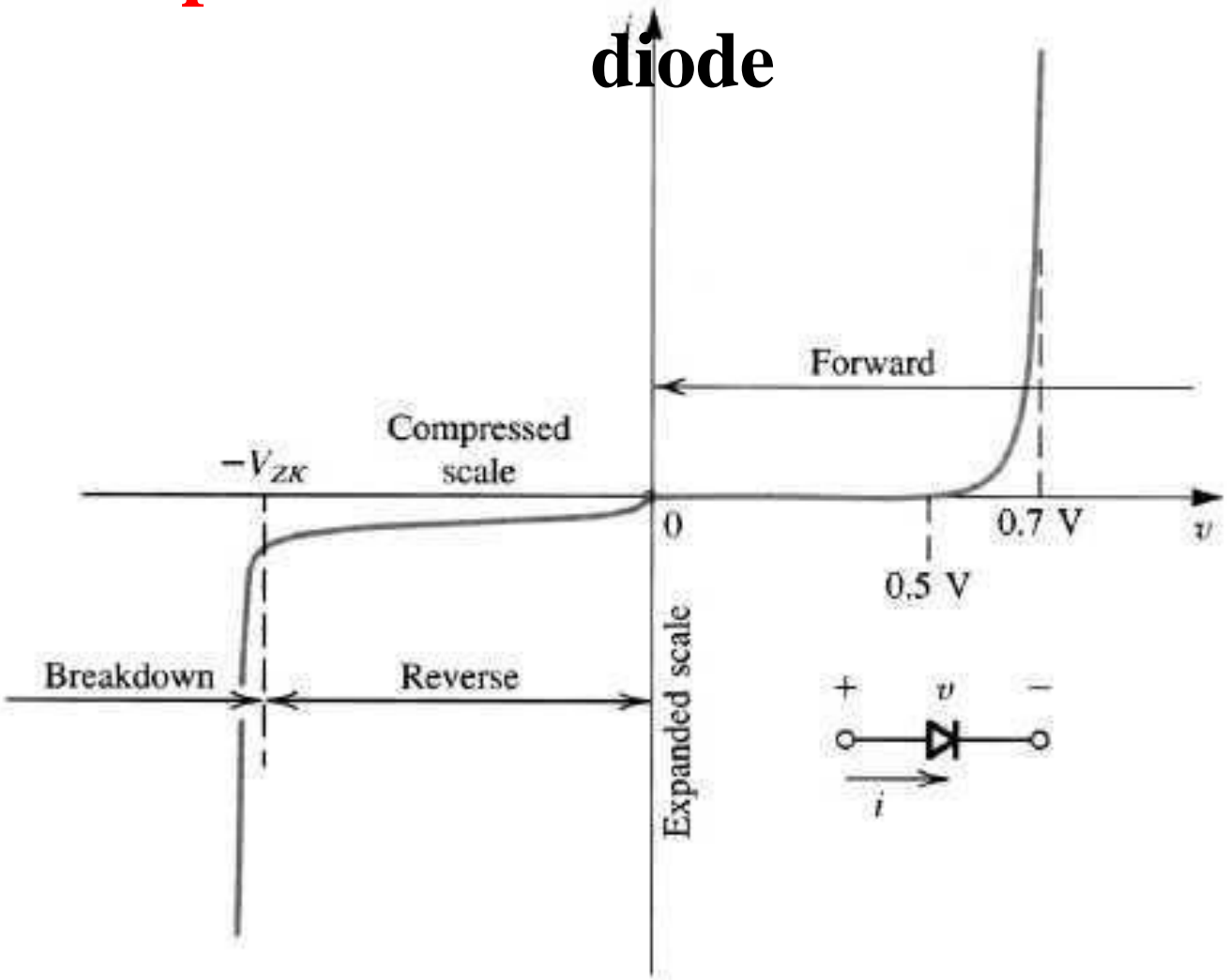

The diode i–v relationship with some scales expanded and others compressed in order to reveal details.

p- n diode circuit notation

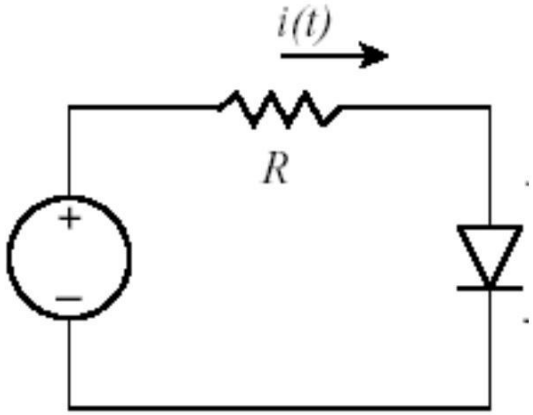

$$I = I(\text{diff.}) - |I(\text{gen.})| = 0 \quad \text{for } V = 0$$

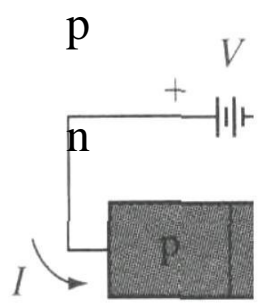

$$I = I_S \exp\left(\frac{qV}{kT}\right) - 1$$

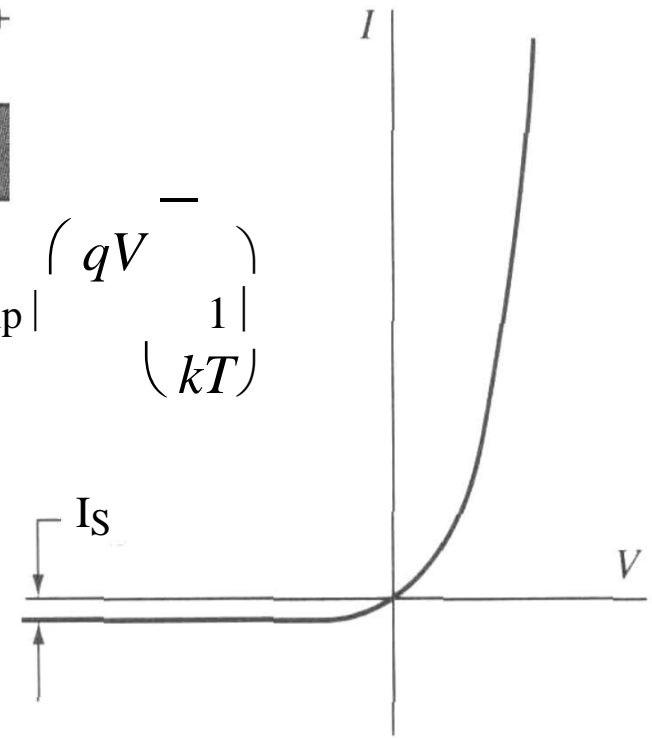

When "plus" is applied to the p-side, the current is high. This voltage polarity is called FORWARD.

When "plus" is applied to the n-side, the current is nearly zero. This voltage polarity is called REVERSE.

p- n diode applications: Light emitters

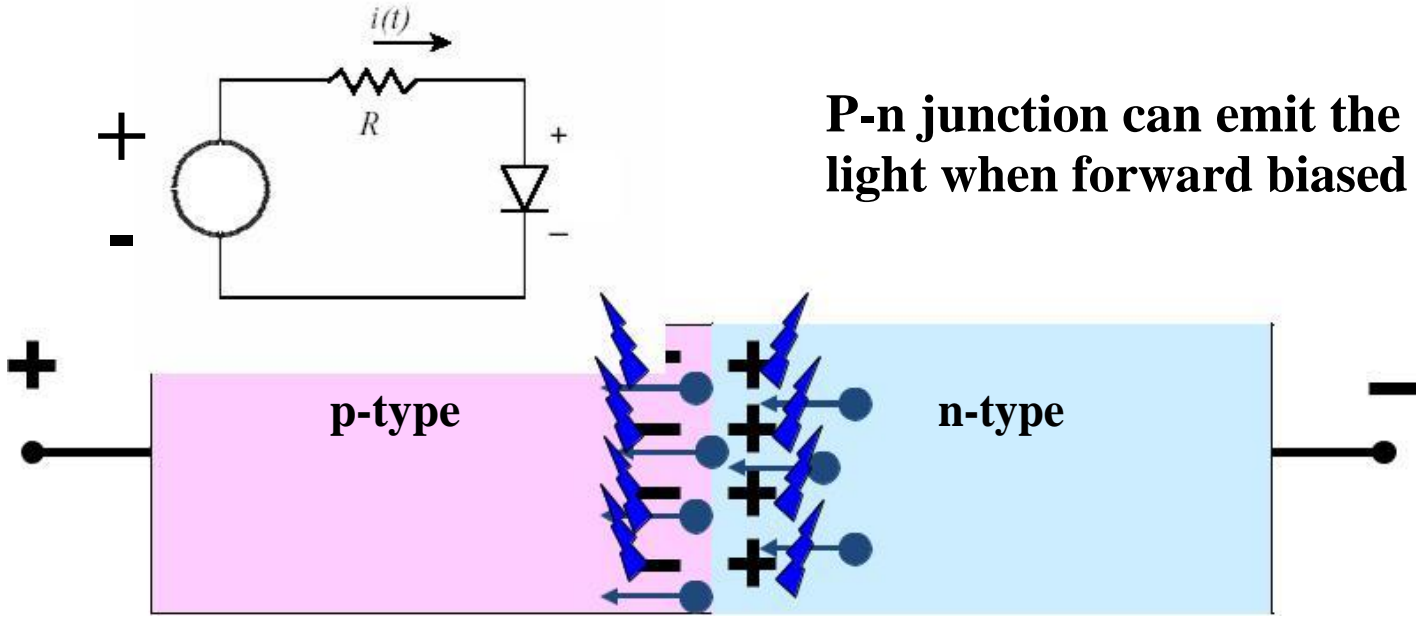

P-n junction can emit the light when forward biased

Electrons drift into p-material and find plenty of holes there. They "RECOMBINE" by filling up the "empty" positions.

Holes drift into n-material and find plenty of electrons there. They also "RECOMBINE" by filling up the "empty" positions.

The energy released in the process of "annihilation" produces

PHOTONS – the particles of light

- +

When the light illuminates the p-n junction, the photons energy RELEASES free electrons and holes.

They are referred to as PHOTO-ELECTRONS and PHOTO-HOLES

The applied voltage separates the photo-carriers attracting electrons toward “plus” and holes toward “minus”

As long as the light is ON, there is a current flowing through the p-n junction

NEGATIVE RESISTANCE DEVICE

- It is a device which exhibits a negative incremental resistance over a limited range of V-I characteristic.
- It is of two types :-

1. Current controllable type : V-I curve is a multi valued function of voltage and single valued function of current .eg:- UJT, p-n-p-n diode
2. Voltage controllable type : V-I curve is a multi valued function of current and single valued function of voltage. eg:- SCS, Tunnel diode

-

TUNNEL DIODE (Esaki Diode)

- It was introduced by Leo Esaki in 1958.
- Heavily-doped p-n junction
  - Impurity concentration is 1 part in 10^3 as compared to 1 part in 10^8 in p-n junction diode
- Width of the depletion layer is very small (about 100 A).
- It is generally made up of Ge and GaAs.
- It shows tunneling phenomenon.

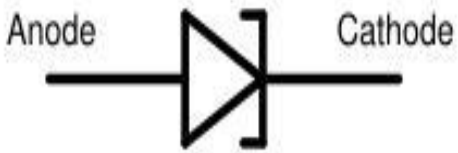

- Circuit symbol of tunnel diode is :

WHAT IS TUNNELING

- **Classically**, carrier must have energy at least equal to potential-barrier height to cross the junction .
- But according to **Quantum mechanics** there is finite probability that it can penetrate through the barrier for a thin width.
- This phenomenon is called **tunneling** and hence the Esaki Diode is know as **Tunnel Diode**.

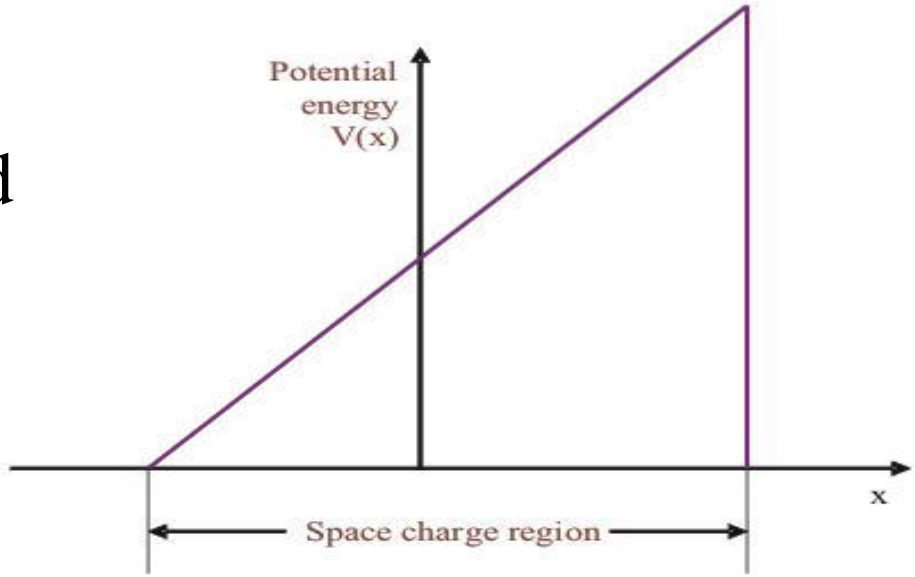

Triangular potential barrier approximation of the potential barrier in the tunnel diode.

CHARACTERISTIC OF TUNNEL DIODE

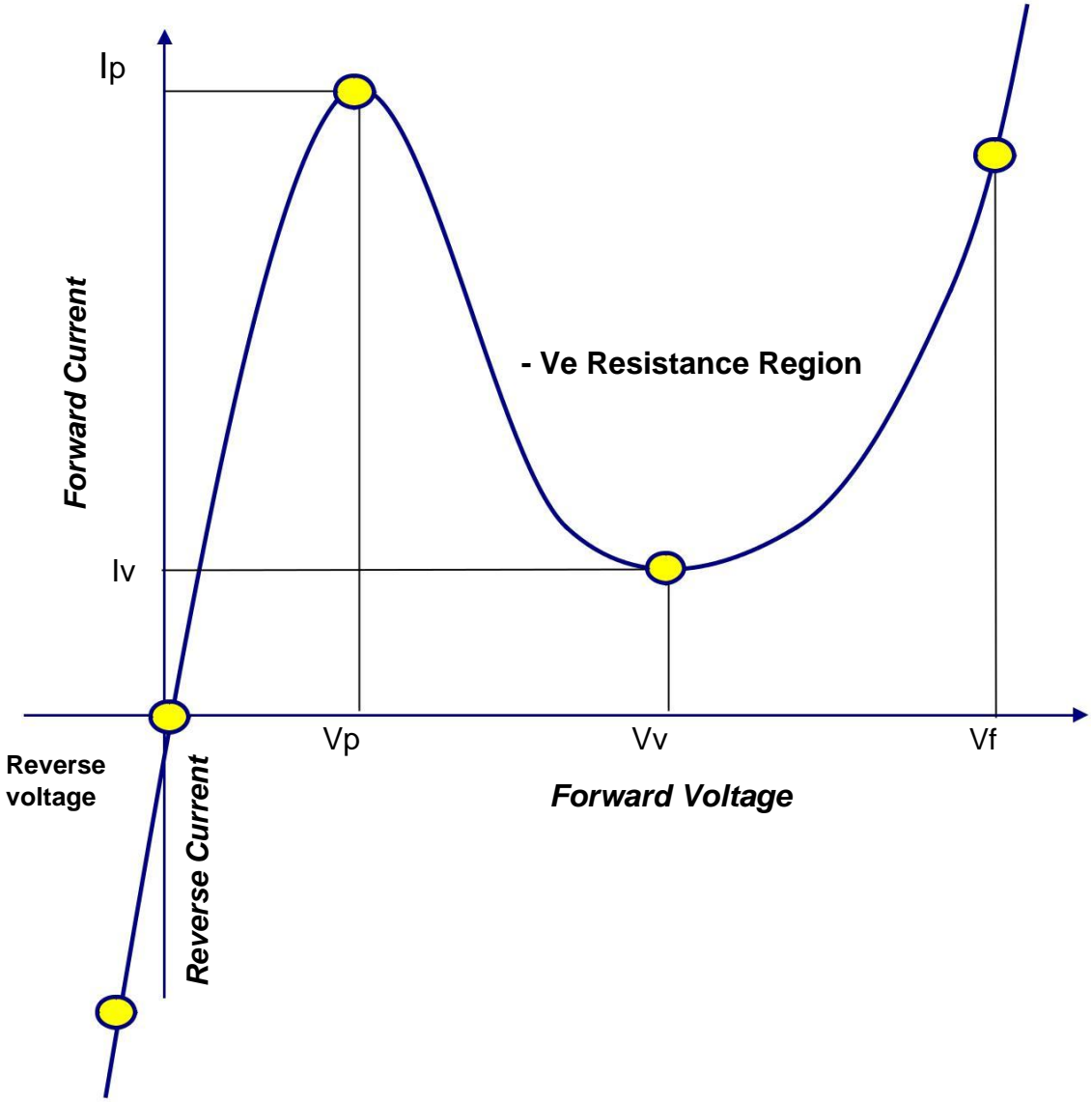

Ip:- Peak Current

Iv :- Valley Current

Vp:- Peak Voltage

Vv:- Valley Voltage

Vf:- Peak Forward Voltage

ENERGY BAND DIAGRAM

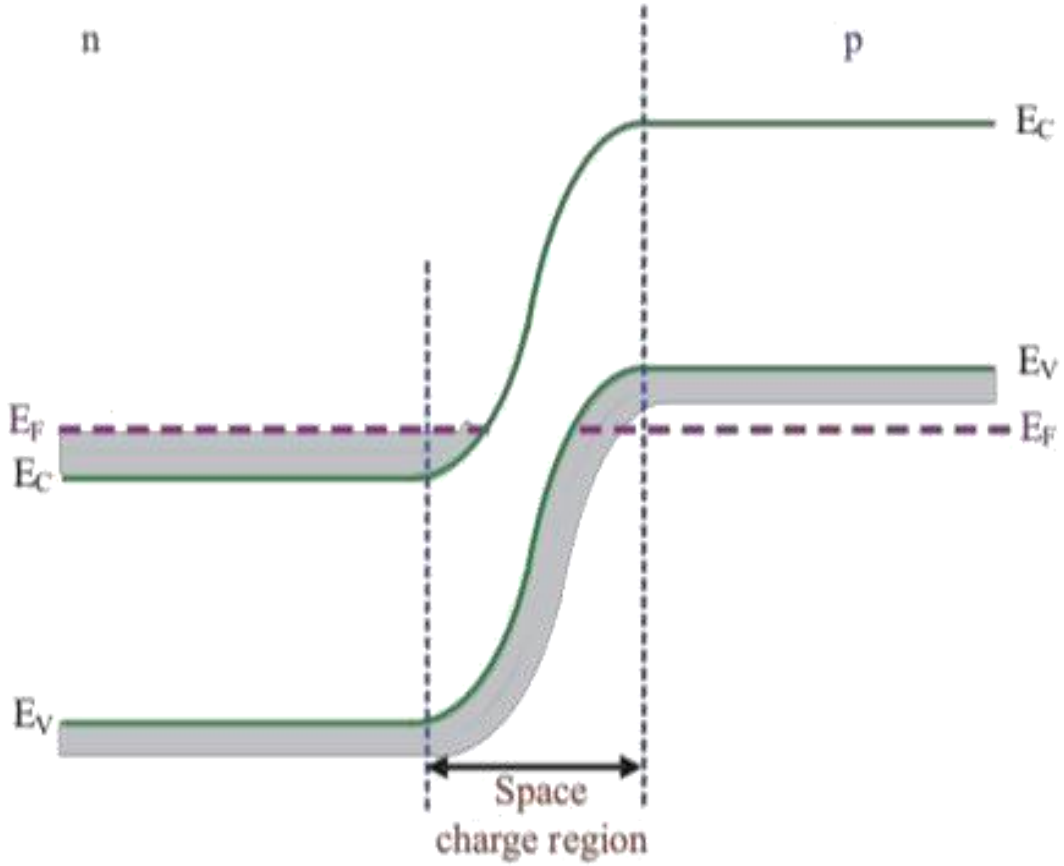

Energy-band diagram of pn junction in thermal equilibrium in which both the n and p region are degenerately doped.

AT ZERO BIAS

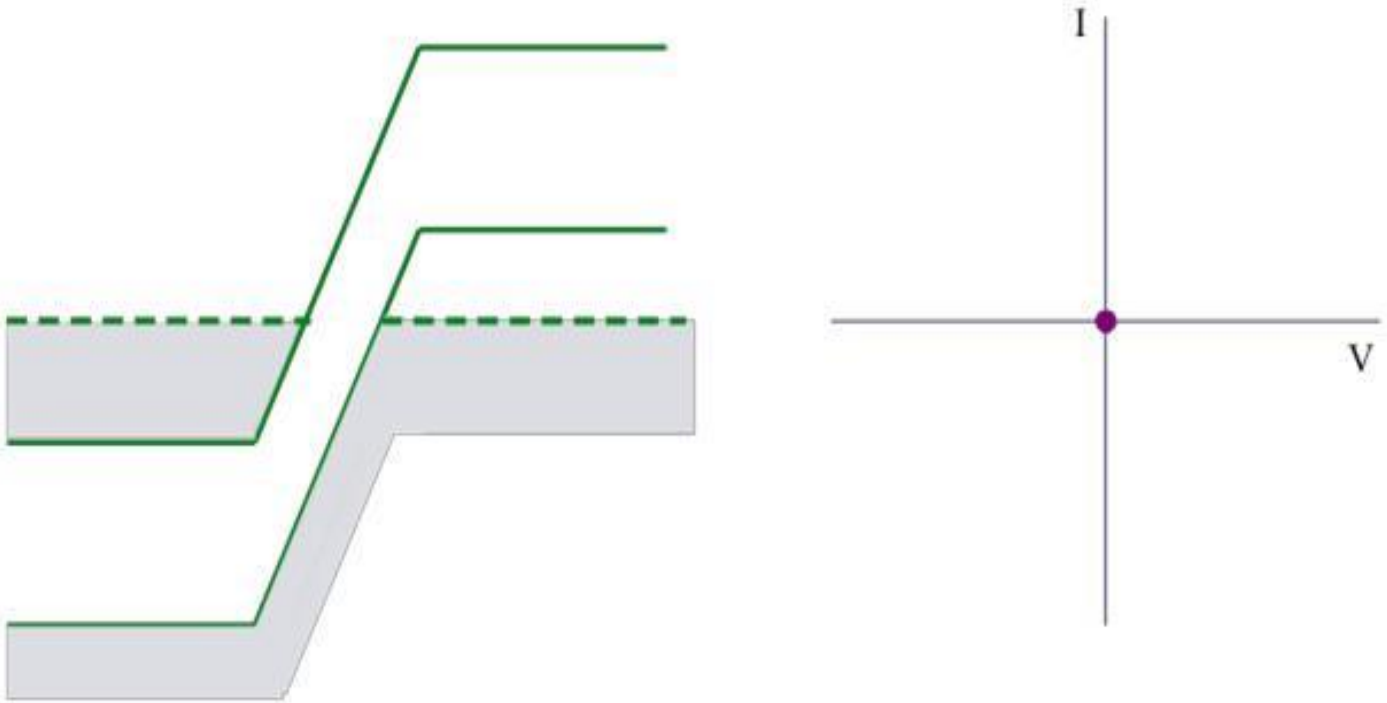

Simplified energy-band diagram and I-V characteristics of the tunnel diode at zero bias.

-Zero current on the I-V diagram;

-All energy states are filled below E_F on both sides of the junction;

AT SMALL FORWARD VOLTAGE

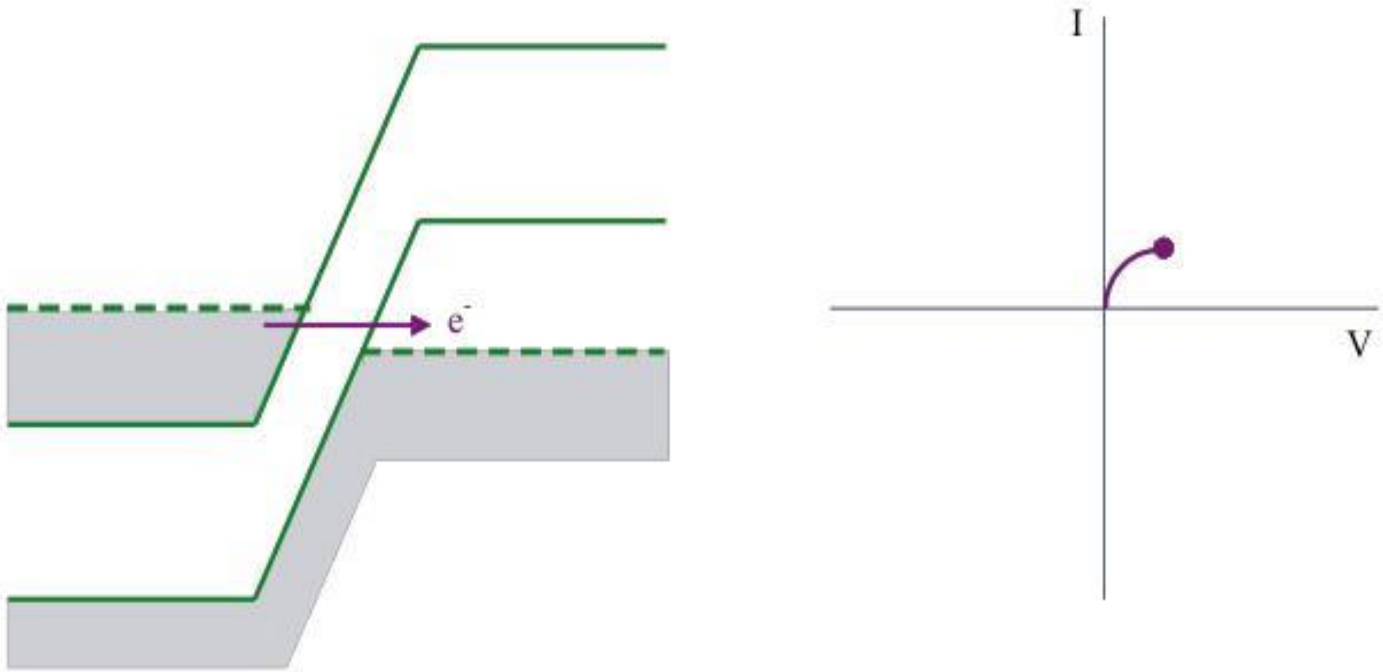

Simplified energy-band diagram and I-V characteristics of the tunnel diode at a slight forward bias.

-Electrons in the conduction band of the n region are directly opposite to the empty states in the valence band of the p region.

-So a finite probability that some electrons tunnel directly into the empty states resulting in forward-bias tunneling current.

AT MAXIMUM TUNNELING CURENT

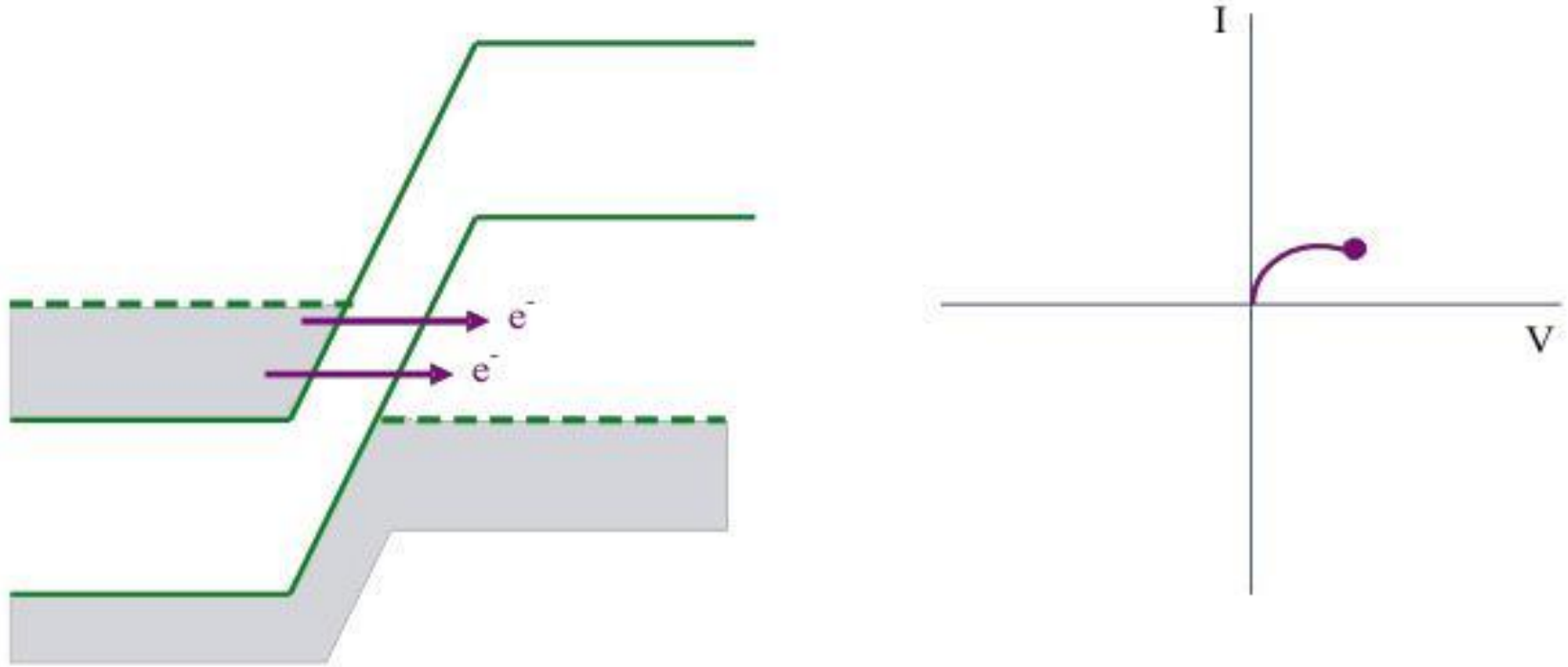

Simplified energy-band diagraam and I-V characteristics of the tunnel diode at a forward bias producing maximum tunneling current.

-The maximum number of electrons in the n region are opposite to the maximum number of empty states in the p region.

- Hence tunneling current is maximum.

AT DECREASING CURRENT REGION

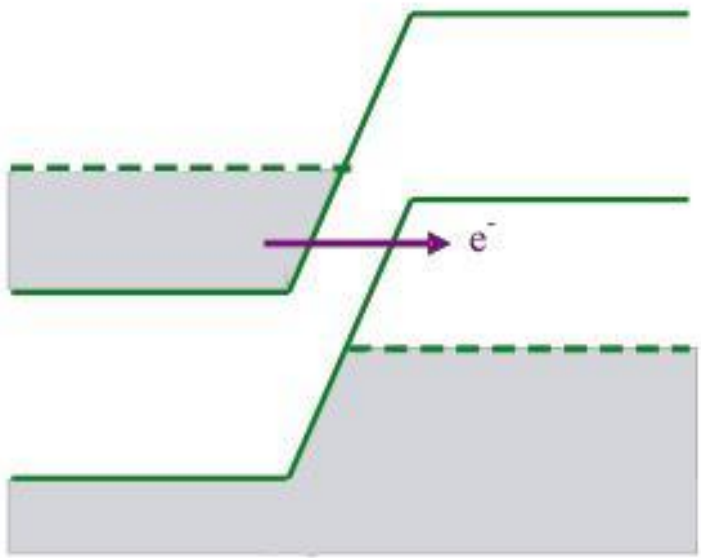

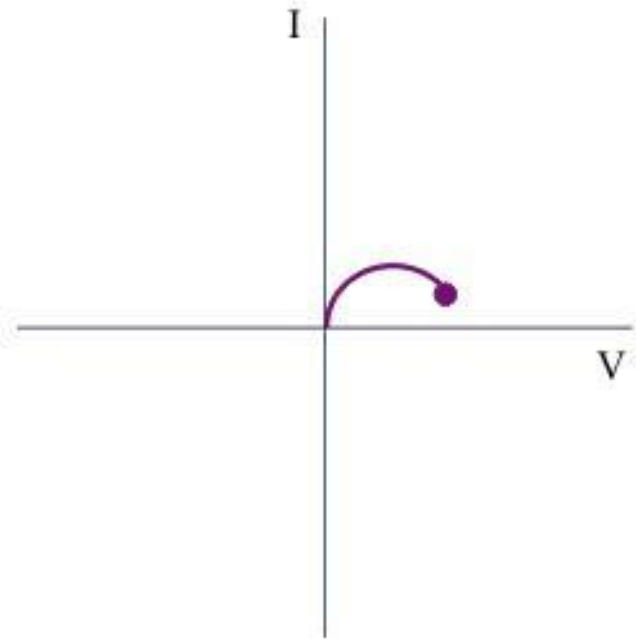

Simplified energy-band diagram and I-V characteristics of the tunnel diode at a higher forward bias producing less tunneling current.

-The forward-bias voltage increases so the number of electrons on the n side, directly opposite empty states on the p side decreases.

- Hence the tunneling current decreases.

AT HIGHER FORWARD VOLTAGE

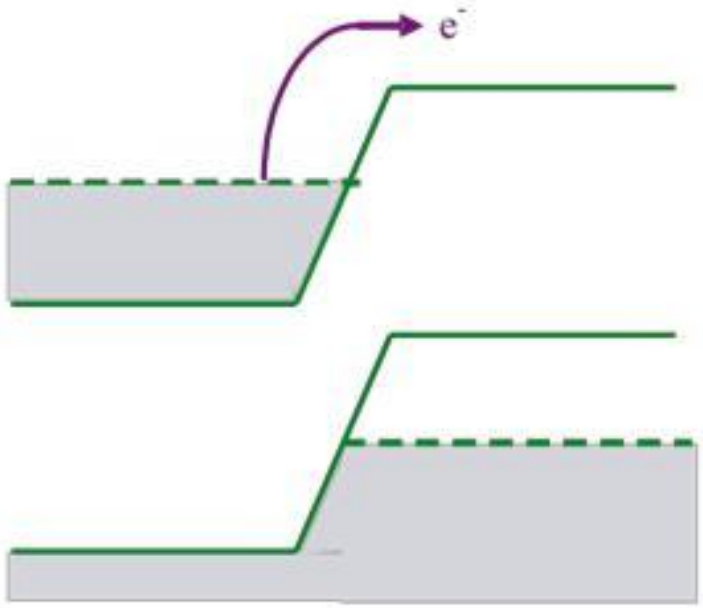

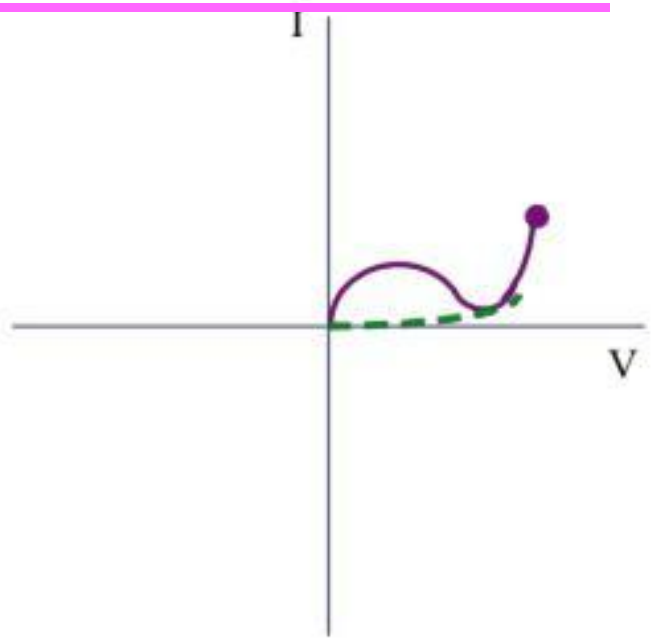

Simplified energy-band diagram and I-V characteristics of the tunnel diode at a forward bias for which the diffusion current dominates.

-No electrons on the n side are directly opposite to the empty states on the p side.

- The tunneling current is zero.

-The normal ideal diffusion current exists in the device.

AT REVERSE BIAS VOLTAGE

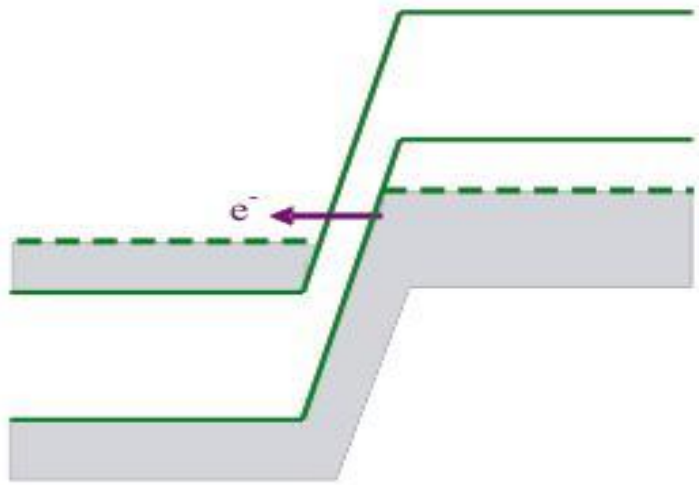

A simplified energy-band diagram of a tunnel diode with a reverse bias voltage

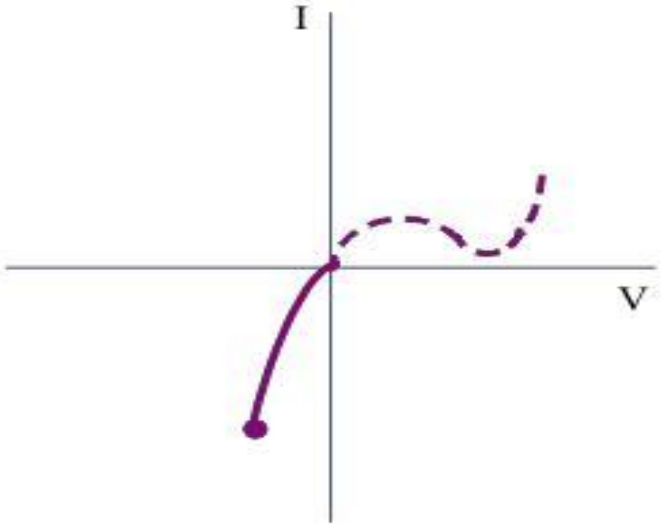

I-V characteristic of a tunnel diode with a reverse-bias voltage.

- Electrons in the valence band on the p side are directly opposite to empty states in the conduction band on the n side.

-Electrons tunnel directly from the p region into the n region.

- The reverse-bias current increases monotonically and rapidly with reverse-bias voltage.

TUNNEL DIODE EQUIVALENT CIRCUIT

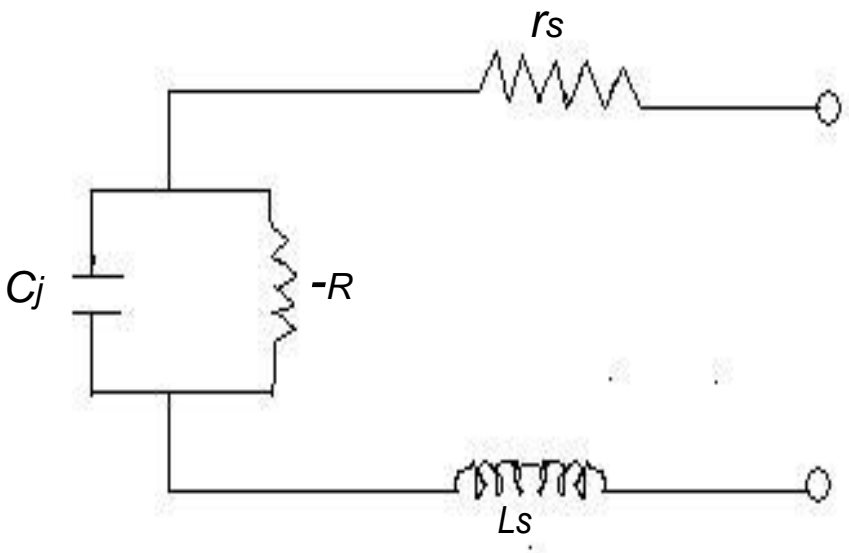

- This is the equivalent circuit of tunnel diode when biased in negative resistance region.

- At higher frequencies the series R and L can be ignored.

- Hence equivalent circuit can be reduced to parallel combination of junction capacitance and negative resistance.

Zener Diode

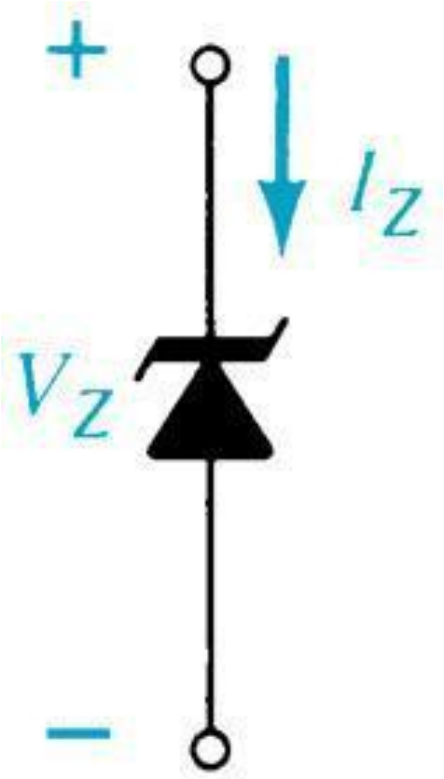

(a)

- A Zener is a diode operated in reverse bias at the Peak Inverse Voltage (PIV) called the Zener Voltage (V_Z).
- Common Zener Voltages: 1.8V to 200V

Zener Region

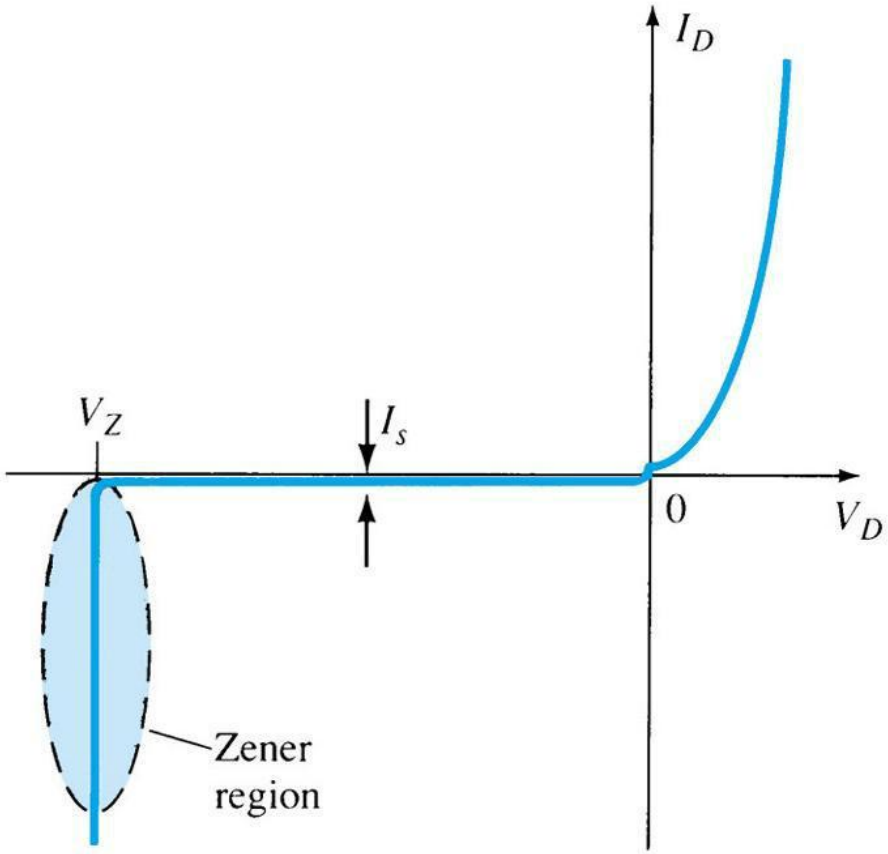

The diode is in the reverse bias condition.
At some point the reverse bias voltage is so large the diode breaks down. The reverse current increases dramatically.
This maximum voltage is called ***avalanche breakdown voltage*** and the current is called ***avalanche current.***

Resistance Levels

Semiconductors act differently to DC and AC currents. There are 3 types of resistances.

- DC or Static Resistance
- AC or Dynamic Resistance
- Average AC Resistance

- DC or Static Resistance

- The resistance of a diode at a particular operating point is called the dc or static resistance diode. It can be determined using equation (1.1):

$$R_D = V_D/I_D \quad (1.1)$$

Example : DC or Static Resistance – refer Figure 1.1

Ideal diode			Si diode		
I_D(A)	V_D(V)	R_D (Ω)	I_D(A)	V_D(V)	R_D (Ω)
20m	0	0	20m	0.8	40
2m	0	0	2m	0.5	250

dc resistance of forward-bias region decrease when higher currents and voltage.

Ideal diode			Si diode		
I_D(A)	V_D(V)	R_D (Ω)	I_D(A)	V_D(V)	R_D (Ω)
0	-10	∞	-2μ	-10	5M

- dc resistance of reverse-bias region, its open-circuit equivalent.

- AC or Dynamic Resistance

- Static resistance is using dc input. If the input is sinusoidal the scenario will be change.
- The varying input will move instantaneous operating point UP and DOWN of a region.
- Thus the specific changes in current and voltage is obtained. It can be determined using equation (1.2)

$$r_d = \Delta V_D / \Delta I_D \qquad (1.2)$$

•Average AC Resistance

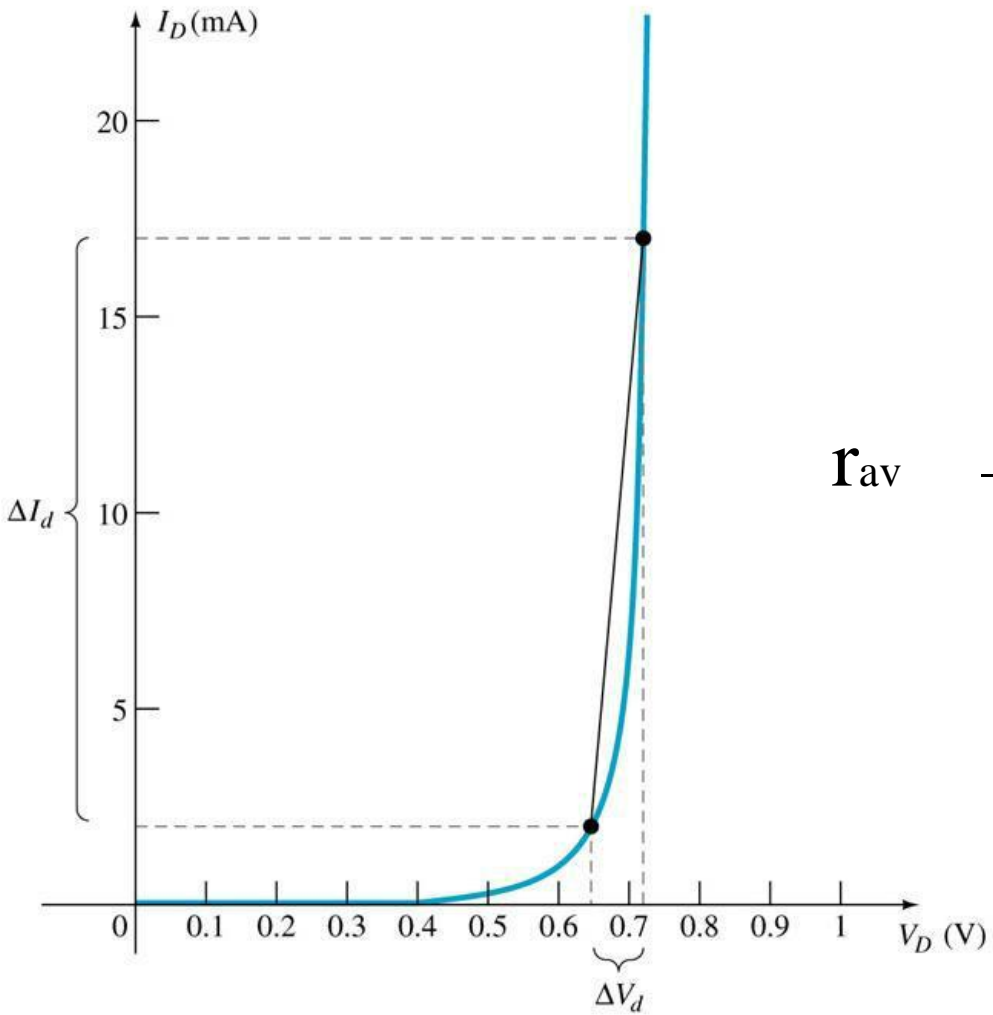

$$r_{av} \quad \frac{Vd}{Id} \text{(point to point)}$$

AC resistance can be determined by picking 2 points on the characteristic curve developed for a particular circuit.

UNIT-2

RECTIFIERS, FILTERS AND REGULATORS

Introduction

A rectifier is an electrical device that converts alternating current (AC), which periodically reverses direction, to direct current (DC), which is in only one direction, a process known as rectification.

Power Supply Circuits

- To achieve its purpose a power supply must:
  - Step down the voltage supplied;
  - Convert ac to dc by rectifying the ac.
- A transformer is used to step down the magnitude of the voltages from the wall receptacle.

Transformer

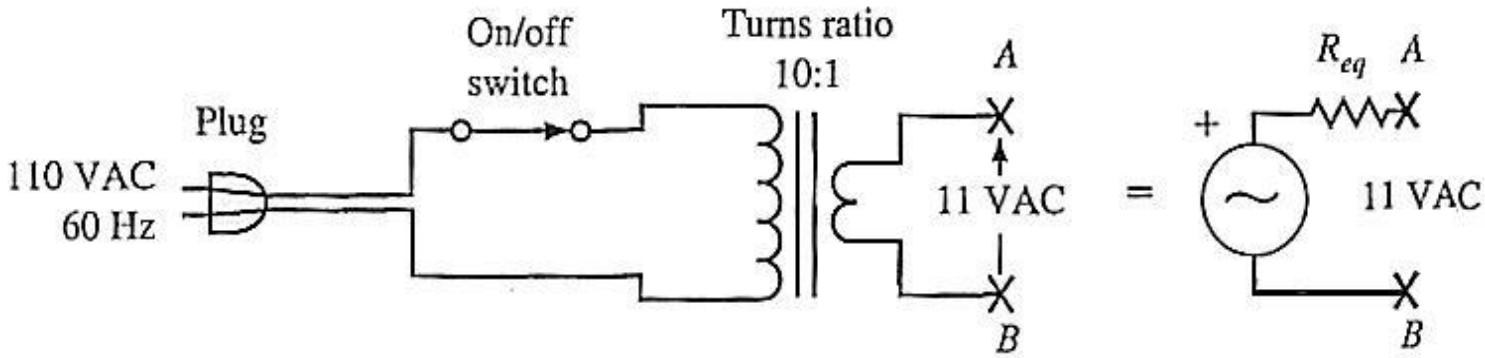

- A transformer consists of two coils of wire on a common iron core. The voltages on these two coils are related by the *turns ratio*, which is the ratio of the number of turns of wire in the secondary coil to that in the primary coil.

RMS Values

- Note that the 110-120 volts and 220-240 volts are RMS values.
- The actual amplitude of that sinusoidal signal is a factor of $\sqrt{2}$ larger.

Types of Rectifiers

- Half wave Rectifier
- Full wave Rectifier
- Bridge Rectifier

Half wave rectifier

- In half wave rectification, either the positive or negative half of the AC wave is passed, while the other half is blocked.
- Because only one half of the input waveform reaches the output, it is very inefficient if used for power transfer.

Half-wave Rectification

- Simplest process used to convert ac to dc.

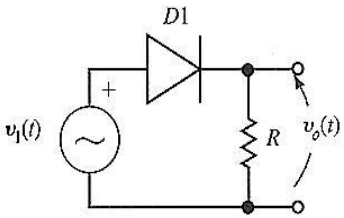

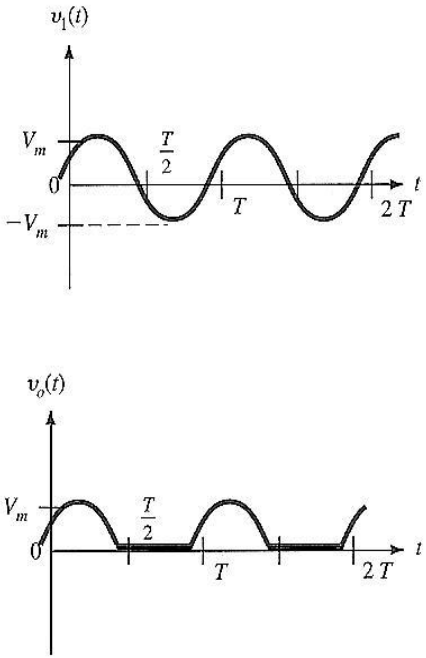

- A diode is used to clip the input signal excursions of one polarity to zero.

Half wave rectification

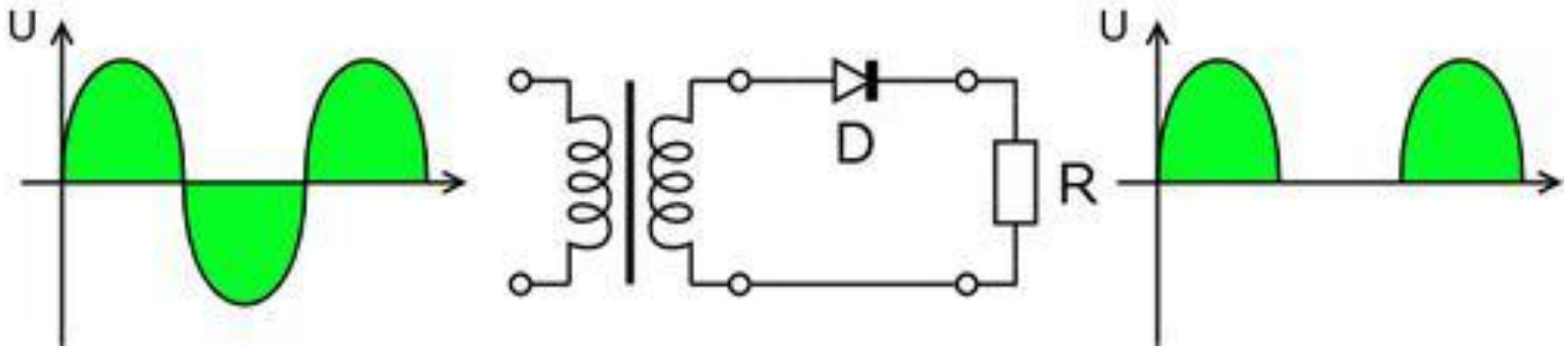

Output dc voltage calculation

- The output DC voltage of a half wave rectifier can be calculated with the following two ideal equations

$$V_{rms} = \frac{V_{peak}}{2}$$

$$V_{dc} = \frac{V_{peak}}{\pi}$$

Full wave rectifier

- A full-wave rectifier converts the whole of the input waveform to one of constant polarity (positive or negative) at its output.

- Full-wave rectification converts both polarities of the input waveform to DC (direct current), and is more efficient.0

Full-wave Rectification

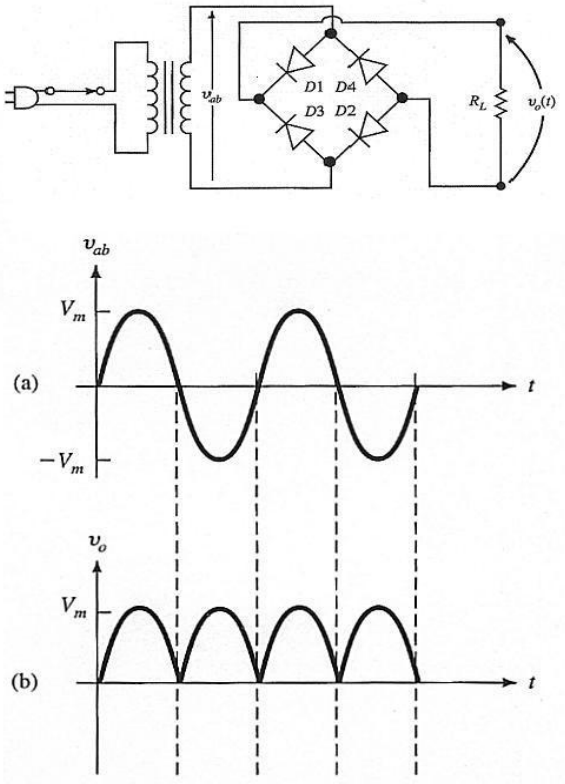

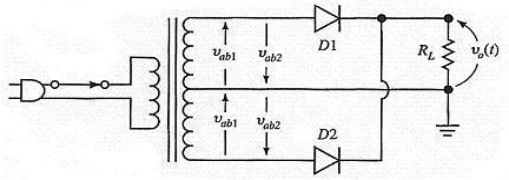

- The output of a full-wave rectifier is driven by both the positive and negative cycles of the sinusoidal input, unlike the half-wave rectifier which uses only one cycle.

Full wave rectifier

- A full-wave rectifier converts the whole of the input waveform to one of constant polarity (positive or negative) at its output.
- Full-wave rectification converts both polarities of the input waveform to DC (direct current), and is more efficient.0

Full wave rectifier working animation

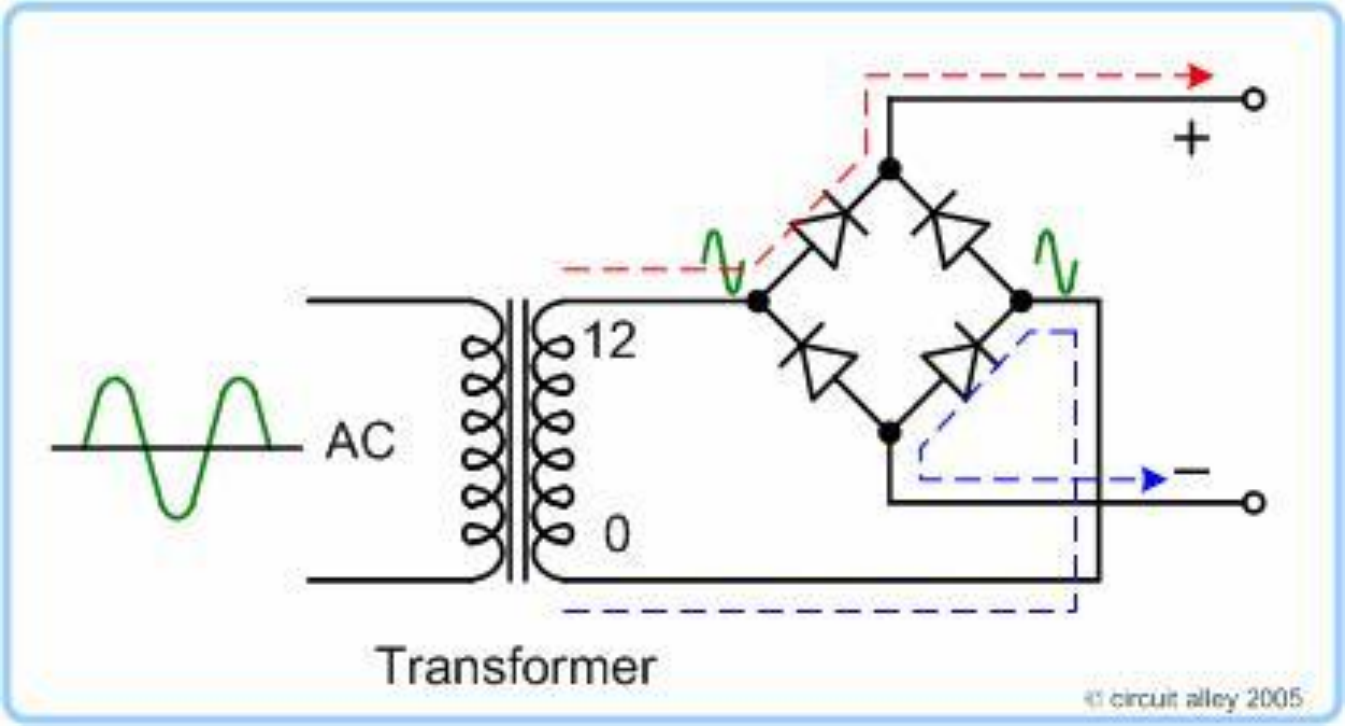

Full wave rectification

- In a circuit with a non - center tapped transformer, four diodes are required instead of the one needed for half-wave rectification.

- For single-phase AC, if the transformer is center-tapped, then two diodes back-to-back (i.e. anodes-to-anode or cathode-to-cathode) can form a full-wave rectifier.

Full wave rectifier using 4 diodes

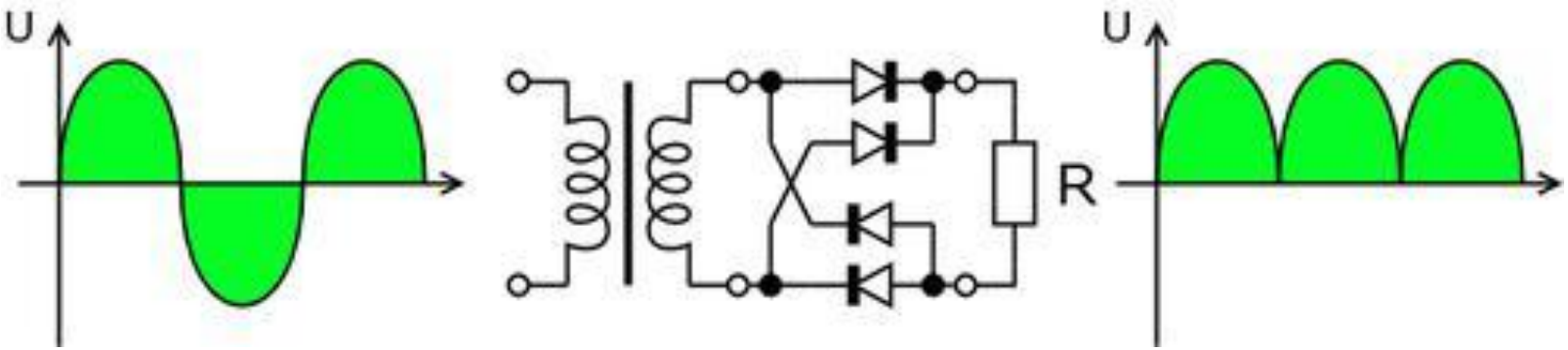

Full wave rectifier using transformer and 2 diodes

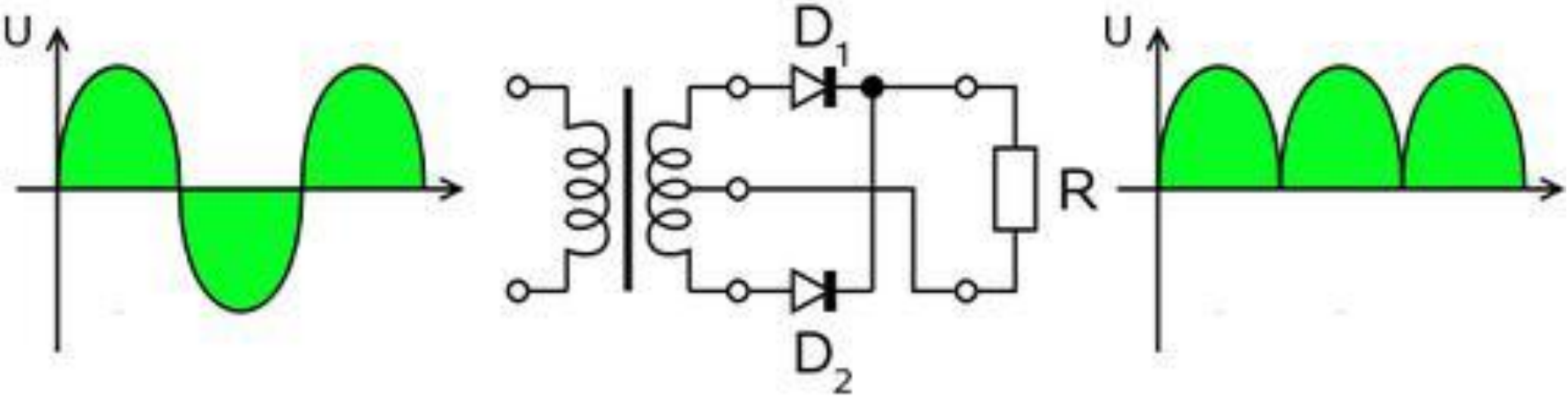

The average and root-mean-square output voltages of an ideal single phase full wave rectifier can be calculated as:

$$V_{dc} = V_{av} = \frac{2V_p}{\pi}$$

$$V_{rms} = \frac{V_p}{\sqrt{2}}$$

Output voltage of the full wave rectifier Animation

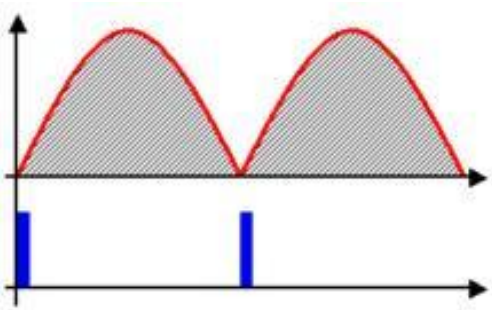

Bridge rectifier

- A bridge rectifier makes use of four diodes in a bridge arrangement to achieve full-wave rectification.

Bridge rectifier circuit

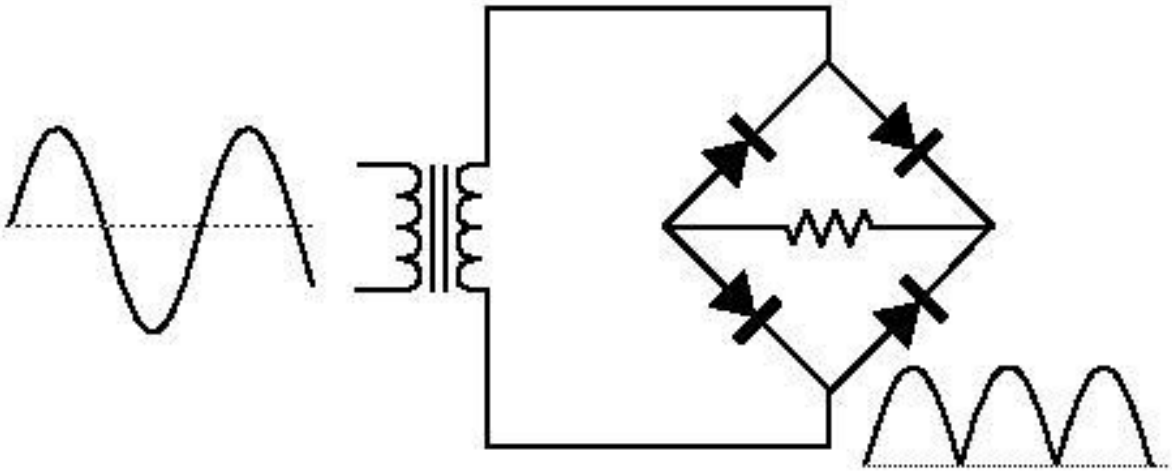

Bridge rectifier working animation

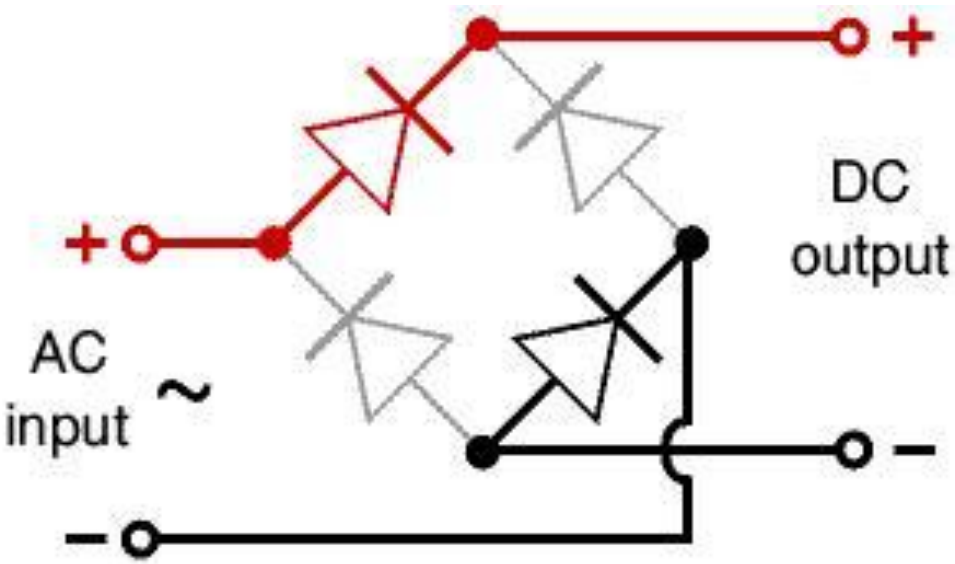

Filtering

- Process used to smooth out the output of the rectifier circuit.
- One of the most common filter is the RC network.

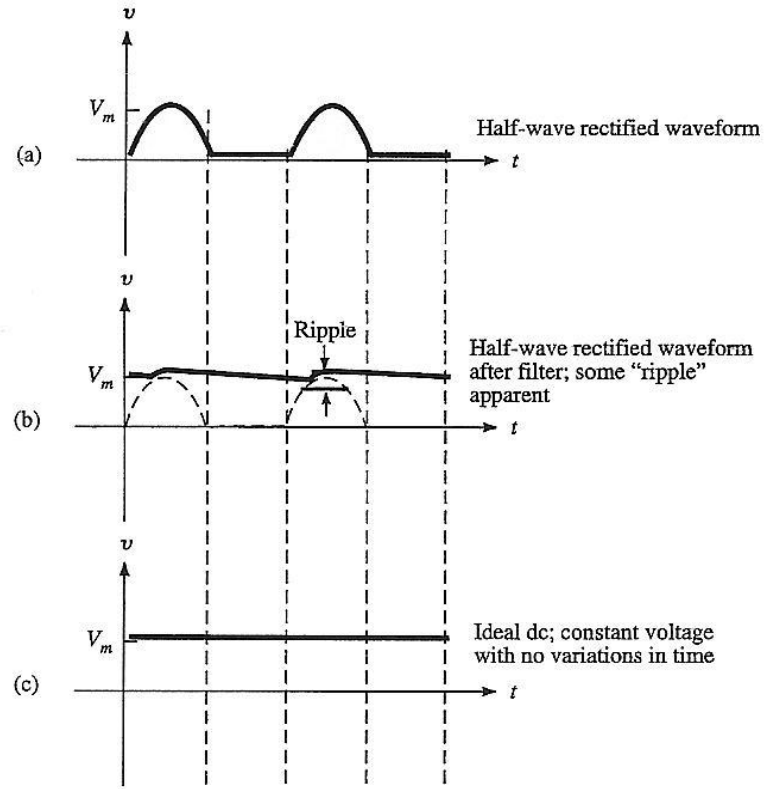

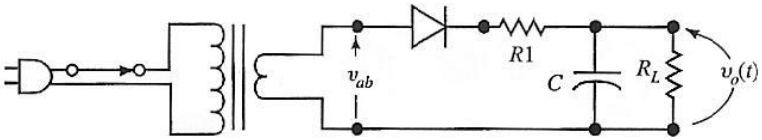

Full-wave centre-tap rectifier and capacitor filter with load connected

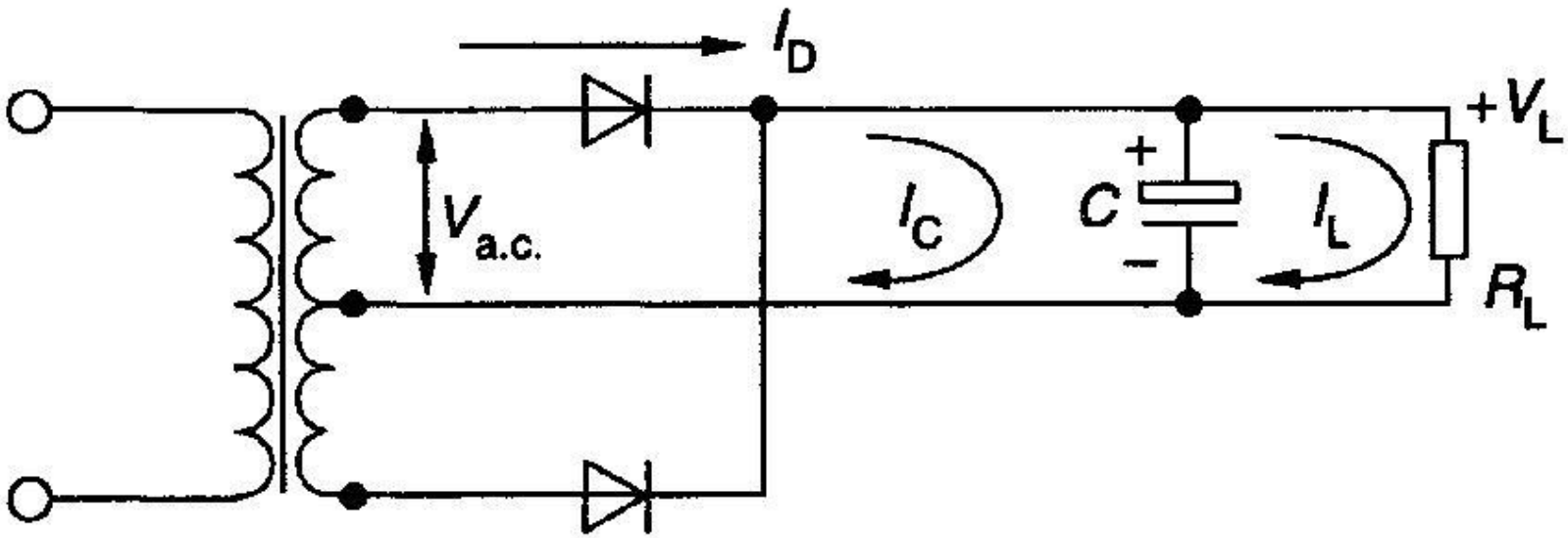

Capacitor filter output waveforms with load connected

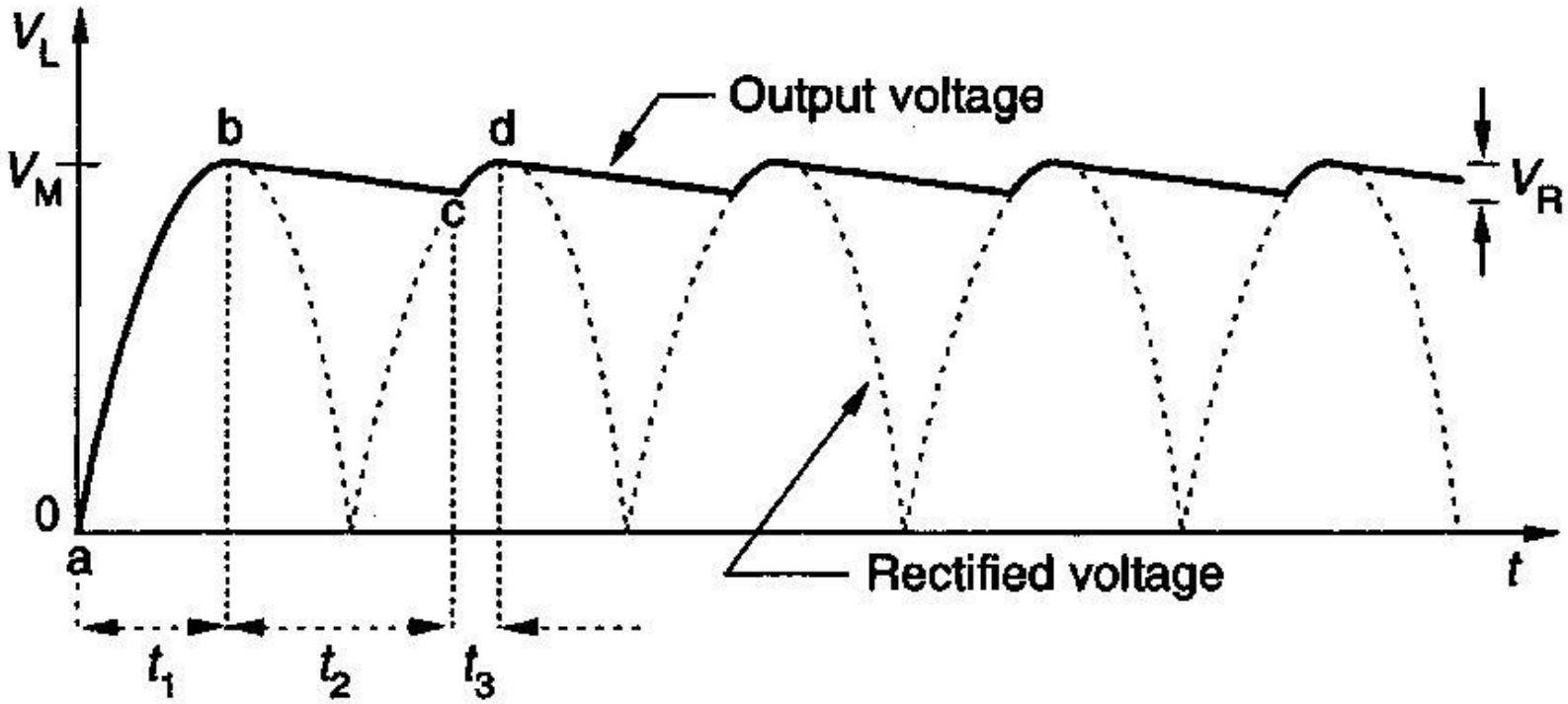

Effect of load on the output of a capacitor filter circuit

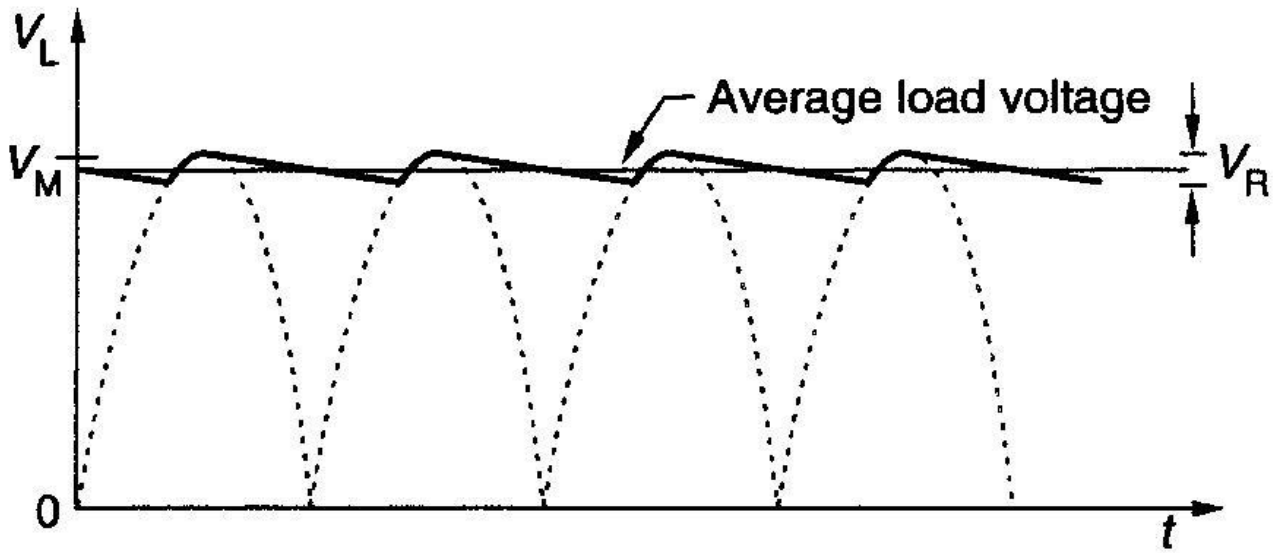

(a) Capacitor filter on light load

Inductor filter

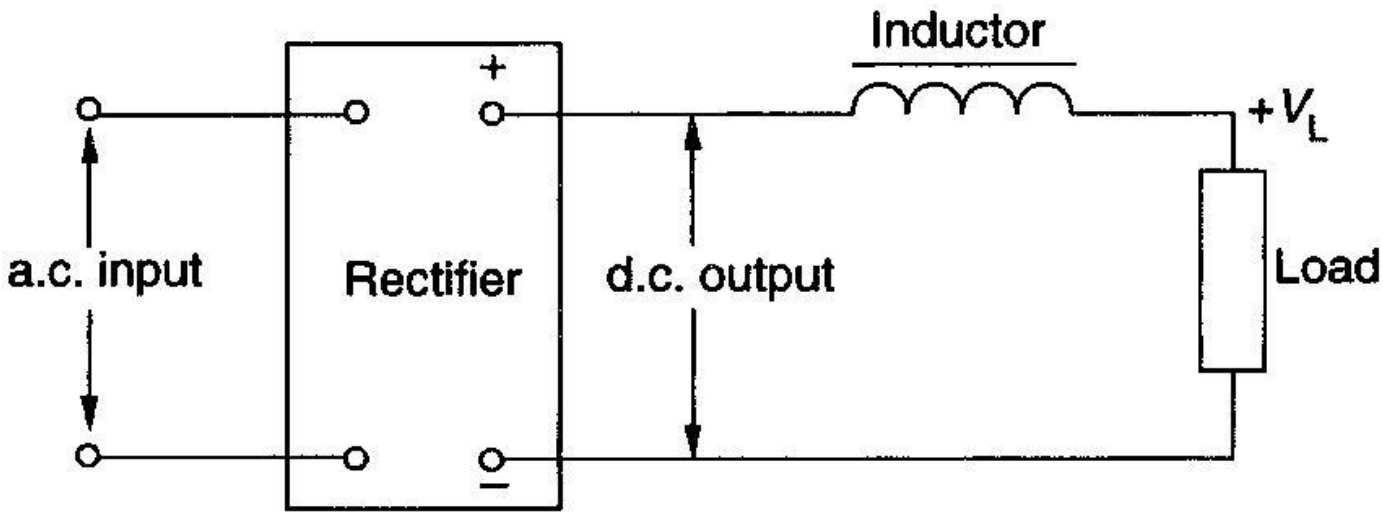

Inductor filter output voltage waveforms

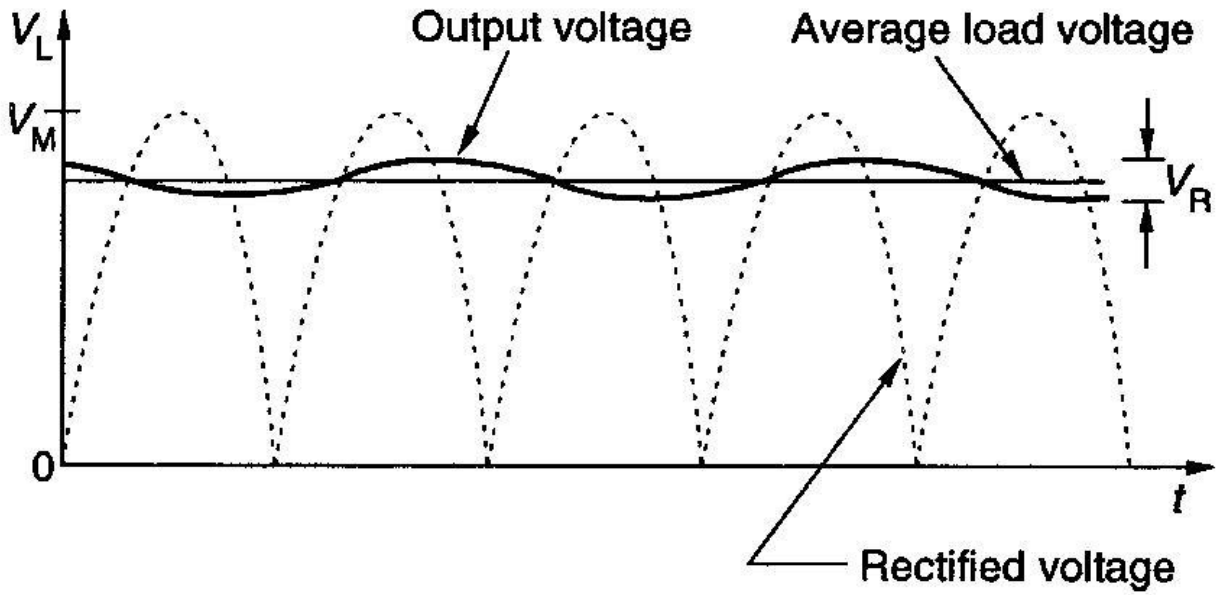

Choke input filter (L-section filter)

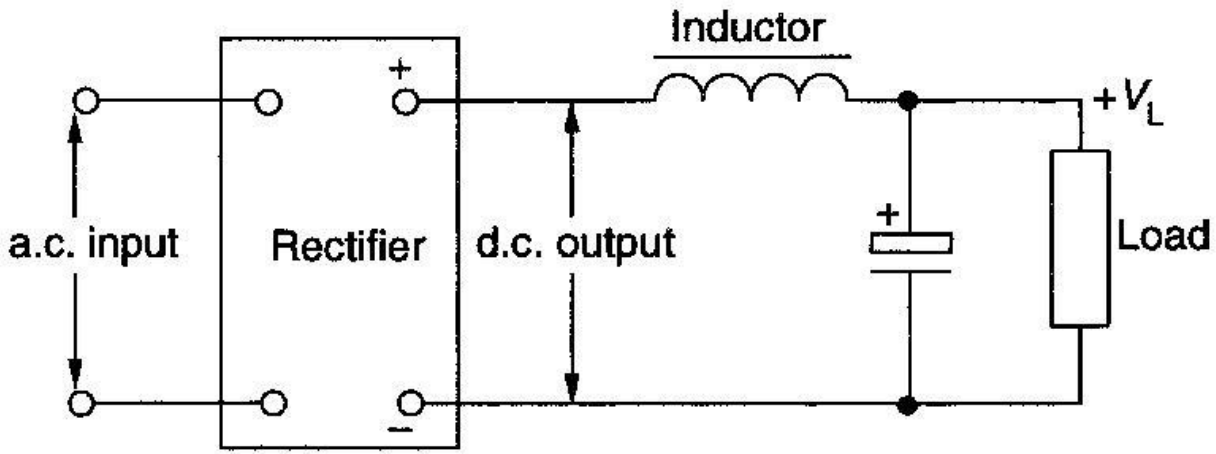

Choke input filter load voltage waveforms

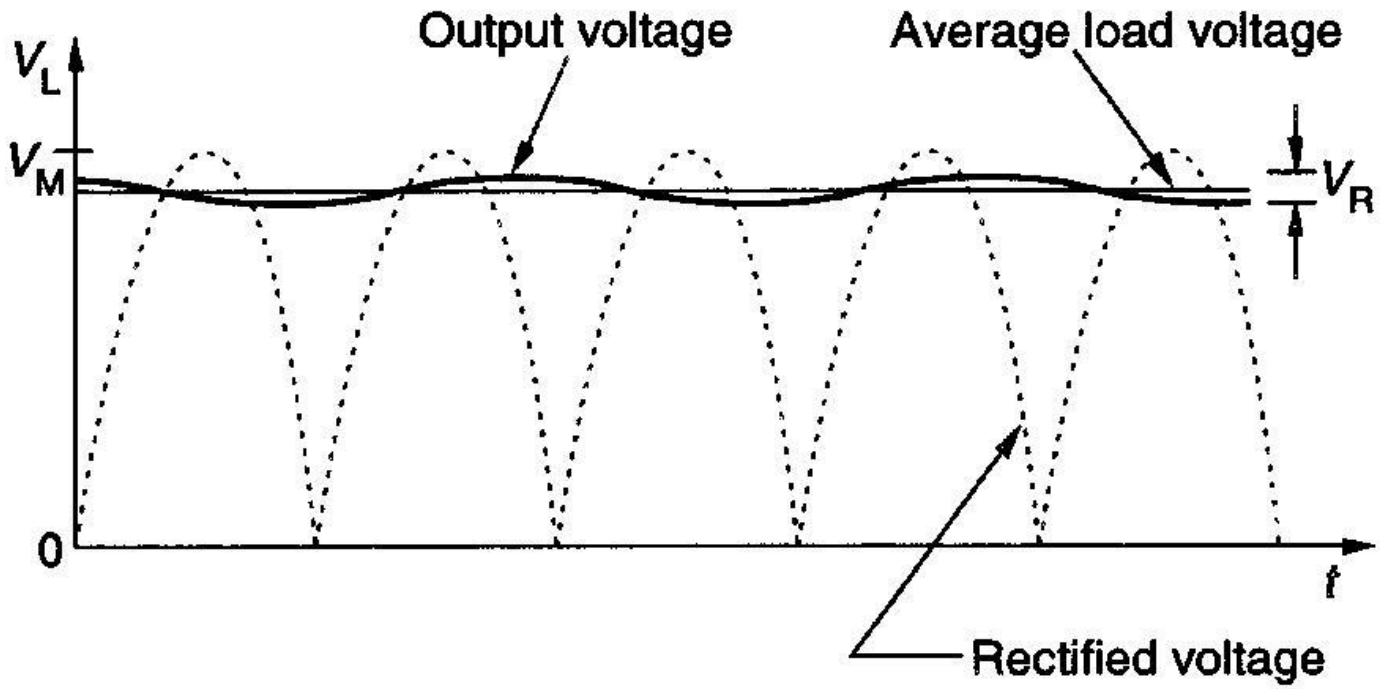

π-type filter

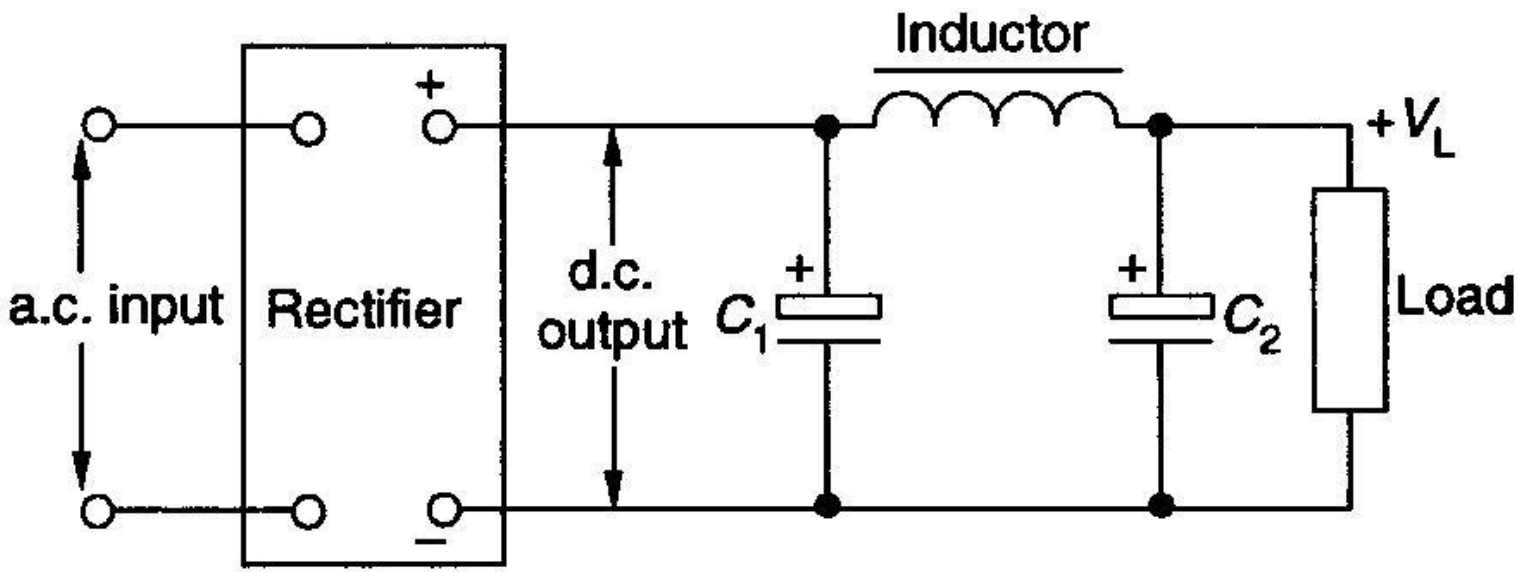

π-type filter output voltage waveforms

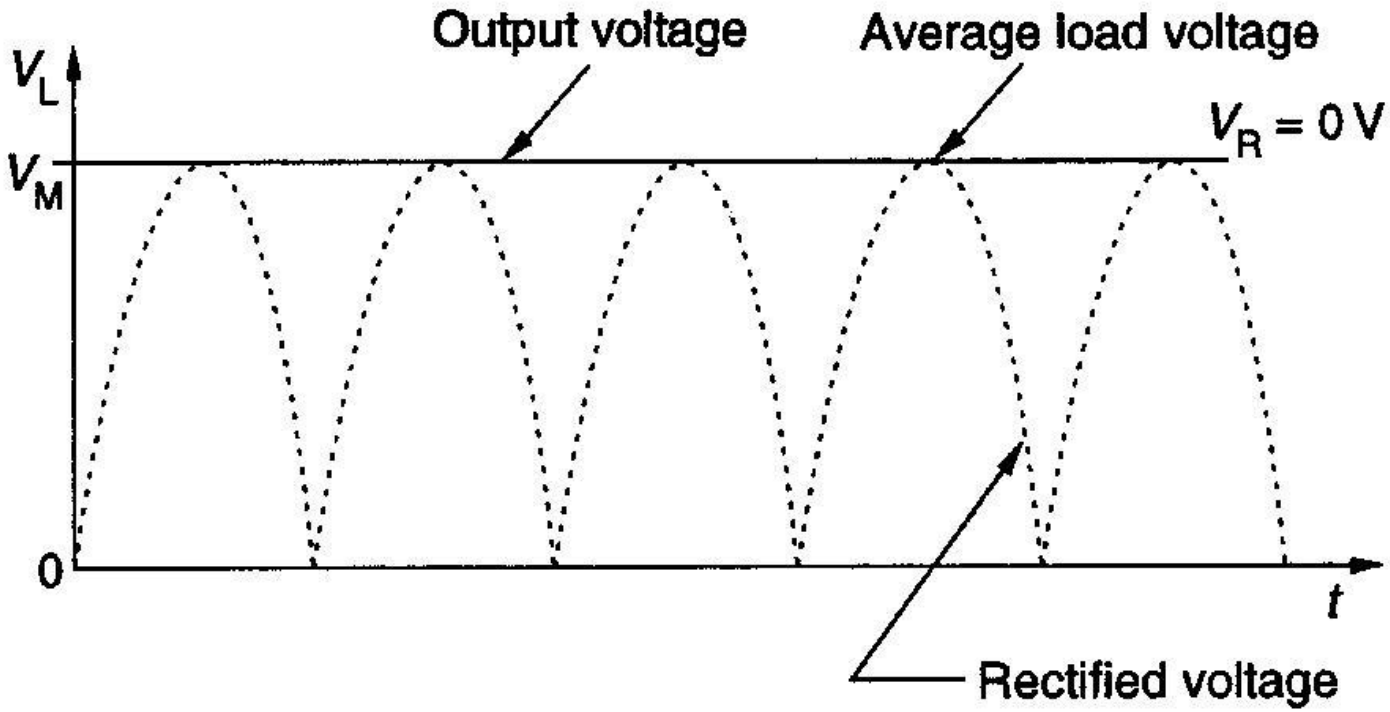

Load characteristics for circuits with and without voltage regulators

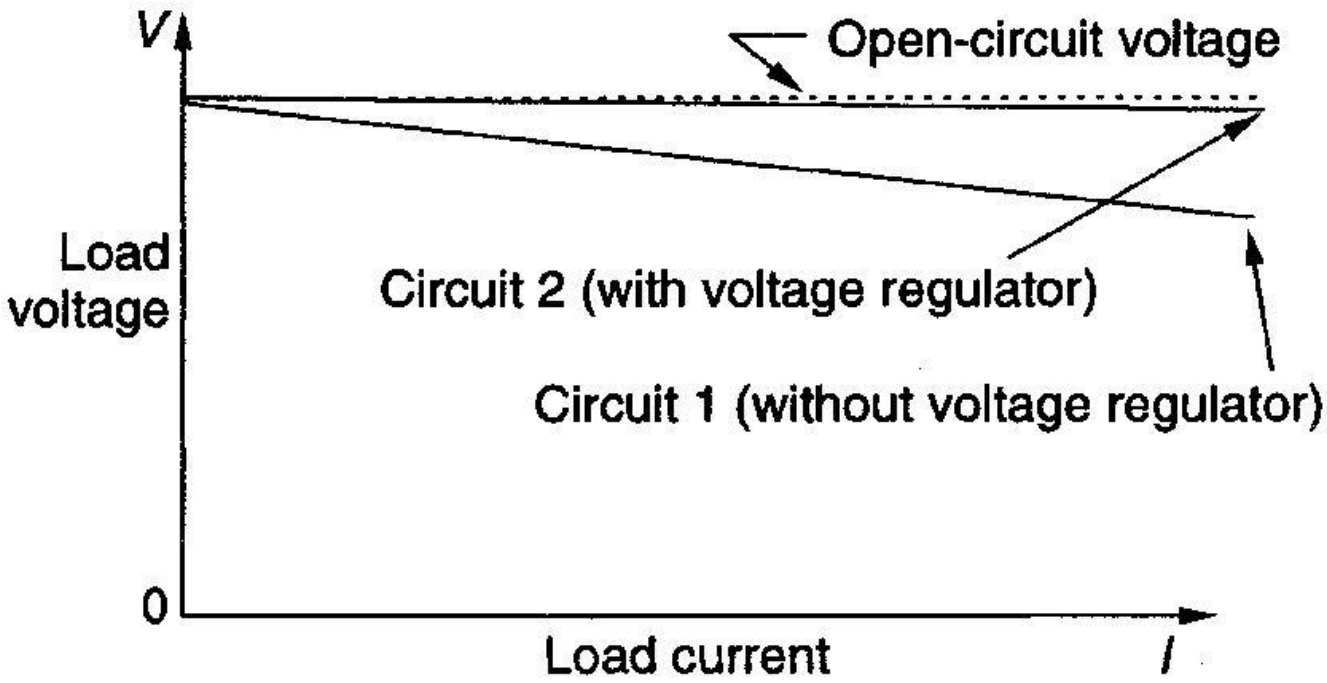

Zener Diode

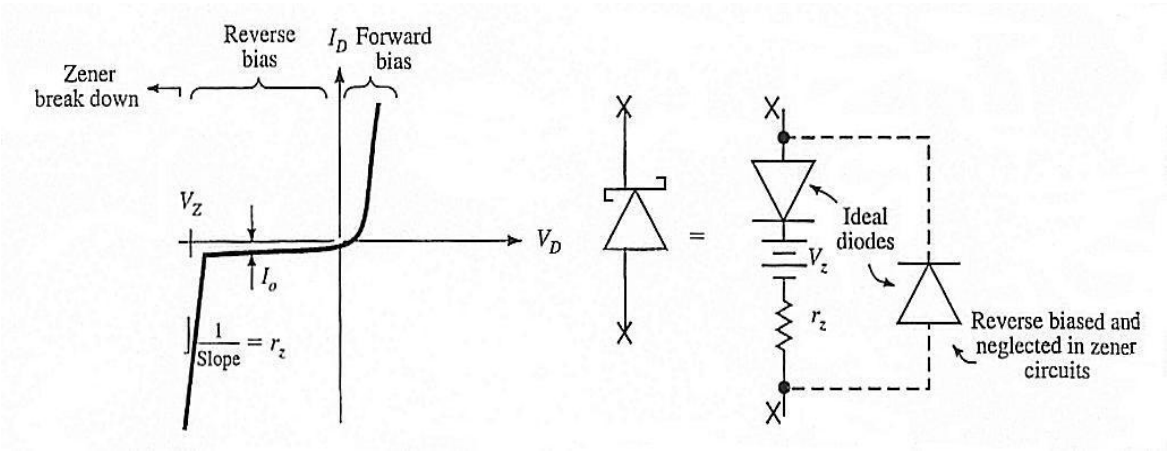

- Analyzing a diode operating in the reverse bias region will show that the current through it remains essentially constant until the *breakdown voltage*, also called the *avalanche* or *zener breakdown voltage*, is reached. At this point the current will increase very rapidly for a small voltage change.

Zener diode symbol

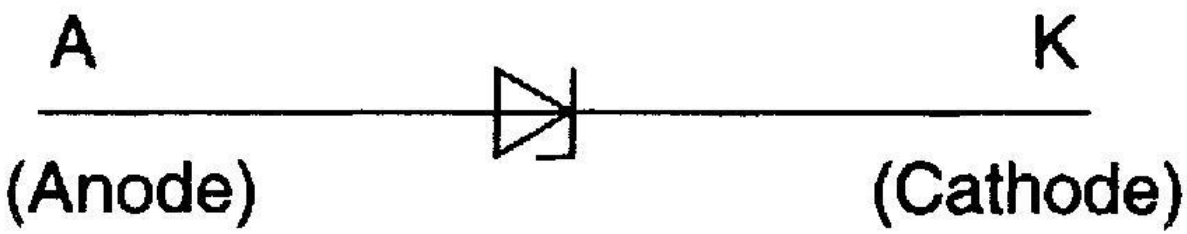

Zener diode terminal identification

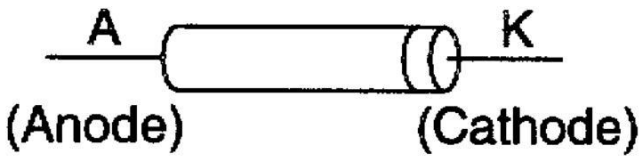

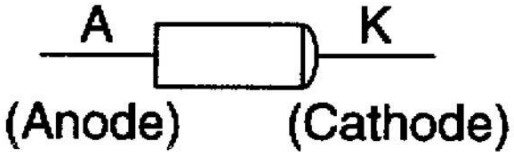

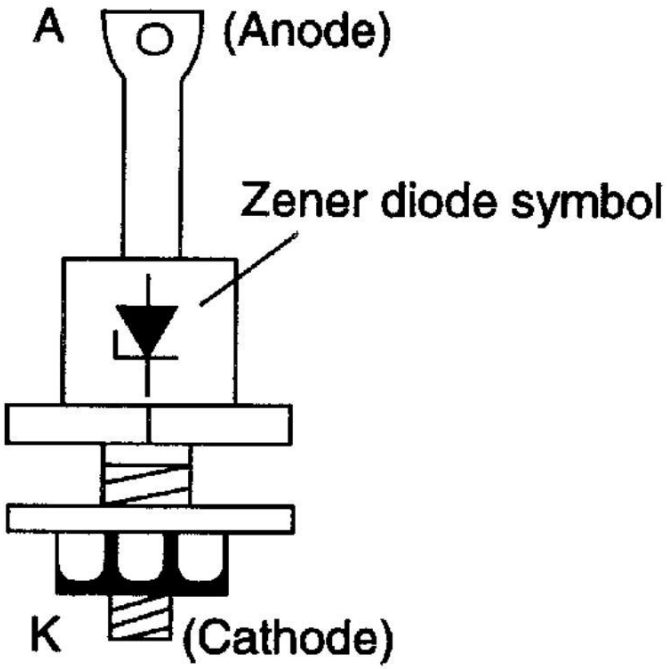

Zener diode *V–I* characteristics

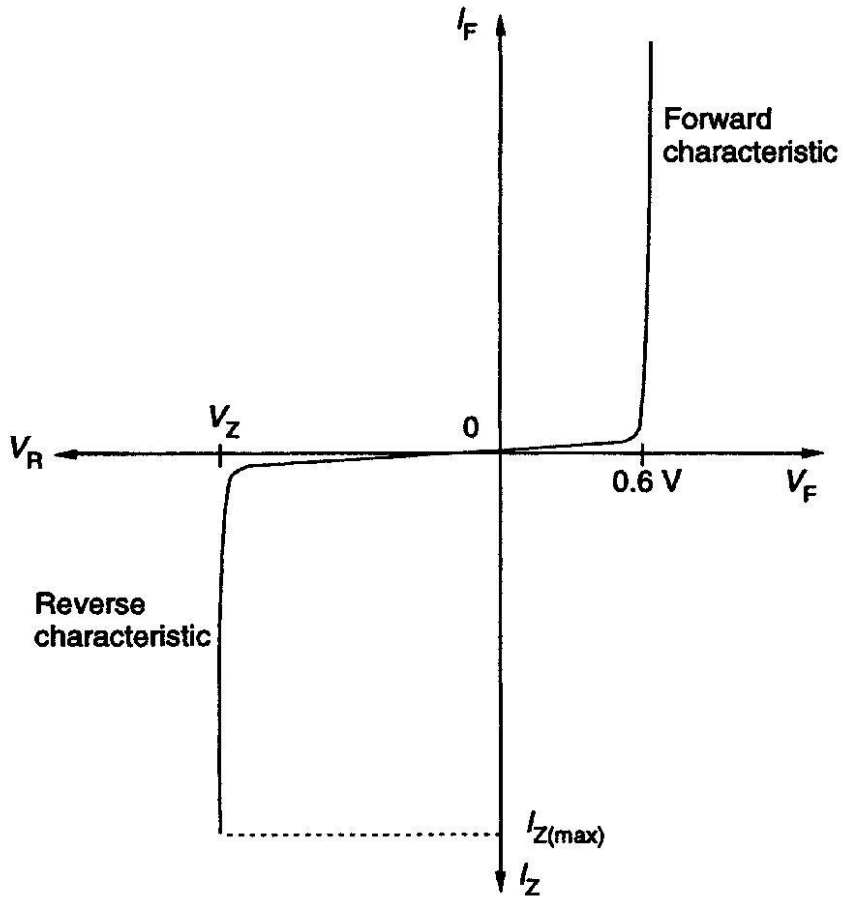

Zener diode reverse-characteristic working range of currents

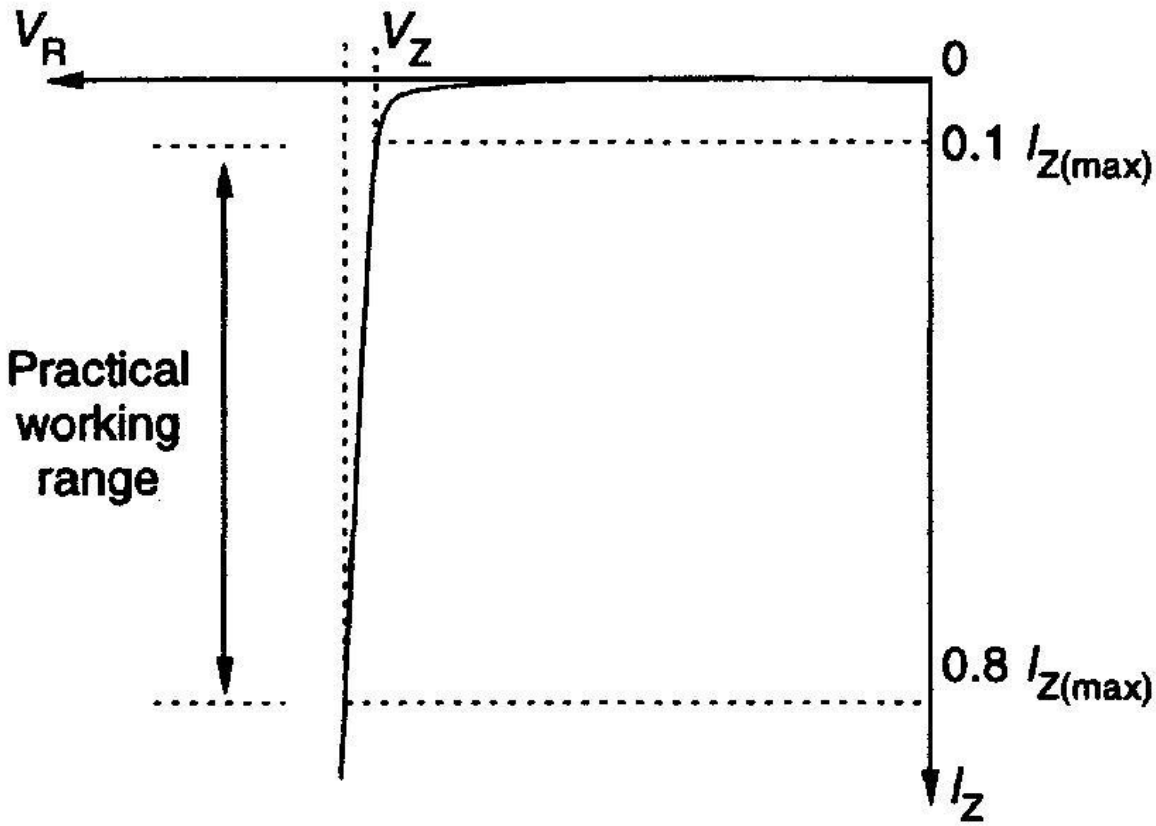

Zener diode shunt regulator

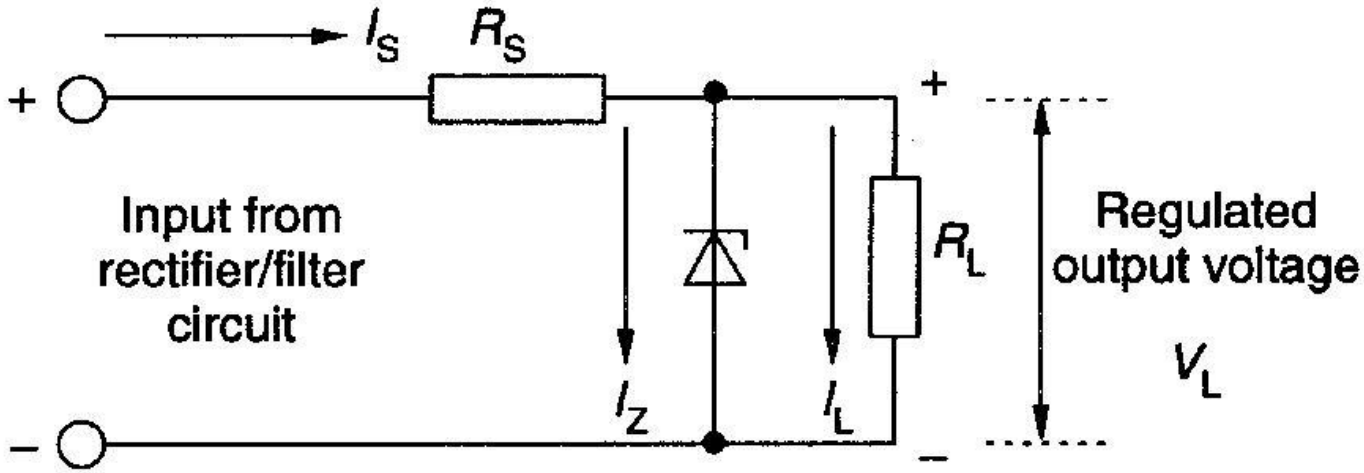

Voltage Regulation

- This characteristic of the zener diode is very useful for voltage regulation circuits. The zener diode provides an effective way to clamp or limit the voltage at a relatively constant value thus creating a voltage regulation capability.

Three-terminal integrated circuit regulator—basic circuit

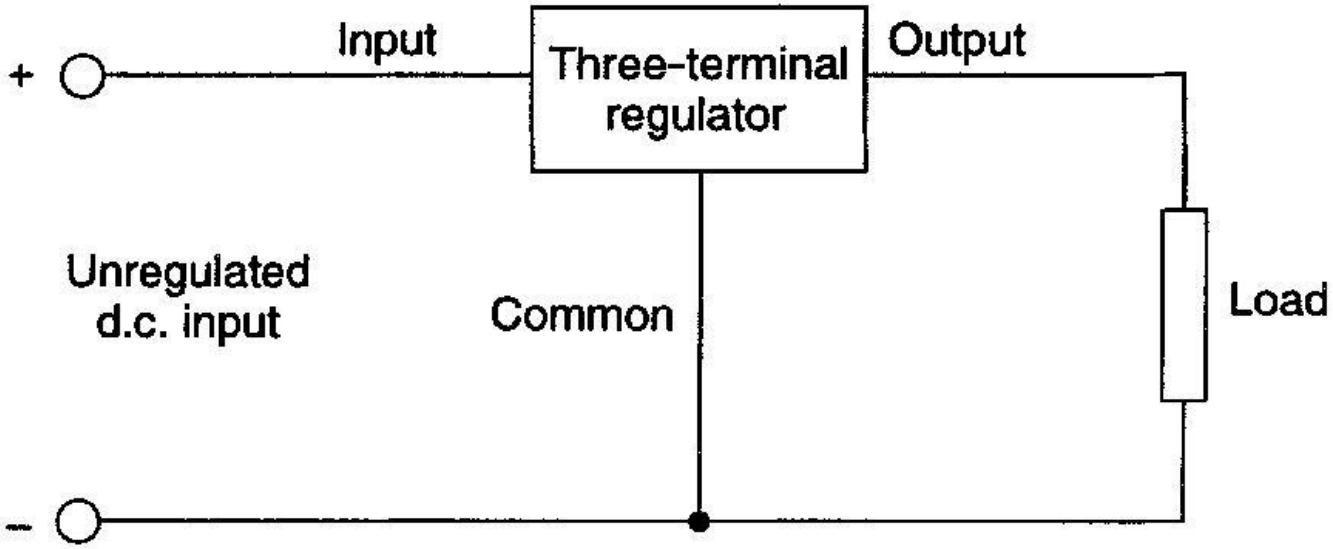

Three-terminal regulator case styles

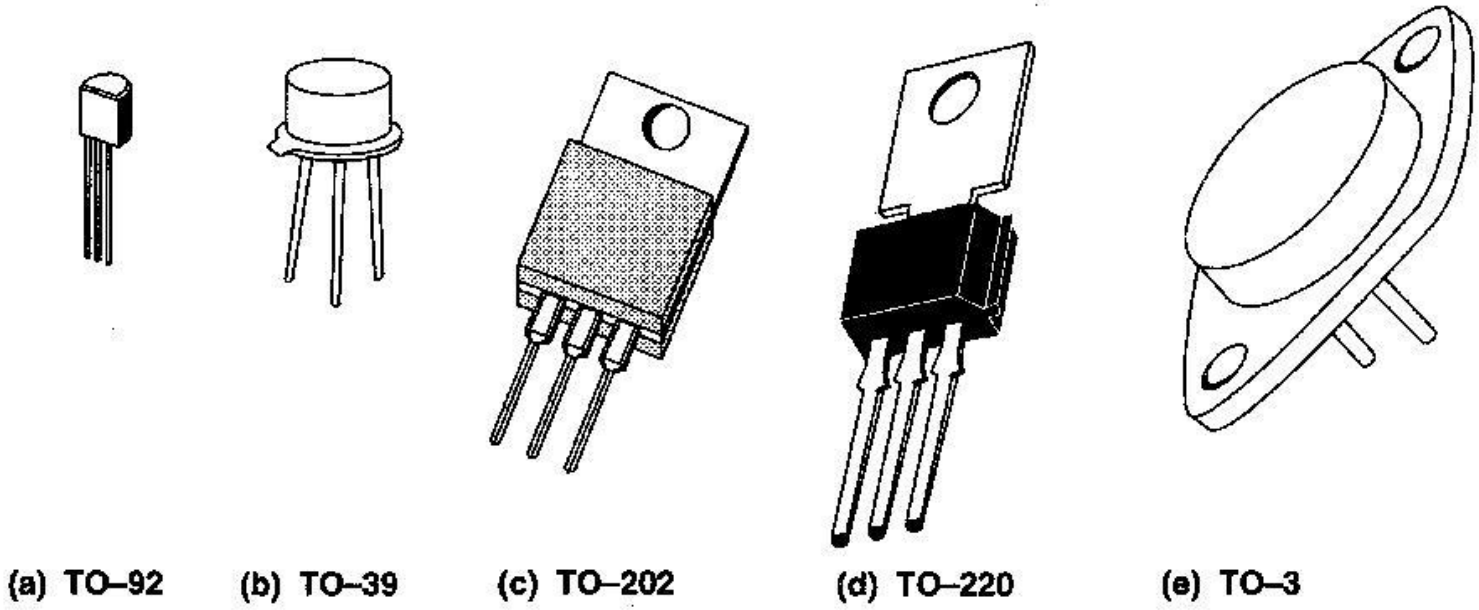

Three-terminal regulator connections—positive and negative regulators

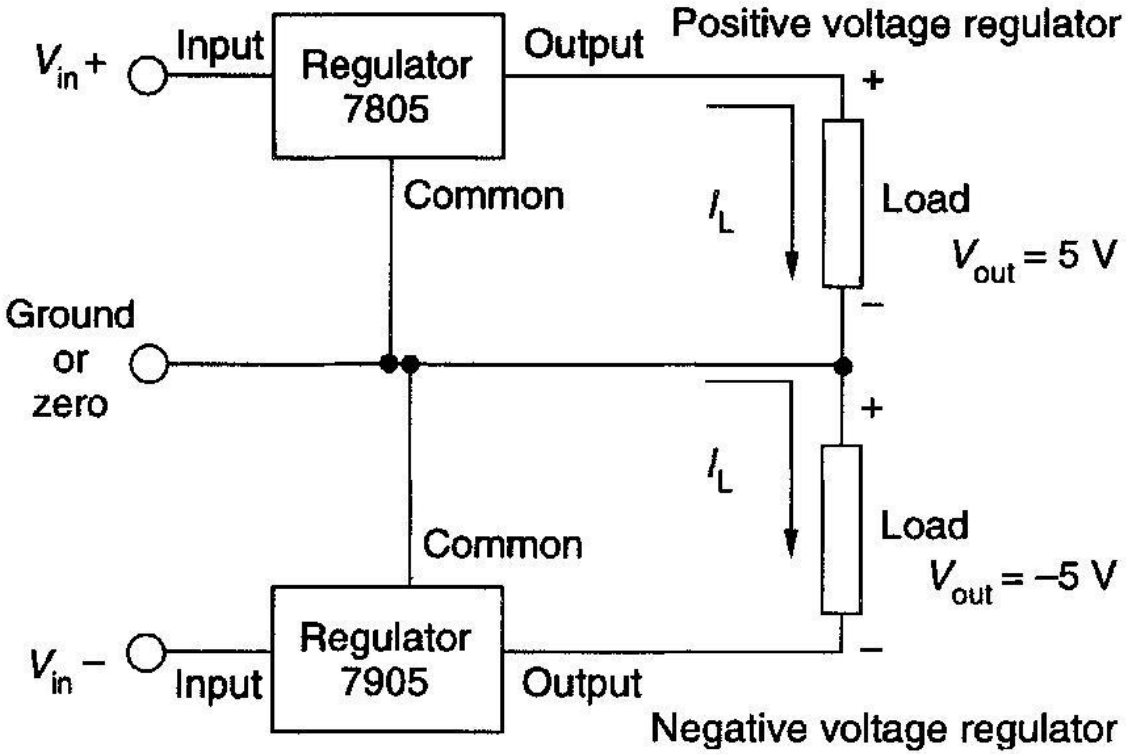

Unit-3

TRANSISTOR CHARACTERISTICS

Introduction

- The basic of electronic system nowadays is semiconductor device.
- The famous and commonly use of this device is BJTs (Bipolar Junction Transistors).
- It can be use as amplifier and logic switches.
- BJT consists of three terminal:
  - → collector : C
  - → base : B
  - → emitter : E
- Two types of BJT : pnp and npn

Transistor Construction

- 3 layer semiconductor device consisting:
  - 2 n- and 1 p-type layers of material → npn transistor
  - 2 p- and 1 n-type layers of material → pnp transistor
- The term bipolar reflects the fact that holes and electrons participate in the injection process into the oppositely polarized material
- A single pn junction has two different types of bias:
  - forward bias
  - reverse bias
- Thus, a two-pn-junction device has four types of bias.

Position of the terminals and symbol of BJT.

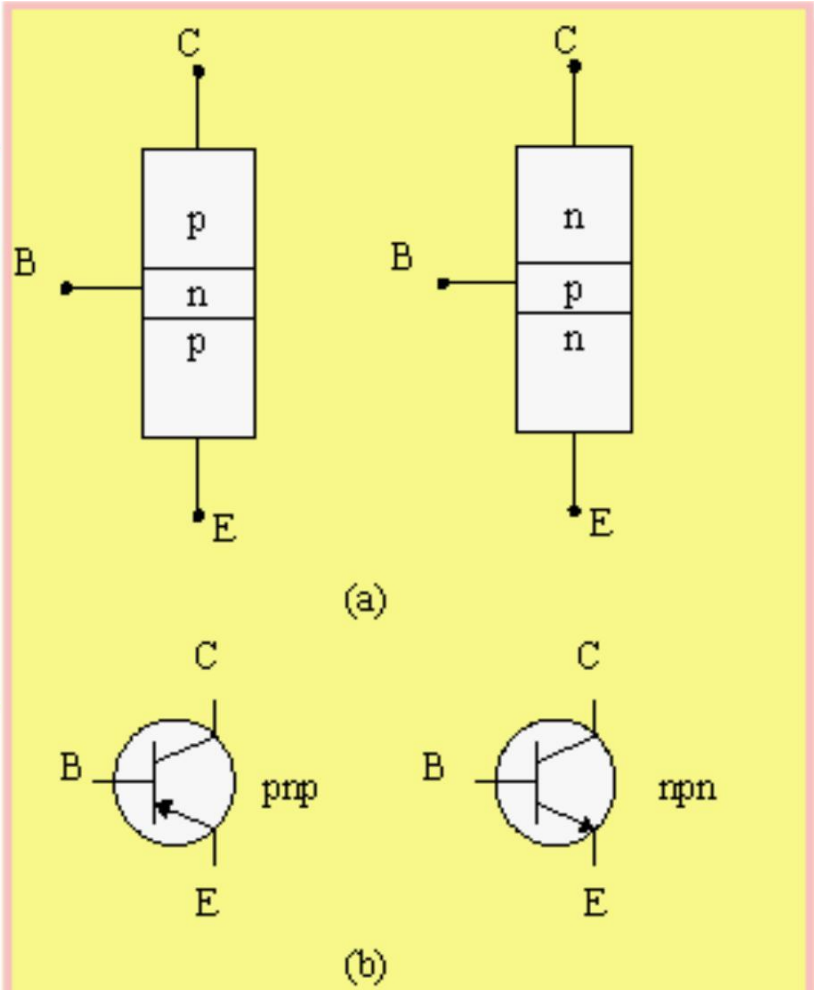

Fig. 4.1: (a) Position of terminals (b) Type of BJT

- Base is located at the middle and more thin from the level of collector and emitter
- The emitter and collector terminals are made of the same type of semiconductor material, while the base of the other type of material

Transistor currents

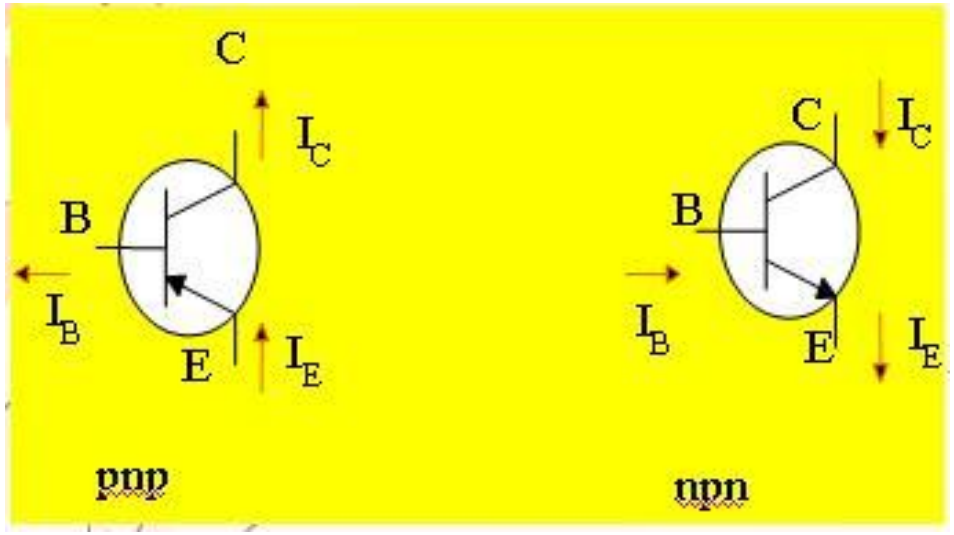

I_C=the collector current

I_B= the base current

I_E= the emitter current

-The arrow is always drawn on the emitter

-The arrow always point toward the n-type

-The arrow indicates the direction of the emitter current:

pnp: E → B

npn: B → E

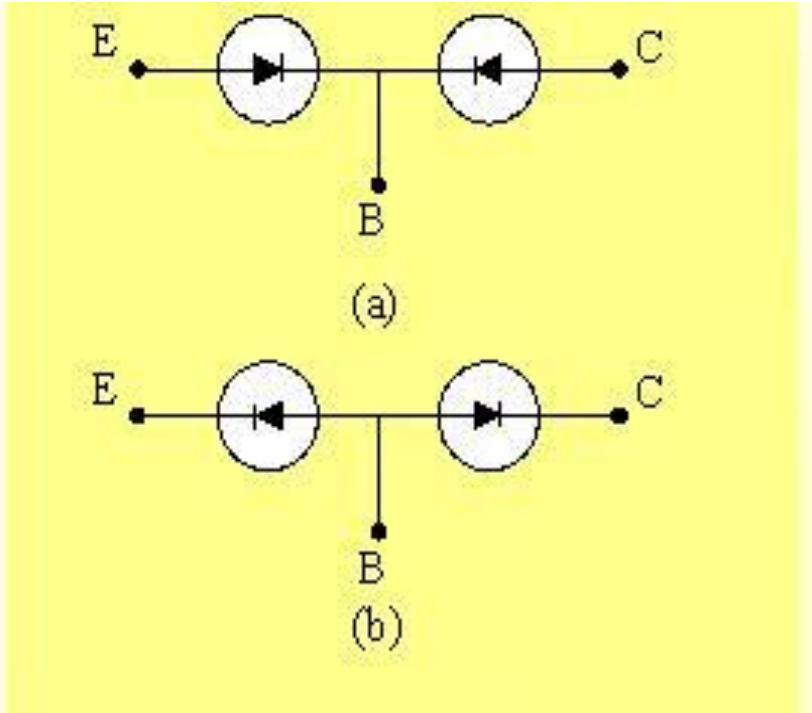

Fig. 4.2: (a) pnp transistor (b) npn transistor

- By imaging the analogy of diode, transistor can be construct like two diodes that connetecd together.
- It can be conclude that the work of transistor is base on work of diode.

Transistor Operation

- The basic operation will be described using the pnp transistor. The operation of the pnp transistor is exactly the same if the roles played by the electron and hole are interchanged.
- One p-n junction of a transistor is reverse-biased, whereas the other is forward-biased.

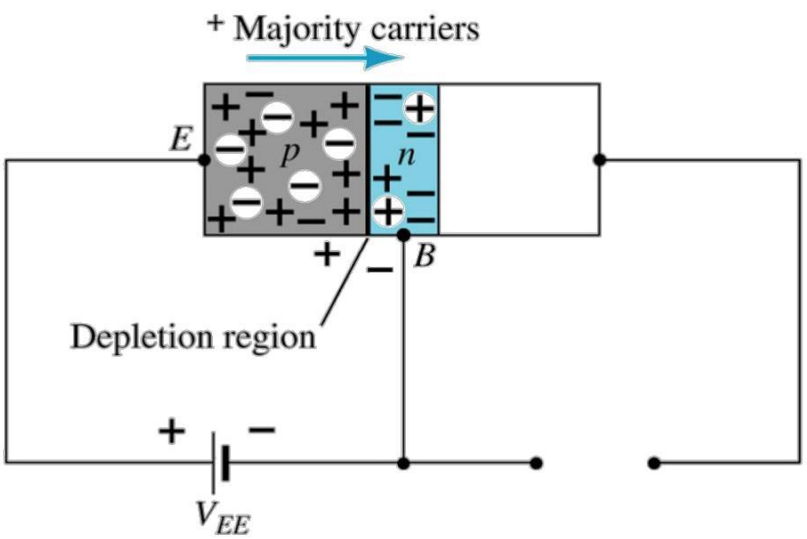

Forward-biased junction of a pnp transistor

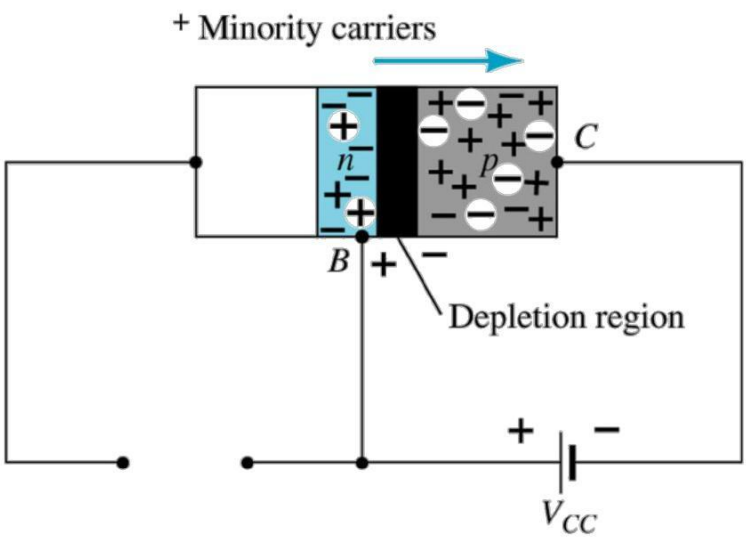

Reverse-biased junction of a pnp transistor

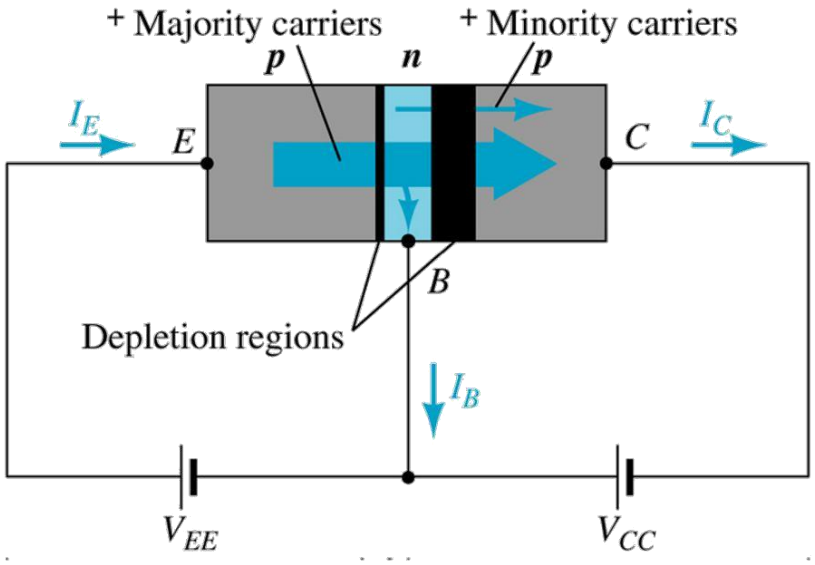

- Both biasing potentials have been applied to a pnp transistor and resulting majority and minority carrier flows indicated.
- Majority carriers (+) will diffuse across the forward-biased p-n junction into the n-type material.
- A very small number of carriers (+) will through n-type material to the base terminal. Resulting IB is typically in order of microamperes.
- The large number of majority carriers will diffuse across the reverse-biased junction into the p-type material connected to the collector terminal.

- Majority carriers can cross the reverse-biased junction because the injected majority carriers will appear as minority carriers in the n-type material.
- Applying KCL to the transistor :

$$I_E = I_C + I_B$$

- The comprises of two components – the majority and minority carriers

$$I_C = I_{Cmajority} + I_{COminority}$$

- I_{CO} – I_C current with emitter terminal open and is called leakage current.

Common-Base Configuration

- Common-base terminology is derived from the fact that the :- base is common to both input and output of the configuration.

  - base is usually the terminal closest to or at ground potential.

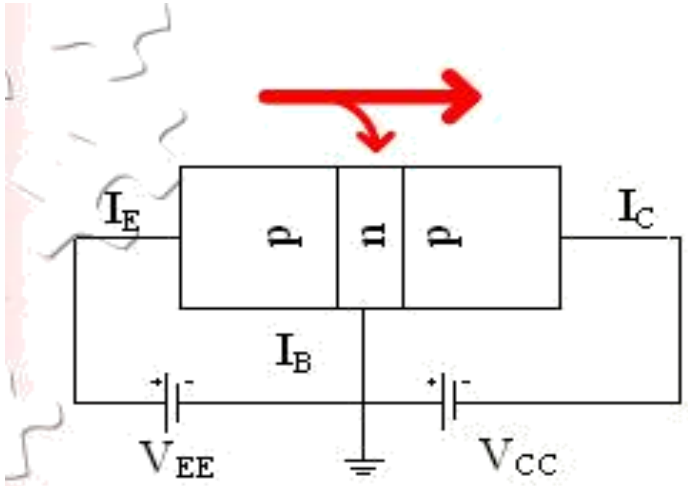

- All current directions will refer to conventional (hole) flow and the arrows in all electronic symbols have a direction defined by this convention.
- Note that the applied biasing (voltage sources) are such as to establish current in the direction indicated for each branch.

I_E
p
n
p
I_C
I_B
V_{EE}
V_{CC}

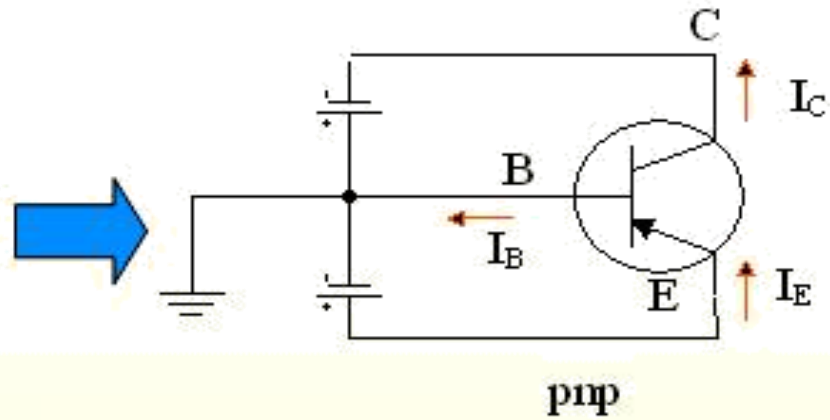
C
I_C
B
I_B
E
I_E
pnp

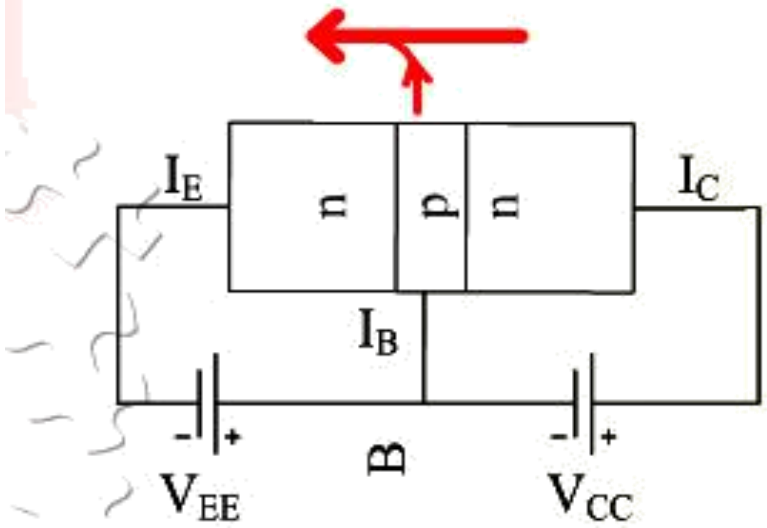
I_E
n
p
n
I_C
I_B
V_{EE}
B
V_{CC}

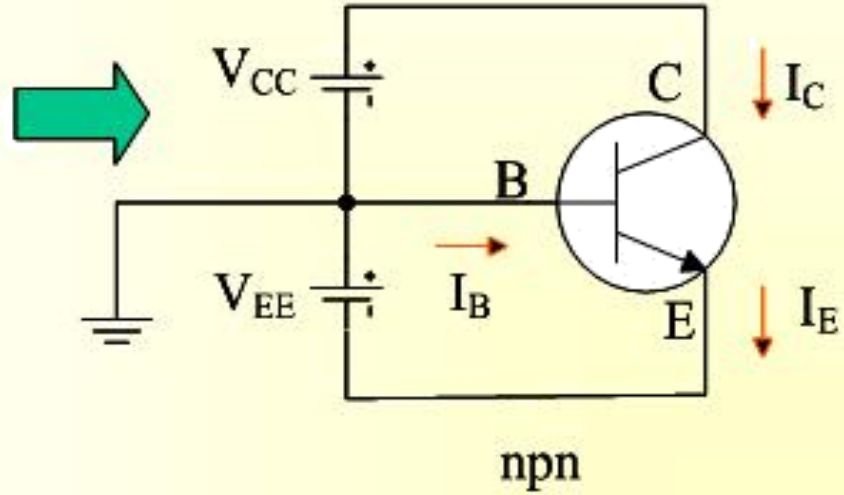
V_{CC}
C
I_C
B
V_{EE}
I_B
E
I_E
npn

- To describe the behavior of common-base amplifiers requires two set of characteristics:
  - Input or driving point characteristics.
  - Output or collector characteristics
- The output characteristics has 3 basic regions:
  - Active region –defined by the biasing arrangements
  - Cutoff region – region where the collector current is 0A
  - Saturation region- region of the characteristics to the left of $V_{CB} = 0V$

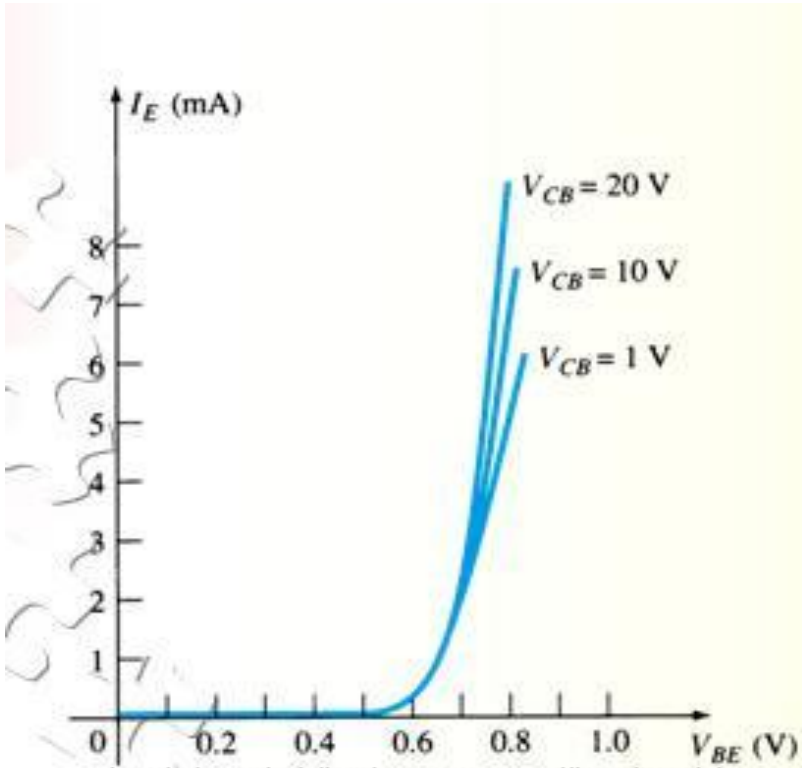

Input characteristics for a common silicon transistor

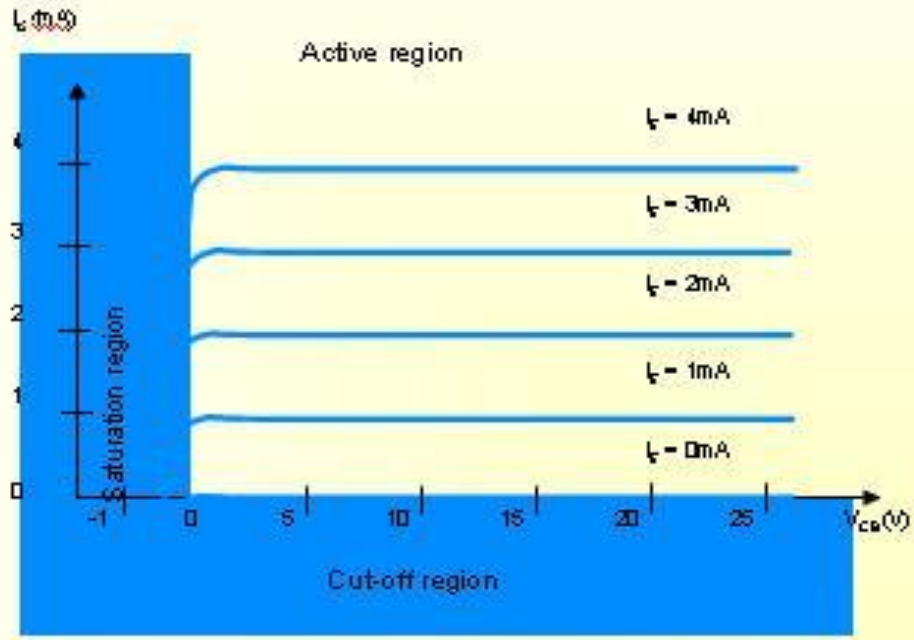

Output of collector characteristics for common-base transistor amplifier

Active region	Saturation region	Cut-off region
• I_E increased, I_C increased • BE junction forward bias and CB junction reverse bias • Refer to the graf, $I_C \approx I_E$ • I_C not depends on V_{CB} • Suitable region for the transistor working as amplifier	• BE and CB junction is forward bias • Small changes in V_{CB} will cause big different to I_C • The allocation for this region is to the left of $V_{CB} = 0$ V.	• Region below the line of $I_E = 0$ A • BE and CB is reverse bias • no current flow at collector, only leakage current

- The curves (output characteristics) clearly indicate that a first approximation to the relationship between IE and IC in the active region is given by

$$I_C \approx IE$$

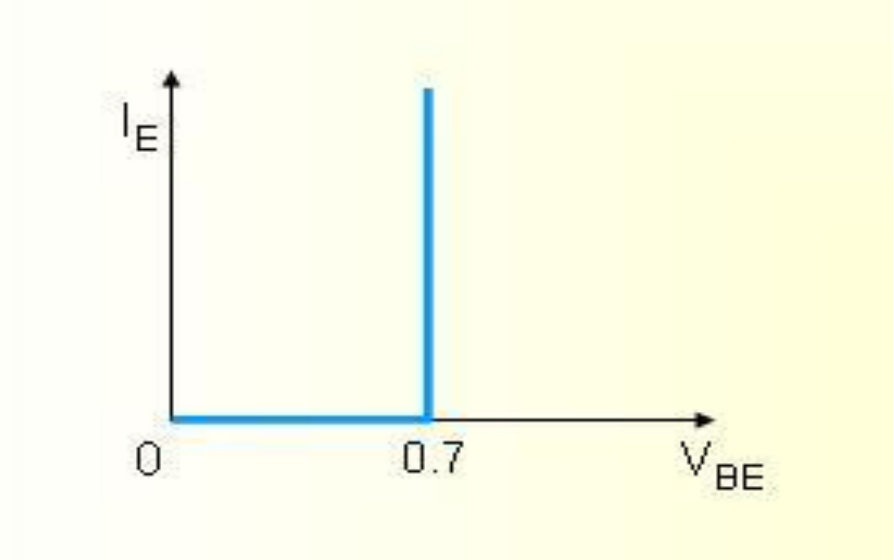

- Once a transistor is in the ‘on’ state, the base-emitter voltage will be assumed to be

$$V_{BE} = 0.7V$$

- In the dc mode the level of I_C and I_E due to the majority carriers are related by a quantity called alpha

$$\alpha = \frac{I_C}{I_E}$$

$$I_C = \alpha I_E + I_{CBO}$$

- It can then be summarize to $I_C = \alpha I_E$ (ignore I_{CBO} due to small value)
- For ac situations where the point of operation moves on the characteristics curve, an ac alpha defined by

$$\alpha = \frac{\Delta I_C}{\Delta I_E}$$

- Alpha a **common base current gain factor** that shows the efficiency by calculating the current percent from current flow from emitter to collector.The value of α is typical from 0.9 ~ 0.998.

Biasing

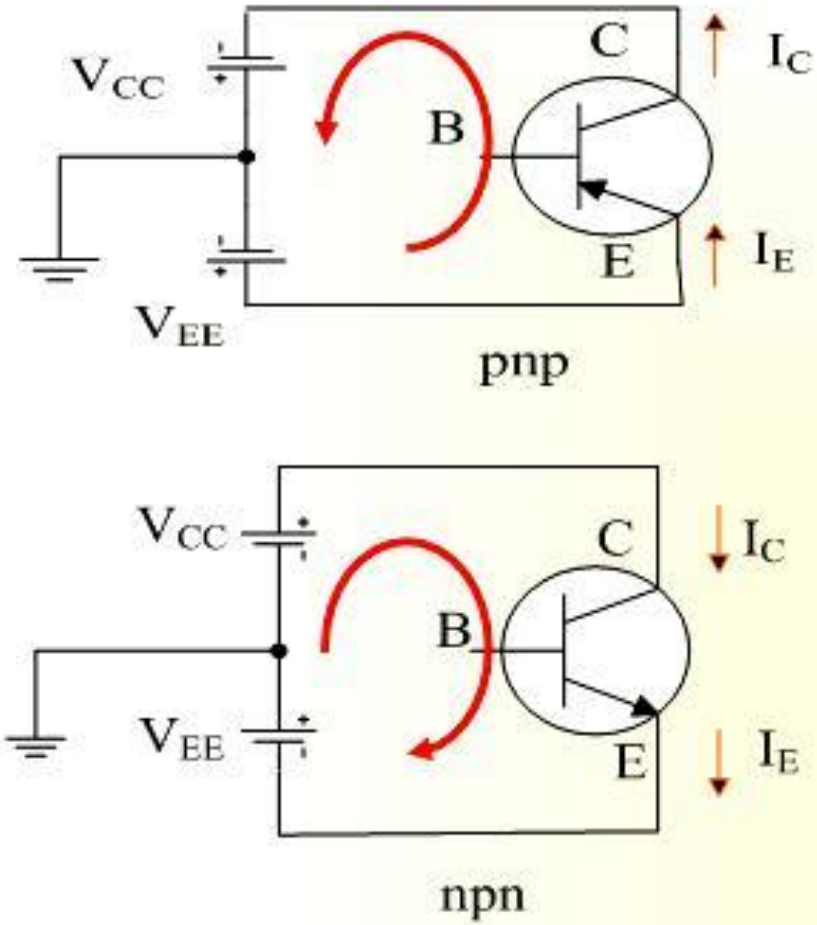

- Proper biasing CB configuration in active region by approximation $I_C \approx I_E$ ($I_B \approx 0$ uA)

Transistor as an amplifier

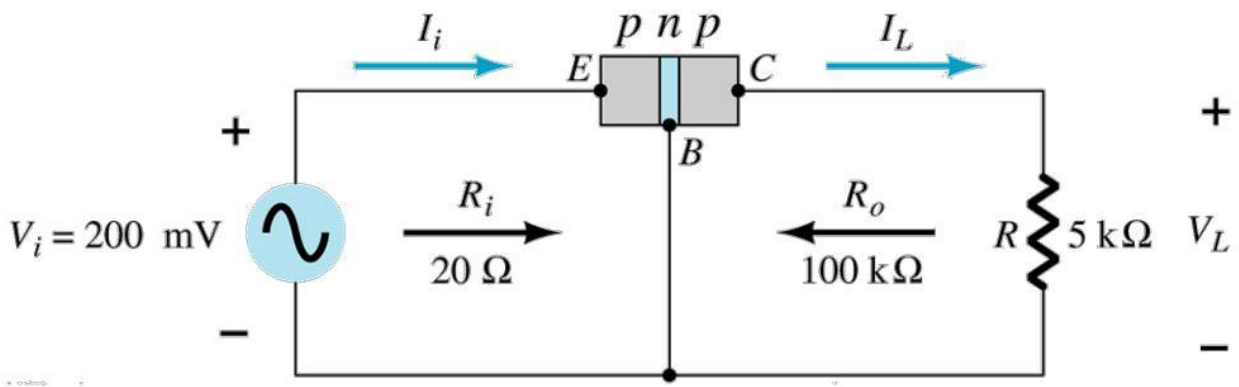

Common-Emitter Configuration

- It is called common-emitter configuration since :
  - emitter is common or reference to both input and output terminals.
  - emitter is usually the terminal closest to or at ground potential.
- Almost amplifier design is using connection of CE due to the high gain for current and voltage.
- Two set of characteristics are necessary to describe the behavior for CE ;input (base terminal) and output (collector terminal) parameters.

Proper Biasing common-emitter configuration in active region

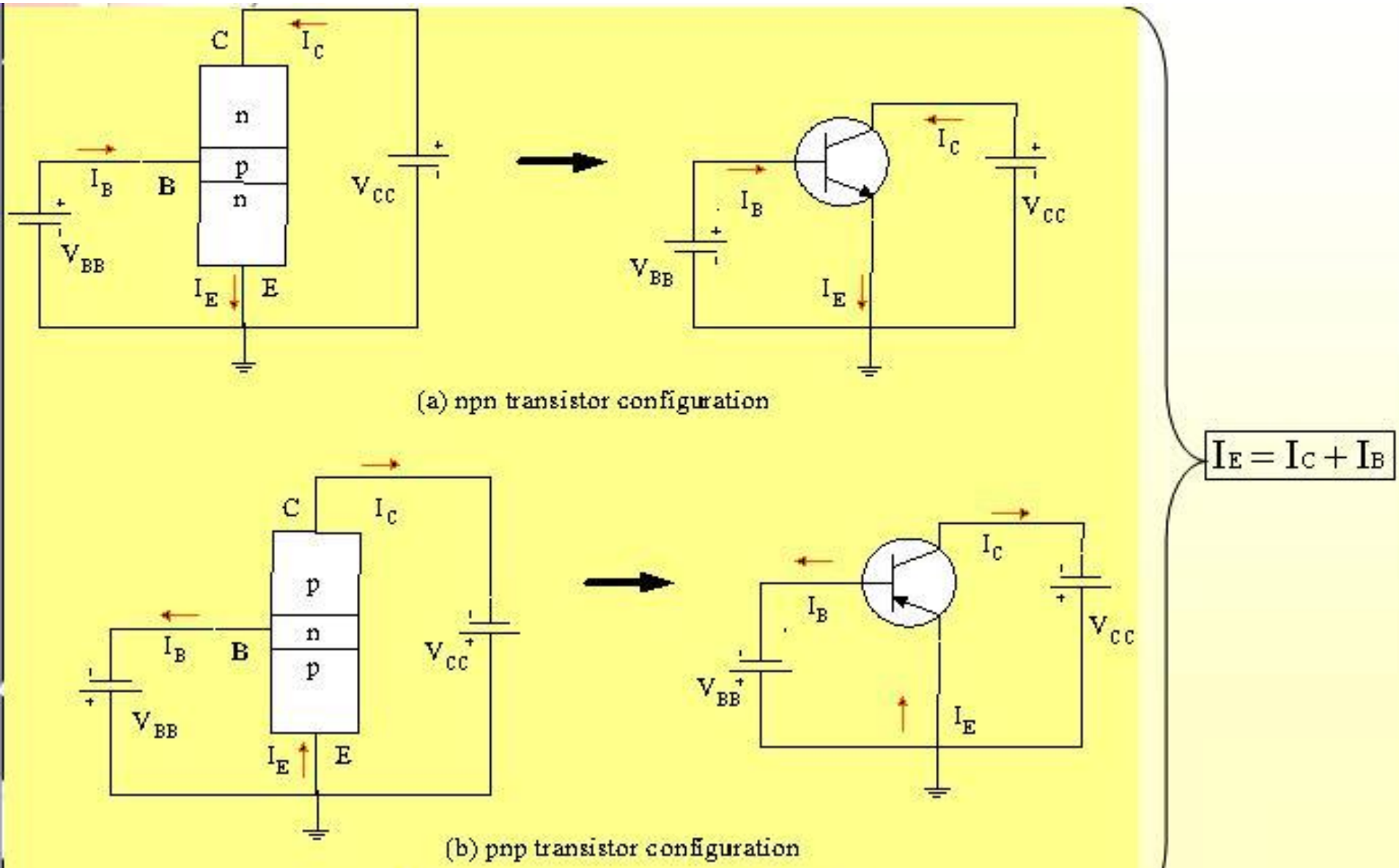

Fig 4.7 : Common-emitter configuration

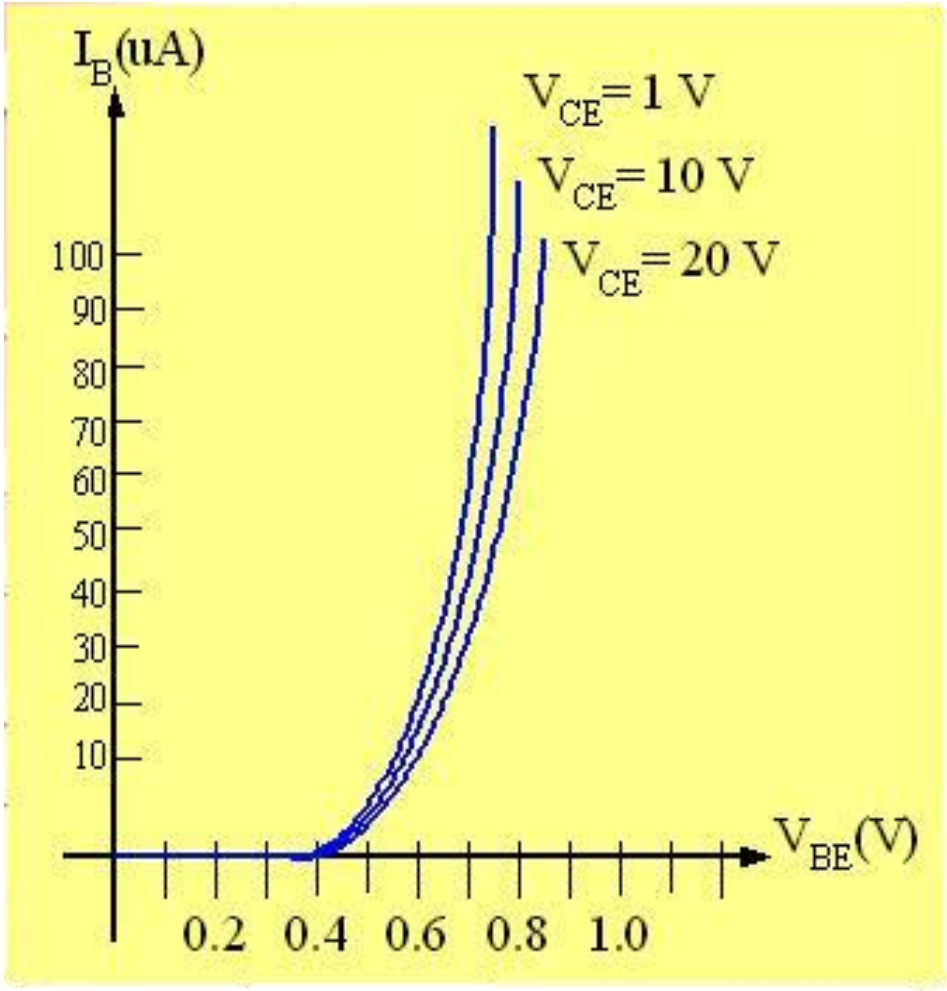

Input characteristics for a common-emitter NPN transistor

- I_B is microamperes compared to miliamperes of I_C.
- I_B will flow when $V_{BE} > 0.7V$ for silicon and 0.3V for germanium
- Before this value I_B is very small and no I_B.
- Base-emitter junction is forward bias
- Increasing V_{CE} will reduce I_B for different values.

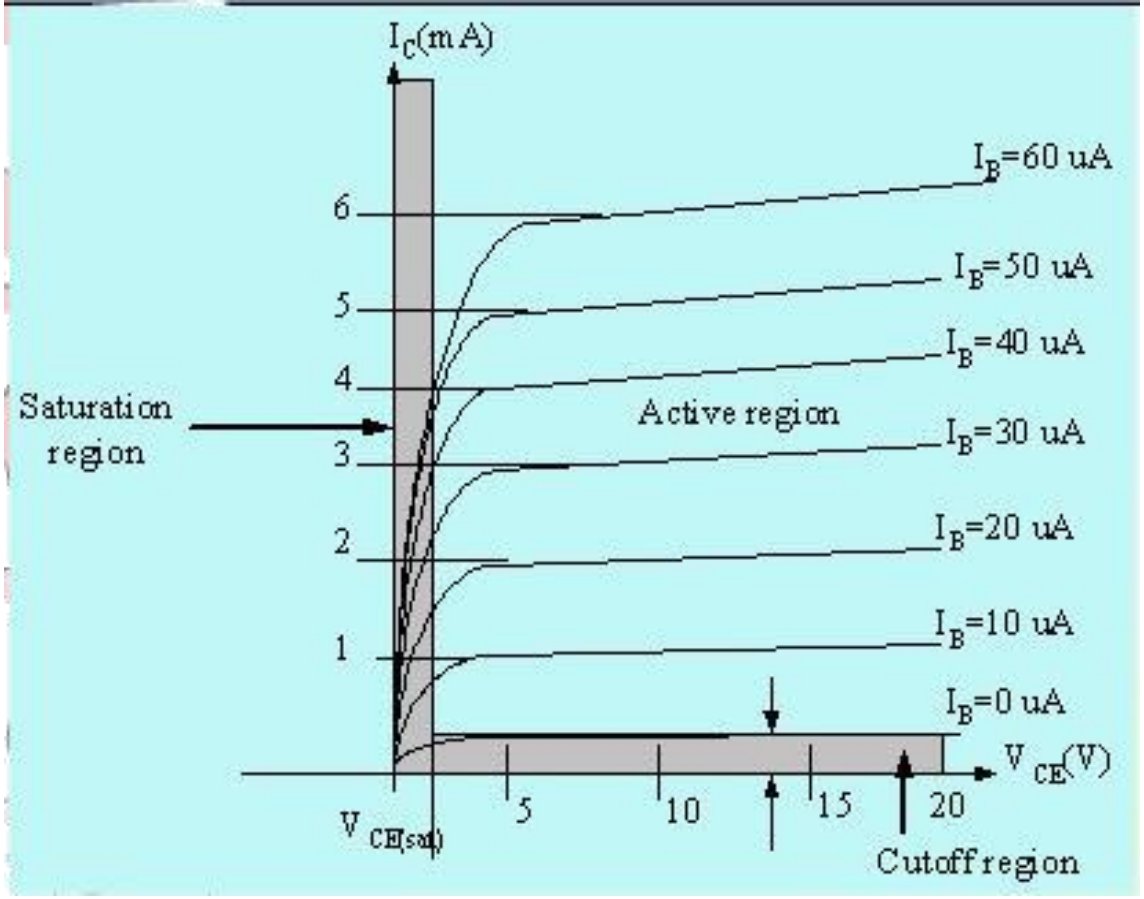

Output characteristics for a common-emitter npn transistor

- For small V_{CE} ($V_{CE} < V_{CESAT}$, I_C increase linearly with increasing of V_{CE}
- $V_{CE} > V_{CESAT}$ I_C not totally depends on V_{CE} → constant I_C
- I_B(uA) is very small compare to I_C (mA). Small increase in I_B cause big increase in I_C
- I_B=0 A → I_{CEO} occur.
- Noticing the value when I_C=0A. There is still some value of current flows.

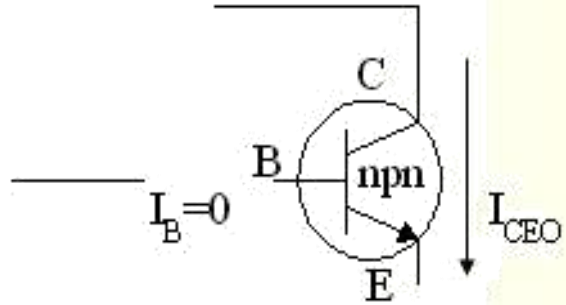

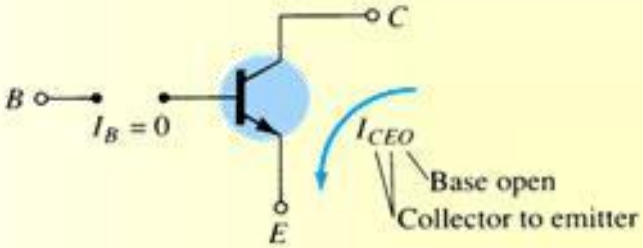

Active region	Saturation region	Cut-off region
• B-E junction is forward bias • C-B junction is reverse bias • can be employed for voltage, current and power amplification	• B-E and C-B junction is forward bias, thus the values of I_B and I_C is too big. • The value of V_{CE} is so small. • Suitable region when the transistor as a logic switch. • NOT and avoid this region when the transistor as an amplifier.	• region below $I_B=0\mu A$ is to be avoided if an undistorted o/p signal is required • B-E junction and C-B junction is reverse bias • $I_B=0$, I_C not zero, during this condition $I_C=I_{CEO}$ where is this current flow when B-E is reverse bias.

Beta (β) or amplification factor

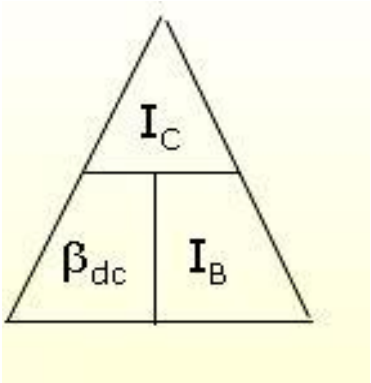

- The ratio of dc collector current (IC) to the dc base current (IB) is dc beta (βdc) which is dc current gain where IC and IB are determined at a particular operating point, Q-point (quiescent point).
- It's define by the following equation:

$$30 < \beta dc < 300 \rightarrow 2N3904$$

- On data sheet, β_{dc}=*hfe* with *h* is derived from ac hybrid equivalent cct. FE are derived from forward-current amplification and common-emitter configuration respectively.

- For ac conditions an ac beta has been defined as the changes of collector current (I_C) compared to the changes of base current (I_B) where I_C and I_B are determined at operating point.
- On data sheet, β_{ac}=*hfe*

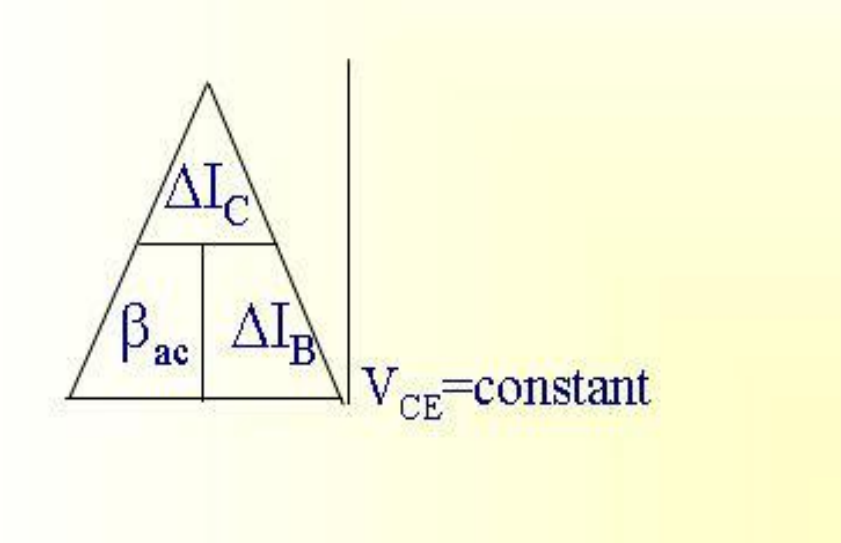

- It can defined by the following equation:

Example

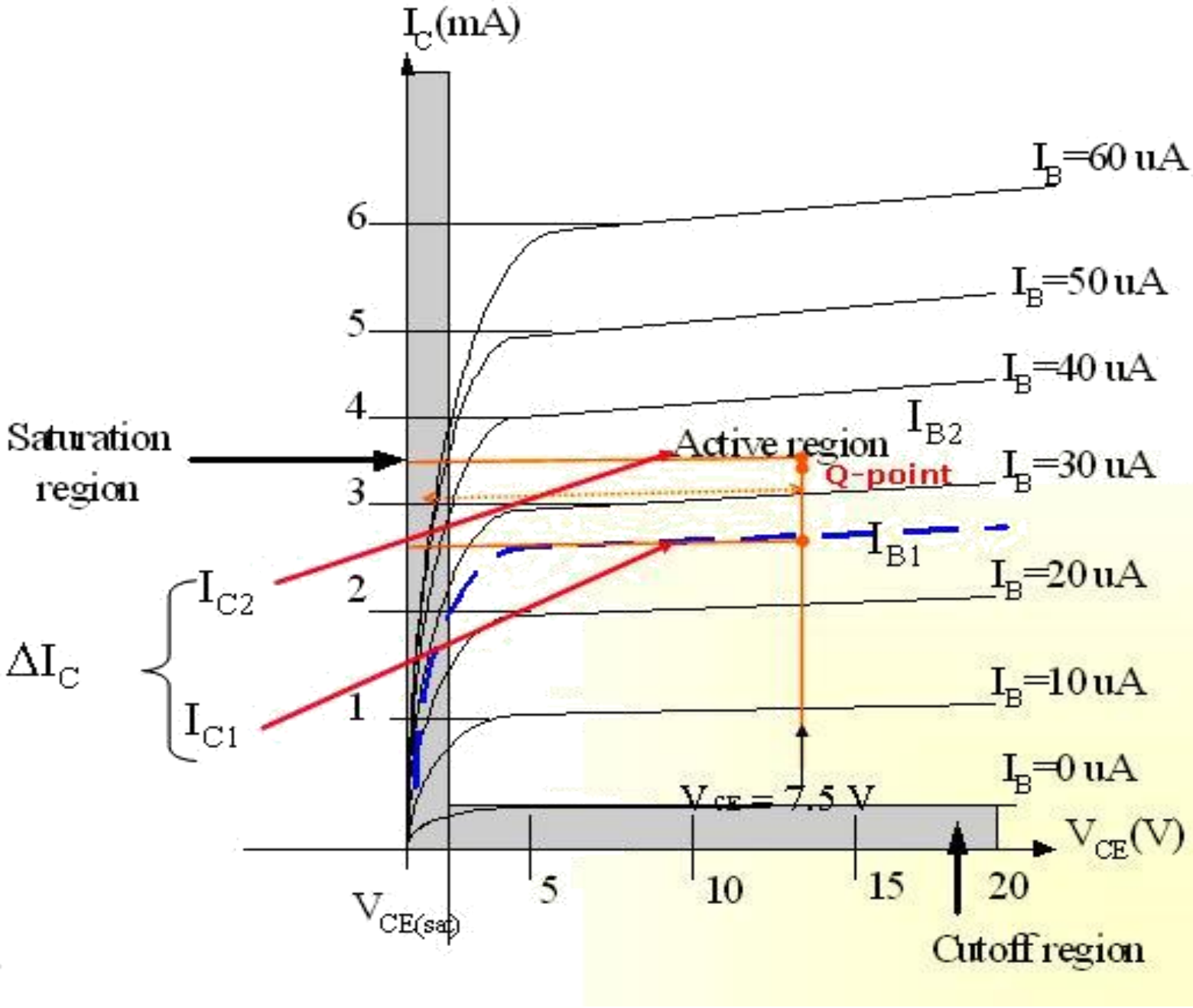

From output characteristics of common emitter configuration, find β_{ac} and β_{dc} with an Operating point at I_B=25 μA and V_{CE} =7.5V.

Solution:

$$\beta_{ac} = \frac{\Delta I_C}{\Delta I_B}\Big|_{V_{ce} = \text{constant}}$$

$$= \frac{I_{C2} - I_{C1}}{I_{B2} - I_{B1}} = \frac{3.2\,m - 2.2\,m}{30\,\mu - 20\,\mu}$$

$$= \frac{1\,m}{10\,\mu} = 100$$

$$\beta_{dc} = \frac{I_C}{I_B}$$

$$= \frac{2.7\,m}{25\,\mu}$$

$$= \underline{\underline{108}}$$

I_C(mA)
I_B=60 uA
I_B=50 uA
I_B=40 uA
I_B=30 uA
I_B=20 uA
I_B=10 uA
I_B=0 uA
6
5
4
3
2
1
Saturation region
Active region
I_{B2}
Q-point
I_{B1}
I_{C2}
ΔI_C
I_{C1}
V_{CE} = 7.5 V
V_{CE}(V)
5
10
15
20
$V_{CE(sat)}$
Cutoff region

Relationship analysis between α and β

CASE 1

$I_E = I_C + I_B$ (1)

subtitute equ. $I_C = \beta I_B$ into (1) we get

$$\underline{\underline{I_E = (\beta + 1) I_B}}$$

CASE 2

known : $\alpha = \dfrac{I_C}{I_E} \Rightarrow I_E = \dfrac{I_C}{\alpha}$ (2)

known : $\beta = \dfrac{I_C}{I_B} \Rightarrow I_B = \dfrac{I_C}{\beta}$ (3)

subtitute (2) and (3) into (1) we get,

$$\underline{\underline{\alpha = \frac{\beta}{\beta + 1}}} \quad \text{and} \quad \underline{\underline{\beta = \frac{\alpha}{1 - \alpha}}}$$

Common – Collector Configuration

- Also called emitter-follower (EF).
- It is called common-emitter configuration since both the signal source and the load share the collector terminal as a common connection point.
- The output voltage is obtained at emitter terminal.
- The input characteristic of common-collector configuration is similar with common-emitter. configuration.
- Common-collector circuit configuration is provided with the load resistor connected from emitter to ground.
- It is used primarily for impedance-matching purpose since it has high input impedance and low output impedance.

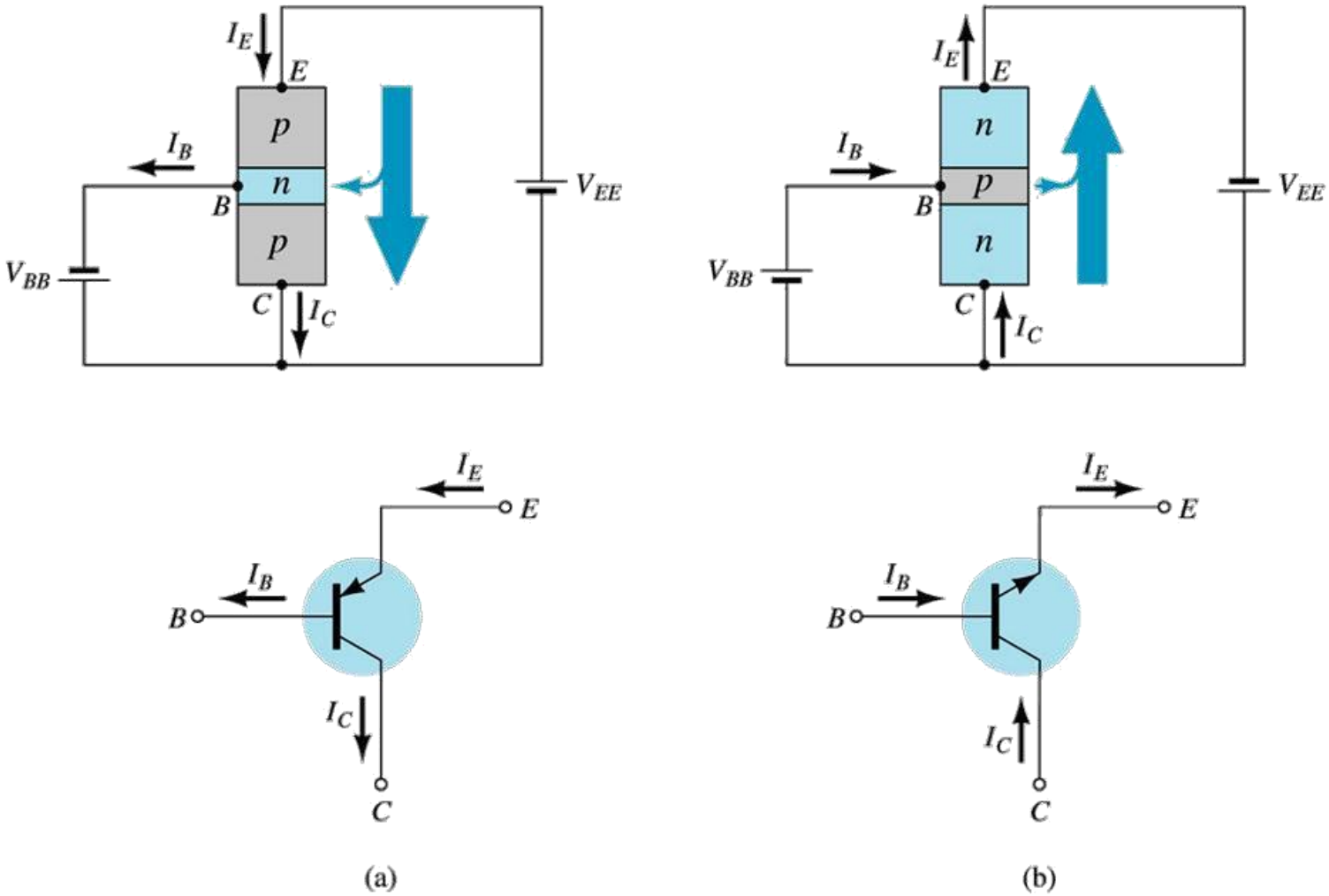

Notation and symbols used with the common-collector configuration: (a) pnp transistor ; (b) npn transistor.

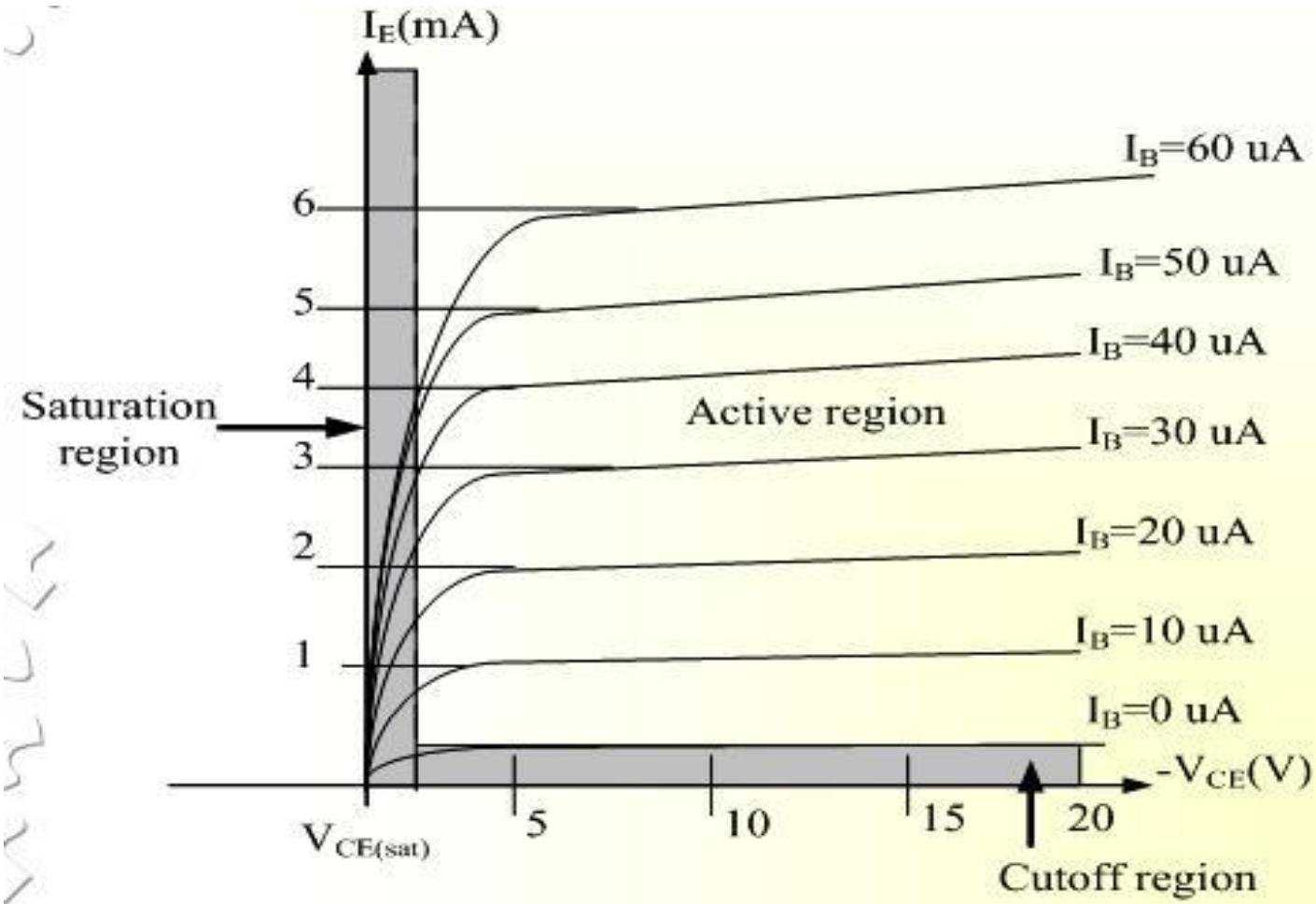

Fig 4.9 : Output characteristic in CC configuration for npn transistor

- For the common-collector configuration, the output characteristics are a plot of I_E vs V_{CE} for a range of values of I_B.

Limits of Operation

- Many BJT transistor used as an amplifier. Thus it is important to notice the limits of operations.
- At least 3 maximum values is mentioned in data sheet.
- There are:

  a) Maximum power dissipation at collector: P_{Cmax} or P_D

  b) Maximum collector-emitter voltage: V_{CEmax} sometimes named as $V_{BR(CEO)}$ or V_{CEO}.

  c) Maximum collector current: ICmax
- There are few rules that need to be followed for BJT transistor used as an amplifier. The rules are:

  i) transistor need to be operate in active region!

  ii) $I_C < I_{Cmax}$

  ii) $P_C < P_{Cmax}$

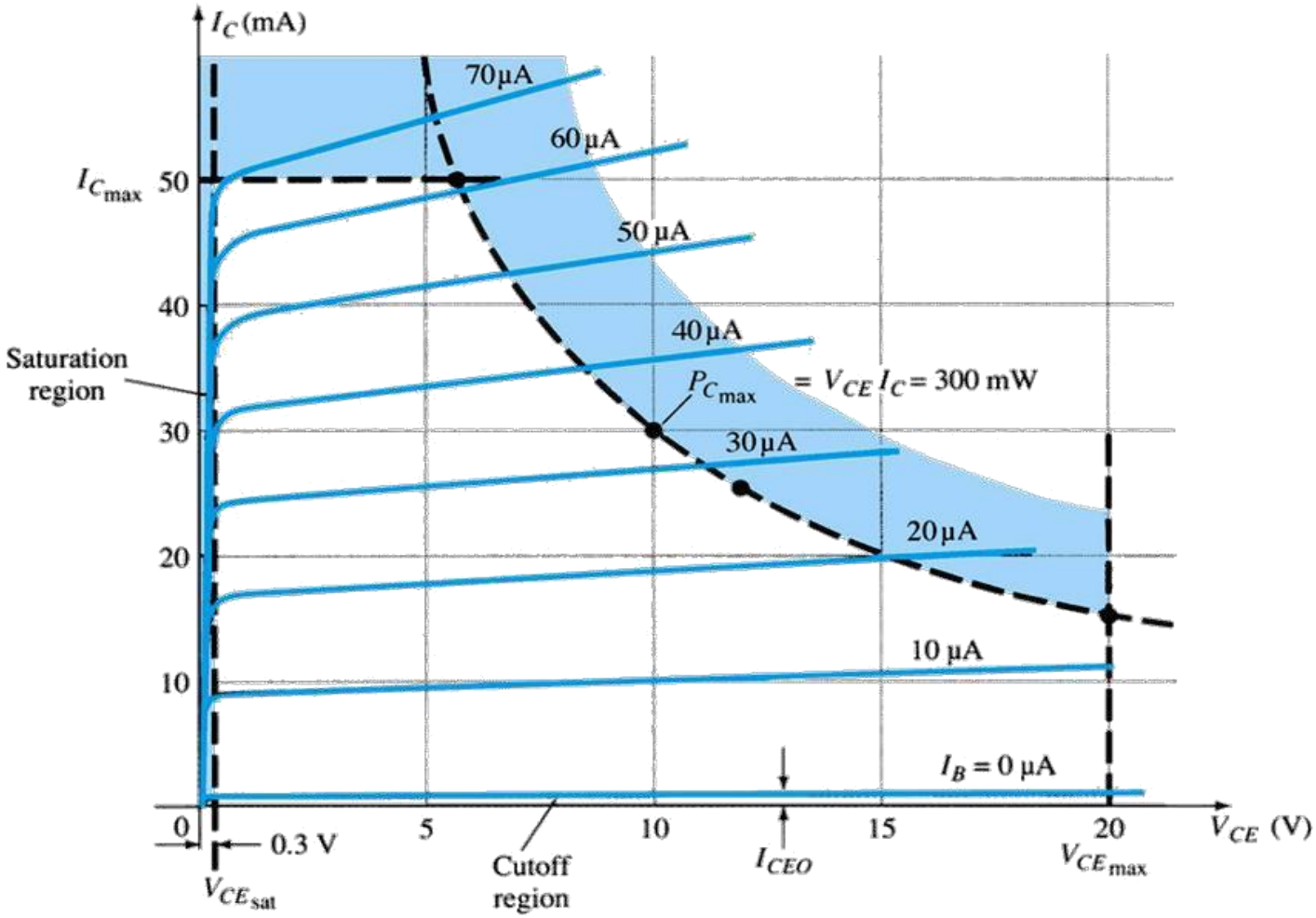

Note: V_{CE} is at maximum and I_C is at minimum (I_{CMAX}=I_{CEO}) in the cutoff region.

I_C is at maximum and V_{CE} is at minimum

(V_{CE} max = V_{cesat} = V_{CEO}) in the saturation region. The transistor operates in the active region between saturation and cutoff.

Example 1:

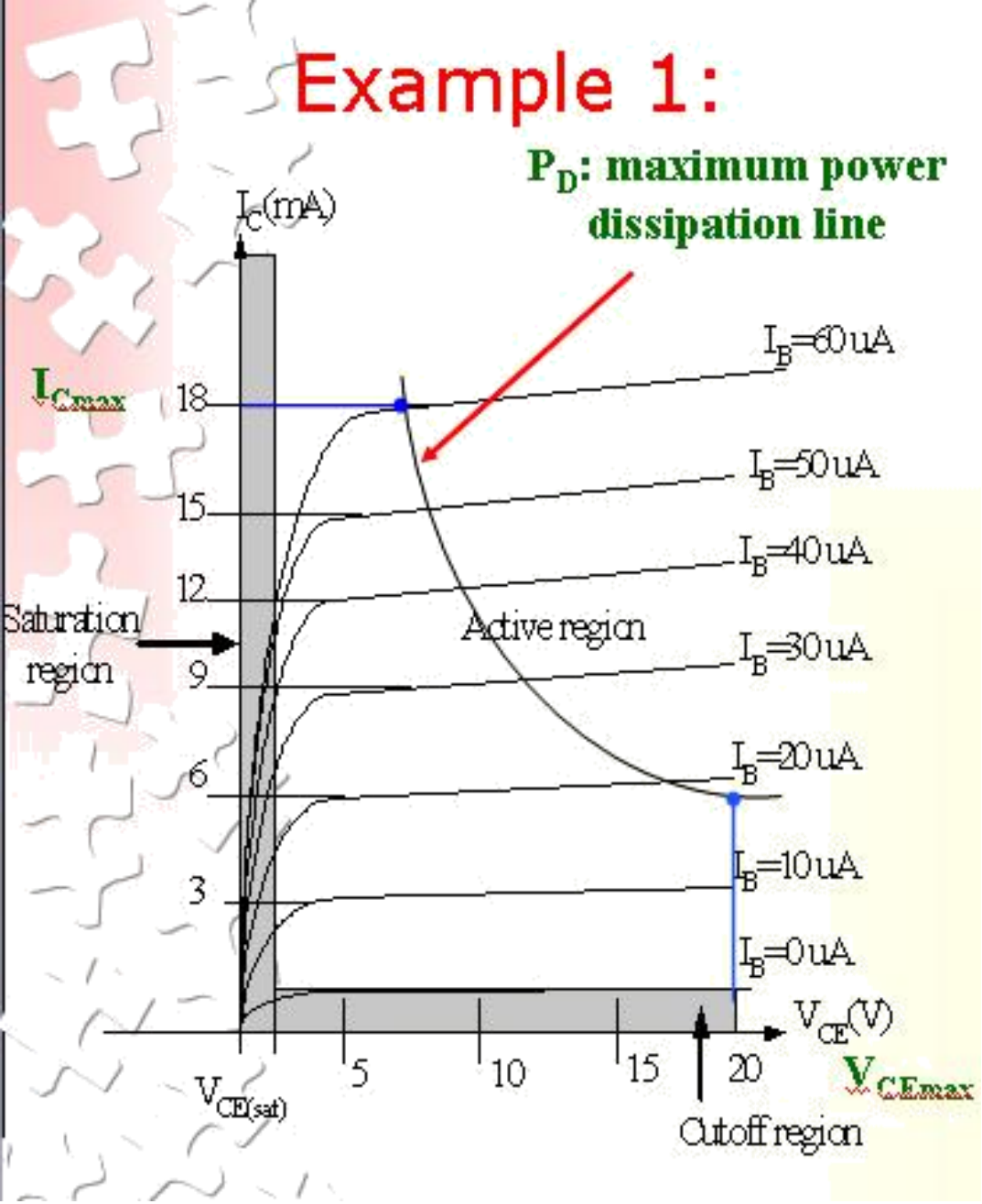

Refer to the fig.

Step1:

The maximum collector power dissipation,

$$P_D = I_{CMAX} \times V_{CEmax} \quad (1)$$

$$= 18m \times 20 = 360 \text{ mW}$$

Step 2:

At any point on the characteristics the product of and must be equal to 360 mW.

Ex. 1. If choose I_{Cmax}= 5 mA, substitute into the (1), we get

$$V_{CEmax} I_{Cmax} = 360 \text{ mW}$$

V_{CEmax}(5 m)=360/5=<u>7.2 V</u>

Ex.2. If choose V_{CEmax}=18 V, substitute into (1), we get

$$V_{CEmax} I_{Cmax} = 360 \text{ mW}$$

(10) I_{CMAX}=360m/18=<u>20 mA</u>

Derating P_{Dmax}

- P_{DMAX} is usually specified at 25°C.
- The higher temperature goes, the less is P_{DMAX}
- Example;
  - A derating factor of 2mW/°C indicates the power dissipation is reduced 2mW each degree centigrade increase of temperature.

UNIT 4

Transistor Biasing and Stabilization

Transistor Biasing

The basic function of transistor is amplification. The process of raising the strength of weak signal without any change in its general shape is referred as faithful amplification. For faithful amplification it is essential that:-

1. Emitter-Base junction is forward biased
2. Collector- Base junction is reversed biased
3. Proper zero signal collector current

The proper flow of zero signal collector current and the maintenance of proper collector emitter voltage during the passage of signal is called transistor biasing.

WHY BIASING?

If the transistor is not biased properly, it would work inefficiently and produce distortion in output signal.

HOW A TRANSISTOR CAN BE BIASED?

A transistor is biased either with the help of battery or associating a circuit with the transistor. The later method is more efficient and is frequently used. The circuit used for transistor biasing is called the biasing circuit.

BIAS STABILITY

- Through proper biasing, a desired quiescent operating point of the transistor amplifier in the active region (linear region) of the characteristics is obtained. It is desired that once selected the operating point should remain stable. The maintenance of operating point stable is called Stabilisation.

- The selection of a proper quiescent point generally depends on the following factors:
  - (a) The amplitude of the signal to be handled by the amplifier and distortion level in signal
  - (b) The load to which the amplifier is to work for a corresponding supply voltage

- The operating point of a transistor amplifier shifts mainly with changes in temperature, since the transistor parameters — *β, I_{CO} and V_{BE} (where the symbols carry their usual meaning)—are functions of* temperature.

The DC Operating Point

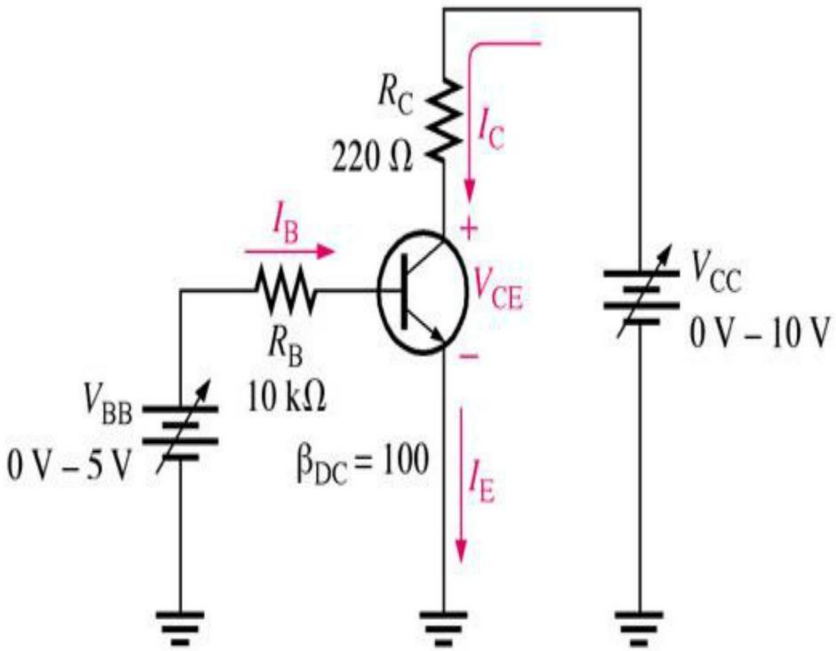

For a transistor circuit to amplify it must be properly biased with dc voltages. The dc operating point between saturation and cutoff is called the **Q-point.** The goal is to set the Q-point such that that it does not go into saturation or cutoff when an a ac signal is applied.

(a)

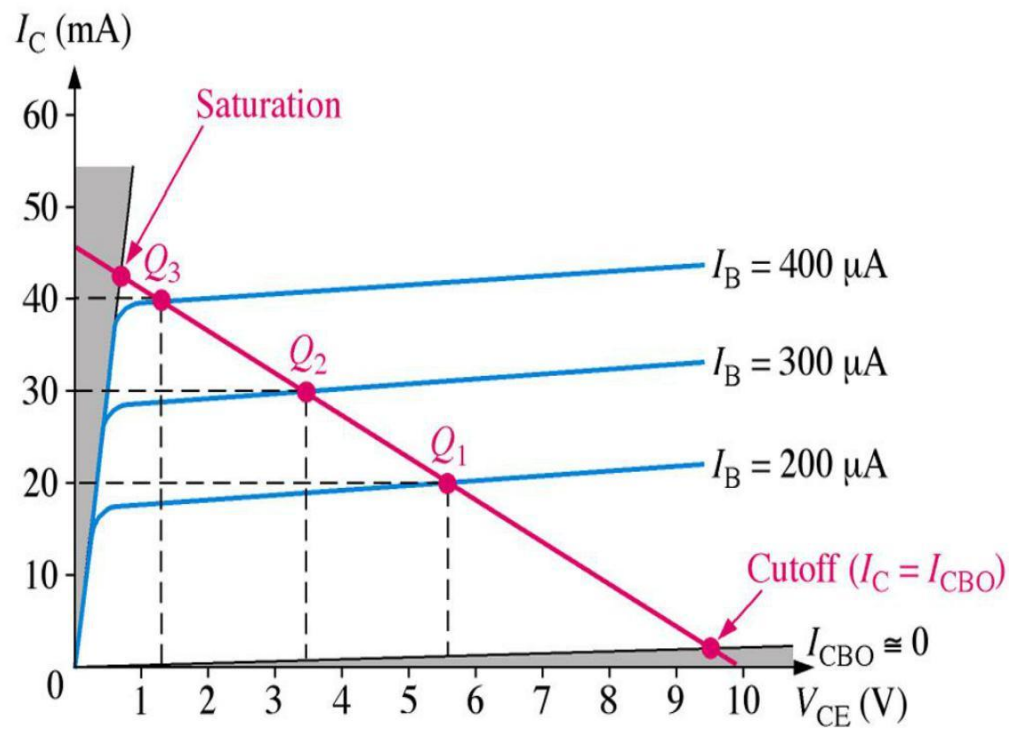

DC biased circuit

Requirements of biasing network

- Ensuring proper zero signal collector current.
- Ensuring V_{CE} not falling below 0.5V for Ge transistor and 1V for Silicon transistor at any instant.
- Ensuring Stabilization of operating point. (zero signal I_C and V_{CE})

The Thermal Stability of Operating Point (S_{Ico})

❖ **Stability Factor *S:-*** The stability factor *S, as the change of collector current with respect to the reverse saturation* current, keeping β *and VBE constant. This can be written as:*

The Thermal Stability Factor : S_{Ico}

$$S_{Ico} = \left.\frac{\partial I_c}{\partial I_{co}}\right|_{V_{be},\ \beta}$$

This equation signifies that I_c Changes S_{Ico} times as fast as I_{co}

Differentiating the equation of Collector Current $I_C = (1+\beta)I_{co} + \beta I_b$ & rearranging the terms we can write

$$S_{Ico} = \frac{1+\beta}{1-\beta\,(\partial I_b/\partial I_C)}$$

It may be noted that Lower is the value of S_{Ico} better is the stability

Various Biasing Circuits

- **Fixed Bias Circuit**
- **Fixed Bias with Emitter Resistor**
- **Collector to Base Bias Circuit**
- **Potential Divider Bias Circuit**

The Fixed Bias Circuit

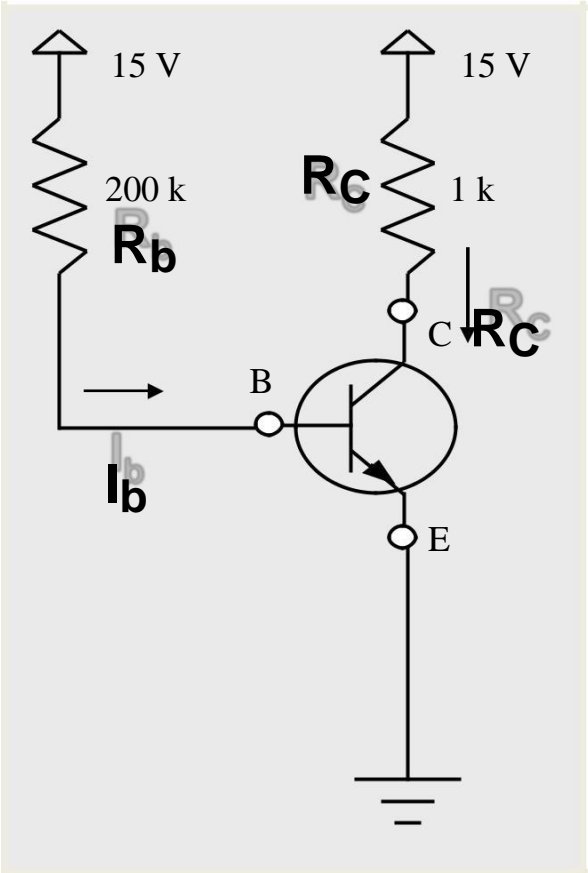

The Thermal Stability Factor : S_{Ico}

$$S_{Ico} = \left.\frac{\partial I_C}{\partial I_{co}}\right|_{V_{be},\beta}$$

General Equation of S_{Ico} Comes out to be

$$S_{Ico} = \frac{1+\beta}{1-\beta\,(\partial I_b/\partial I_C)}$$

Applying KVL through Base Circuit we can write, $I_b R_b + V_{be} = V_{cc}$

Diff w. r. t. I_C, we get $(\partial I_b / \partial I_c) = 0$

$S_{Ico} = (1+\beta)$ is very large

Indicating high un-stability

Merits:

- It is simple to shift the operating point anywhere in the active region by merely changing the base resistor (R_B).
- A very small number of components are required.

Demerits:

- The collector current does not remain constant with variation in temperature or power supply voltage. Therefore the operating point is unstable.
- When the transistor is replaced with another one, considerable change in the value of β can be expected. Due to this change the operating point will shift.
- For small-signal transistors (e.g., not power transistors) with relatively high values of β (i.e., between 100 and 200), this configuration will be prone to thermal runaway. In particular, the stability factor, which is a measure of the change in collector current with changes in reverse saturation current, is approximately β+1. To ensure absolute stability of the amplifier, a stability factor of less than 25 is preferred, and so small-signal transistors have large stability factors.

Usage:

- Due to the above inherent drawbacks, fixed bias is rarely used in linear circuits (i.e., those circuits which use the transistor as a current source). Instead, it is often used in circuits where transistor is used as a switch. However, one application of fixed bias is to achieve crude automatic gain control in the transistor by feeding the base resistor from a DC signal derived from the AC output of a later stage.

Fixed bias with emitter resistor

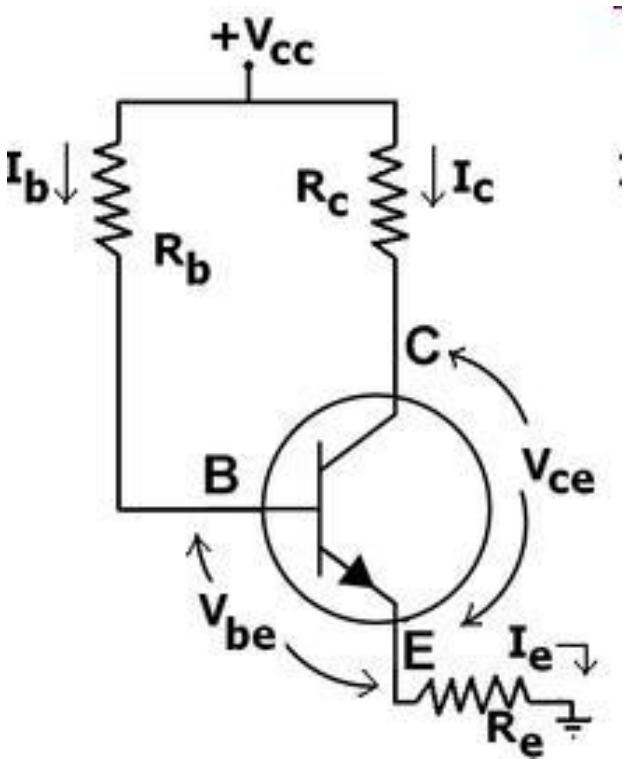

The fixed bias circuit is modified by attaching an external resistor to the emitter. This resistor introduces negative feedback that stabilizes the Q-point.

Merits:

• The circuit has the tendency to stabilize operating point against changes in temperature and β-value.

Demerits:

• As β-value is fixed for a given transistor, this relation can be satisfied either by keeping R_E very large, or making R_B very low.

➢ If R_E is of large value, high V_{CC} is necessary. This increases cost as well as precautions necessary while handling.

➢ If R_B is low, a separate low voltage supply should be used in the base circuit. Using two supplies of different voltages is impractical.

• In addition to the above, R_E causes ac feedback which reduces the voltage gain of the amplifier.

Usage:

The feedback also increases the input impedance of the amplifier when seen from the base, which can be advantageous. Due to the above disadvantages, this type of biasing circuit is used only with careful consideration of the trade-offs involved.

The Collector to Base Bias Circuit

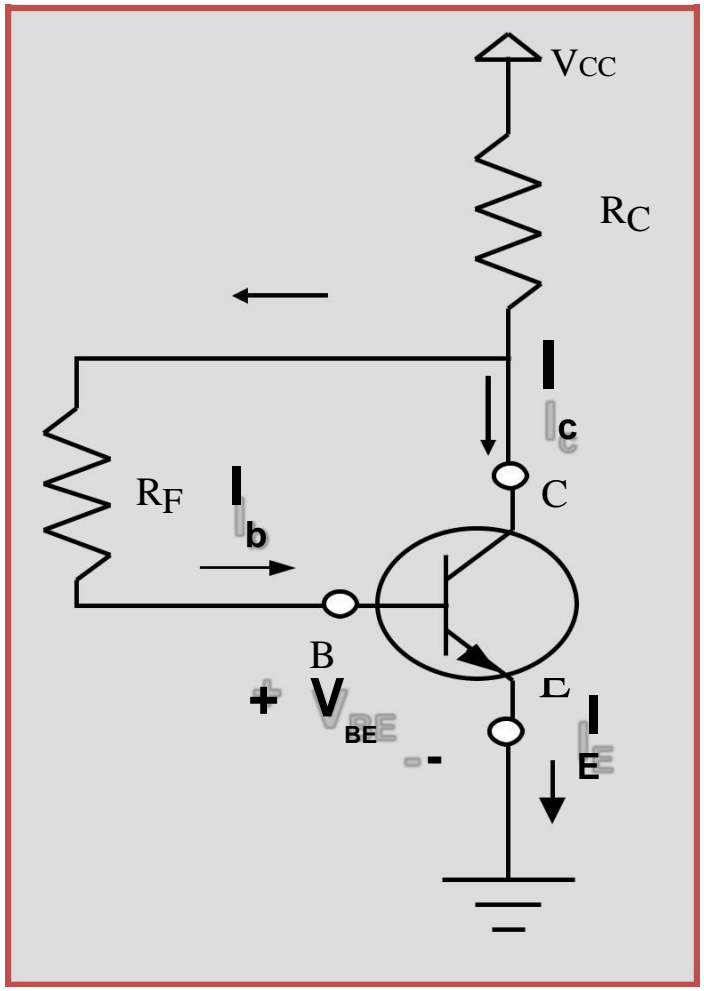

This configuration employs negative feedback to prevent thermal runaway and stabilize the operating point. In this form of biasing, the base resistor R_F is connected to the collector instead of connecting it to the DC source V_{CC}. So any thermal runaway will induce a voltage drop across the R_C resistor that will throttle the transistor's base current.

Applying KVL through base circuit

we can write $(I_b + I_C) R_C + I_b R_f + V_{be} = V_{cc}$

Diff. w. r. t. I_C we get

$(\partial I_b / \partial I_c) = - R_C / (R_f + R_C)$

Therefore, $S_{Ico} = (1+\beta) \dfrac{}{1 + [\beta R_C / (R_C + R_f)]}$

Which is less than $(1+\beta)$, signifying better thermal stability

Merits:

- Circuit stabilizes the operating point against variations in temperature and β (i.e. replacement of transistor)

Demerits:

- As β -value is fixed (and generally unknown) for a given transistor, this relation can be satisfied either by keeping R_c fairly large or making R_f very low.

➢ If R_c is large, a high V_{cc} is necessary, which increases cost as well as precautions necessary while handling.

➢ If R_f is low, the reverse bias of the collector–base region is small, which limits the range of collector voltage swing that leaves the transistor in active mode.

•The resistor R_f causes an AC feedback, reducing the voltage gain of the amplifier. This undesirable effect is a trade-off for greater Q-point stability.

Usage: The feedback also decreases the input impedance of the amplifier as seen from the base, which can be advantageous. Due to the gain reduction from feedback, this biasing form is used only when the trade-off for stability is warranted.

The Potential Divider Bias Circuit

This is the most commonly used arrangement for biasing as it provide good bias stability. In this arrangement the emitter resistance 'R_E' provides stabilization. The resistance 'R_E' cause a voltage drop in a direction so as to reverse bias the emitter junction. Since the emitter-base junction is to be forward biased, the base voltage is obtained from R_1-R_2 network. The net forward bias across the emitter base junction is equal to V_B- dc voltage drop across 'R_E'. The base voltage is set by Vcc and R_1 and R_2. The dc bias circuit is independent of transistor current gain. In case of amplifier, to avoid the loss of ac signal, a capacitor of large capacitance is connected across R_E. The capacitor offers a very small reactance to ac signal and so it passes through the condensor.

The Potential Divider Bias Circuit

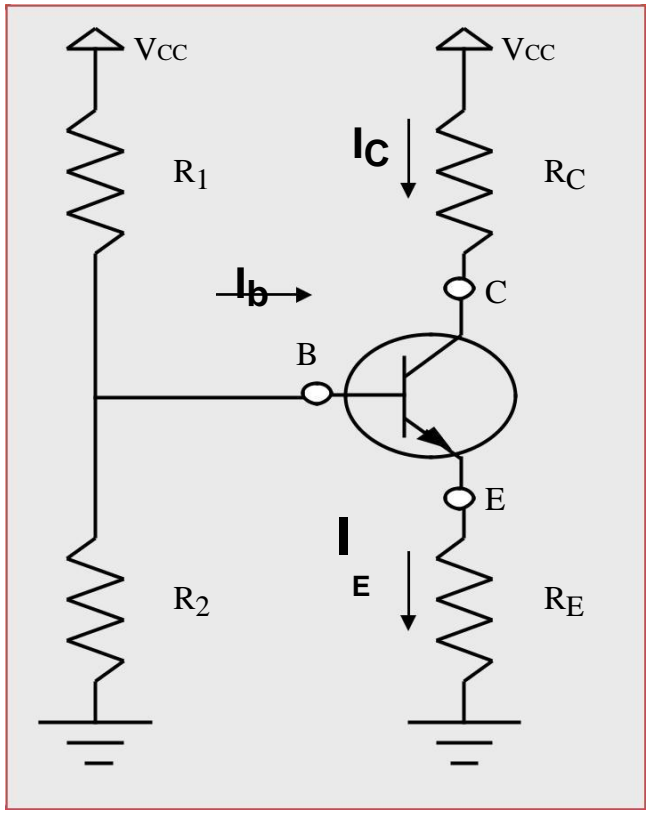

To find the stability of this circuit we have to convert this circuit into its Thevenin's Equivalent circuit

$$R_{th} = \frac{R_1 * R_2}{R_1 + R_2} \quad \& \quad V_{th} = \frac{V_{cc} R_2}{R_1 + R_2}$$

The Potential Divider Bias Circuit

Thevenin Equivalent Ckt

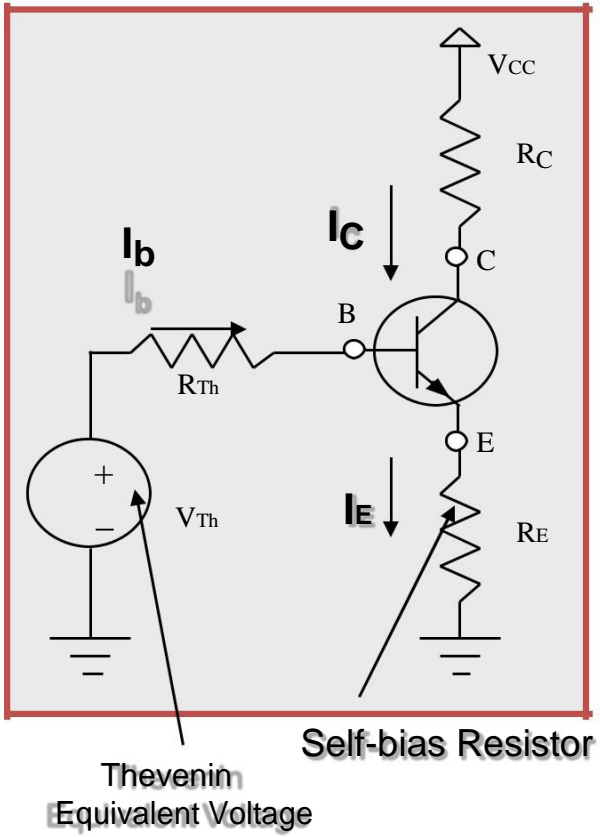

Applying KVL through input base circuit

we can write $I_b R_{Th} + I_E R_E + V_{be} = V_{Th}$

Therefore, $I_b R_{Th} + (I_C + I_b) R_E + V_{BE} = V_{Th}$

Diff. w. r. t. I_C & rearranging we get

$(\partial I_b / \partial I_c) = - R_E / (R_{Th} + R_E)$

Therefore,

$$S_{Ico} = \frac{1+\beta}{1+\left[\beta \frac{R_E}{R_E + R_{Th}}\right]}$$

This shows that S_{Ico} is inversely proportional to R_E and It is less than (1+β), signifying better thermal stability

Merits:

- Operating point is almost independent of β variation.
- Operating point stabilized against shift in temperature.

Demerits:

- As β-value is fixed for a given transistor, this relation can be satisfied either by keeping R_E fairly large, or making R1||R2 very low.
  - If R_E is of large value, high V_{CC} is necessary. This increases cost as well as precautions necessary while handling.
  - If R1 || R2 is low, either R1 is low, or R2 is low, or both are low. A low R1 raises V_B closer to V_C, reducing the available swing in collector voltage, and limiting how large R_C can be made without driving the transistor out of active mode. A low R2 lowers Vbe, reducing the allowed collector current. Lowering both resistor values draws more current from the power supply and lowers the input resistance of the amplifier as seen from the base.
  - AC as well as DC feedback is caused by RE, which reduces the AC voltage gain of the amplifier. A method to avoid AC feedback while retaining DC feedback is discussed below.

Usage:

The circuit's stability and merits as above make it widely used for linear circuits.

Summary

- The Q-point is the best point for operation of a transistor for a given collector current.
- The purpose of biasing is to establish a stable operating point (Q-point).
- The linear region of a transistor is the region of operation within saturation and cutoff.
- Out of all the biasing circuits, potential divider bias circuit provides highest stability to operating point.

Summary of Biasing Techniques

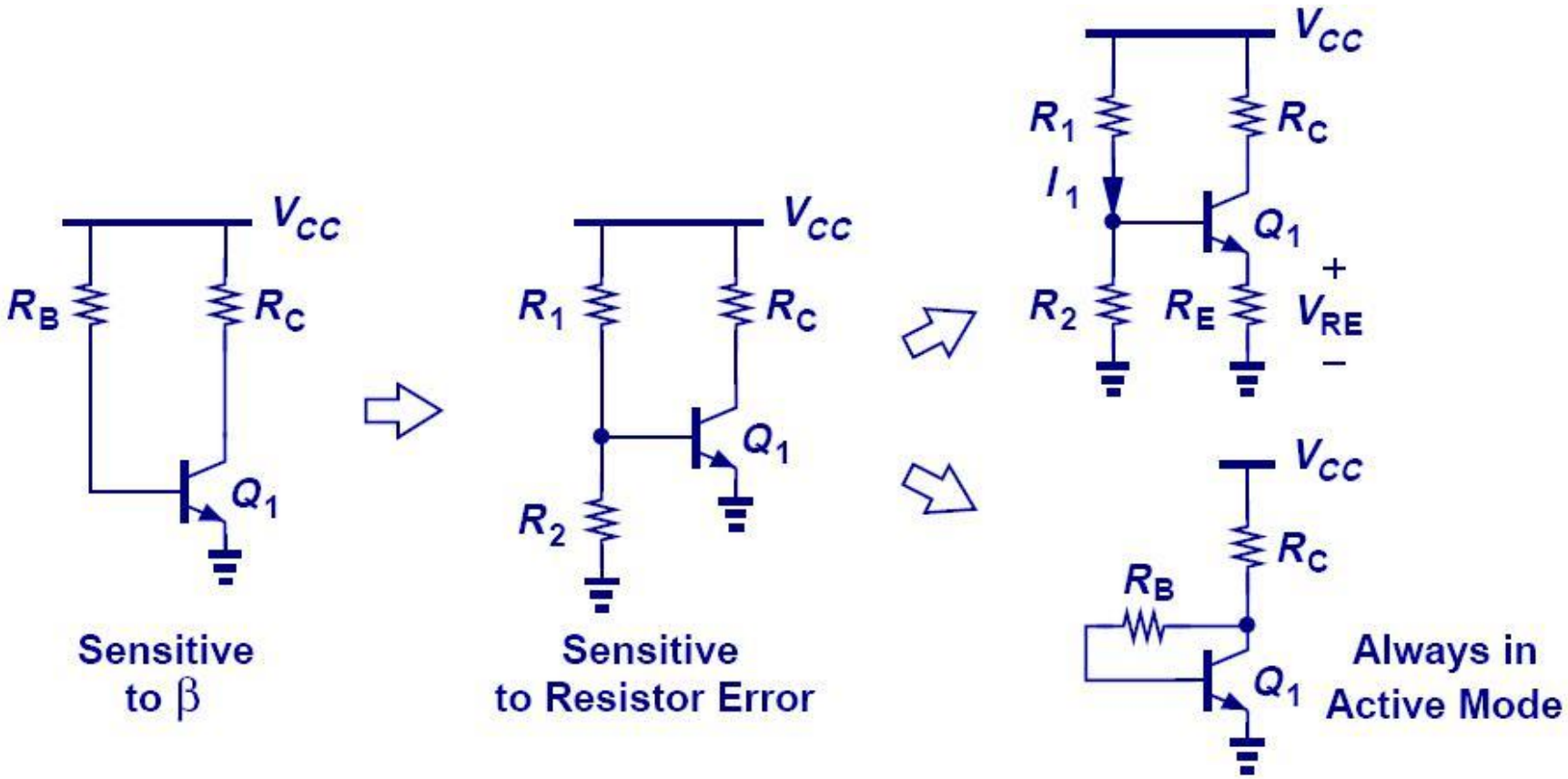

UNIT V

Field Effect Transistor and FET Amplifiers

The Field Effect Transistor (FET)

- In 1945, Shockley had an idea for making a solid state device out of semiconductors.
- He reasoned that a strong electrical field could cause the flow of electricity within a nearby semiconductor.
- He tried to build one, but it didn't work.
- Three years later, Brattain & Bardeen built the first working transistor, the germanium point -contact transistor, which was designed as the junction (sandwich) transistor.
- In 1960 Bell scientist John Atalla developed a new design based on Shockley's original field-effect theories.
- By the late 1960s, manufacturers converted from junction type integrated circuits to field effect devices.

The Field Effect Transistor (FET)

- Field effect devices are those in which current is controlled by the action of an electron field, rather than carrier injection.
- Field-effect transistors are so named because a weak electrical signal coming in through one electrode creates an electrical field through the rest of the transistor.
- The FET was known as a “unipolar” transistor.
- The term refers to the fact that current is transported by carriers of one polarity (majority), whereas in the conventional bipolar transistor carriers of both polarities (majority and minority) are involved.

The Field Effect Transistor (FET)

The family of FET devices may be divided into :

- Junction FET
- Depletion Mode MOSFET
- Enhancement Mode MOSFET

Junction FETs (JFETs)

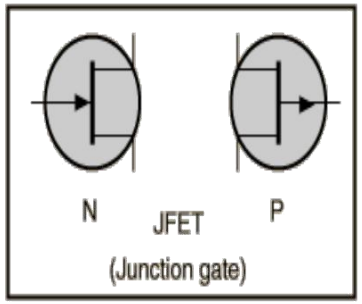

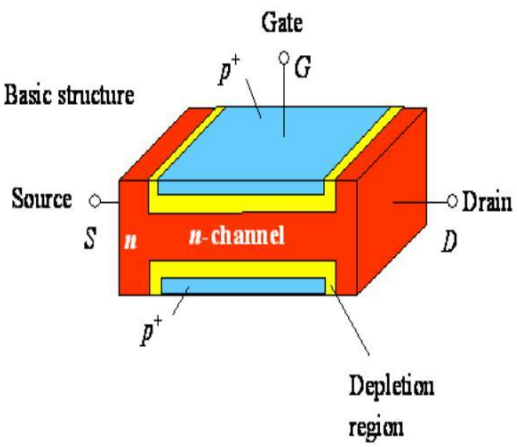

- JFETs consists of a piece of high-resistivity semiconductor material (usually Si) which constitutes a channel for the majority carrier flow.

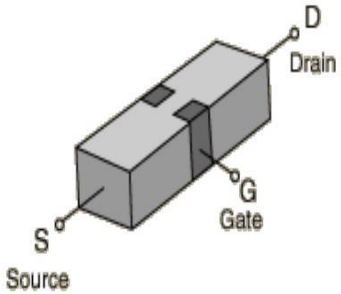

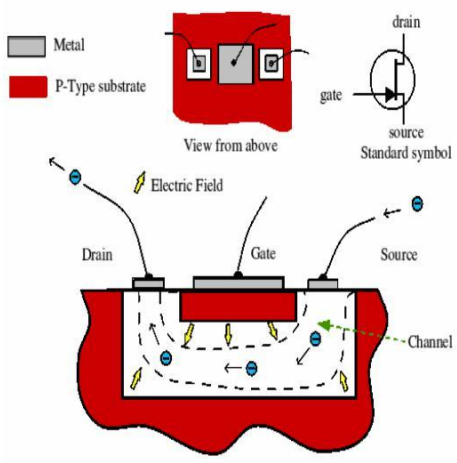

- Conducting semiconductor channel between two ohmic contacts – source & drain

Junction FETs

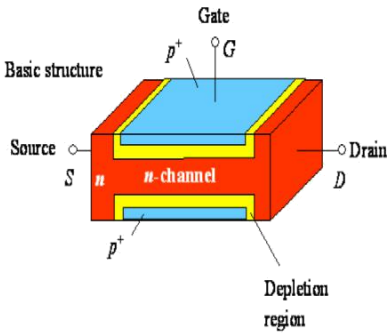

- JFET is a high-input resistance device, while the BJT is comparatively low.
- If the channel is doped with a donor impurity, n-type material is formed and the channel current will consist of electrons.
- If the channel is doped with an acceptor impurity, p-type material will be formed and the channel current will consist of holes.
- N-channel devices have greater conductivity than p-channel types, since electrons have higher mobility than do holes; thus n-channel JFETs are approximately twice as efficient conductors compared to their p-channel counterparts.

Junction FETs (JFETs)

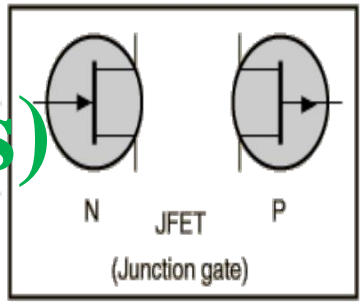

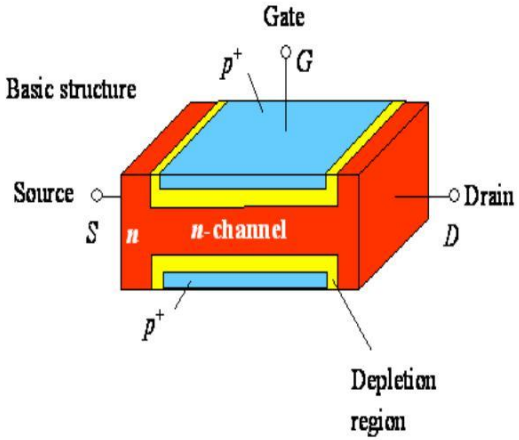

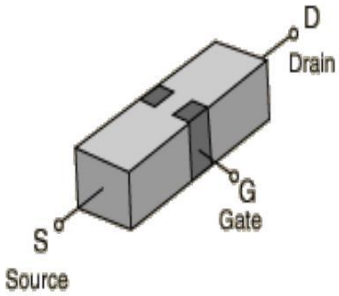

- The magnitude of this current is controlled by a voltage applied to a gate, which is a reverse-biased.

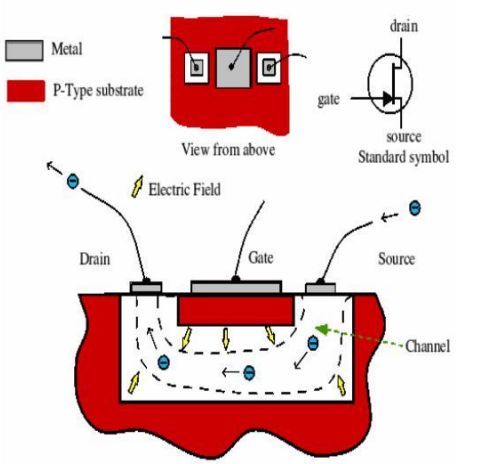

- The fundamental difference between JFET and BJT devices: when the JFET junction is reverse-biased the gate current is practically zero, whereas the base current of the BJT is always some value greater than zero.

Basic structure of JFETs

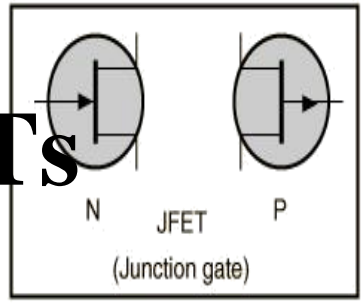

- In addition to the channel, a JFET contains two ohmic contacts: the source and the drain.
- The JFET will conduct current equally well in either direction and the source and drain leads are usually interchangeable.

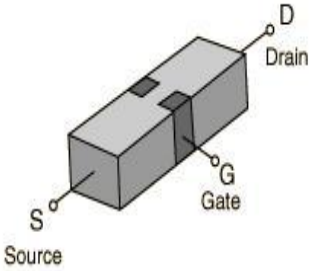

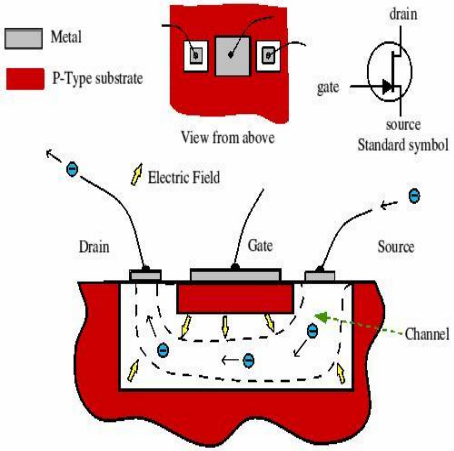

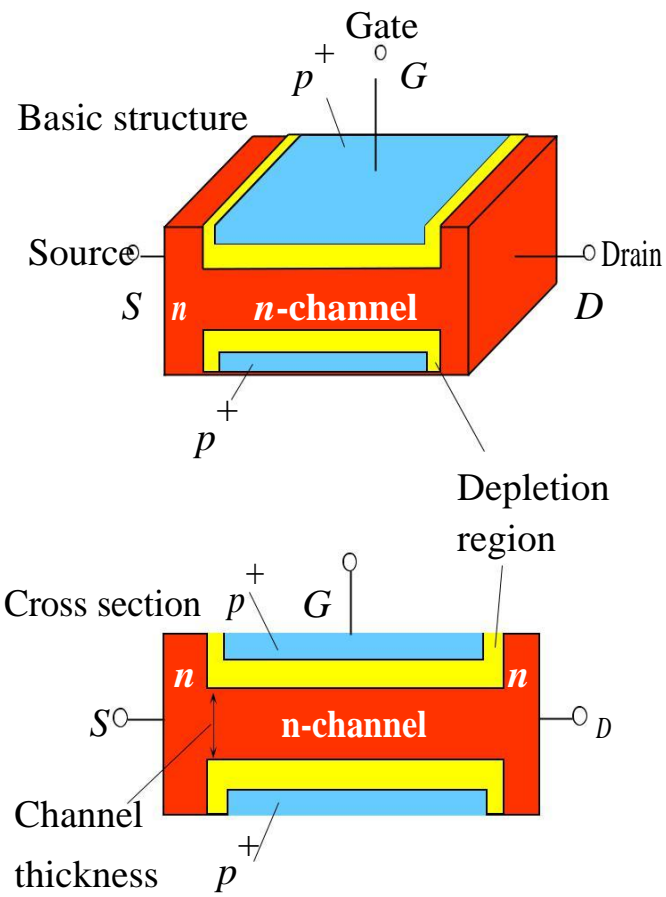

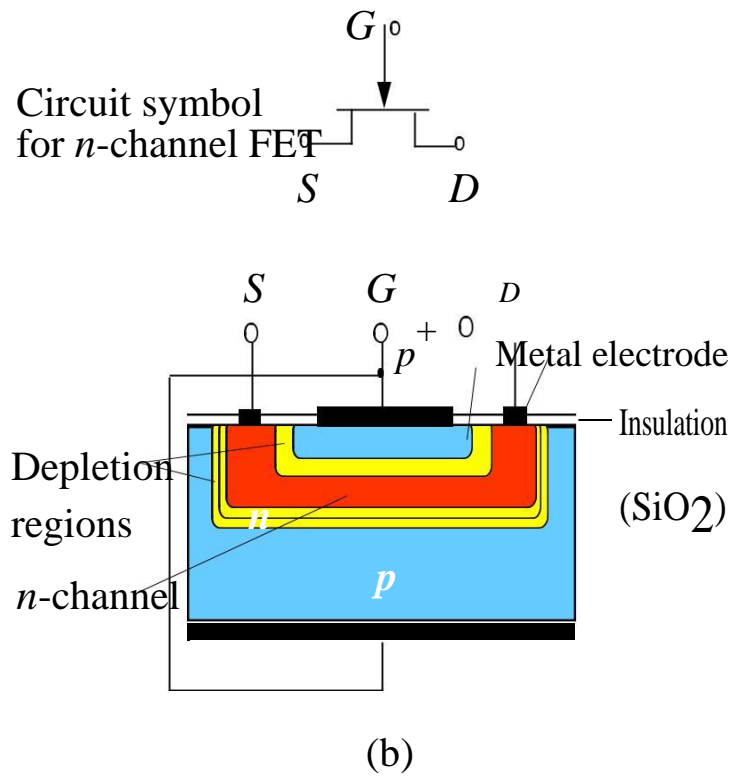

(a)The basic structure of the junction field effect transistor (JFET) with an *n*-channel. The two p^+ regions are electrically connected and form the gate. (b) A simplified sketch of the cross section of a more practical *n*-channel JFET.

N-channel JFET

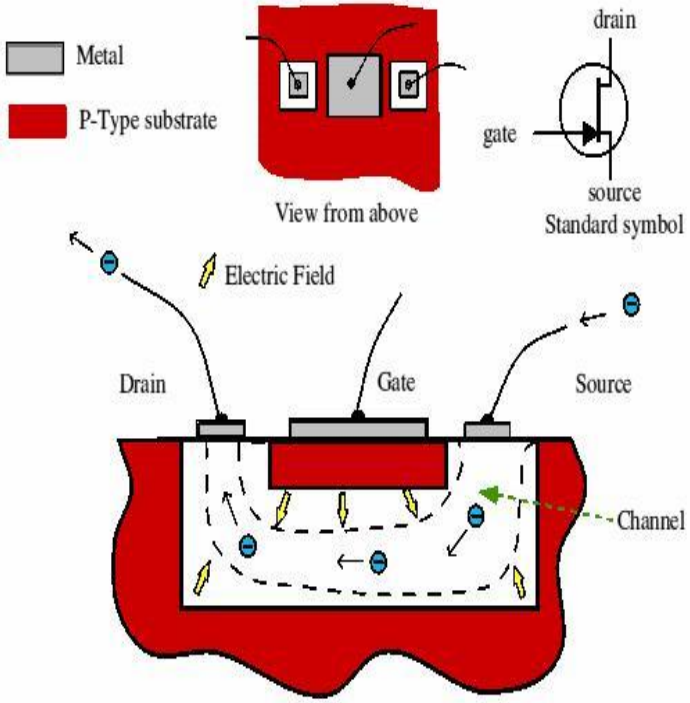

- This transistor is made by forming a channel of N-type material in a *P-type substrate*.
- Three wires are then connected to the device.
- One at each end of the channel.
- One connected to the substrate.
- In a sense, the device is a bit like a PN-junction diode, except that there are two wires connected to the N-type side.

How JFET Function

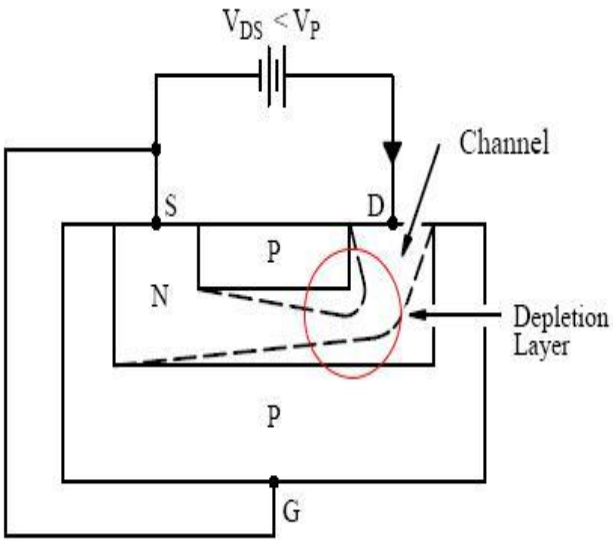

- The gate is connected to the source.
- Since the pn junction is reverse-biased, little current will flow in the gate connection.
- The potential gradient established will form a depletion layer, where almost all the electrons present in the n-type channel will be swept away.
- The most depleted portion is in the high field between the G and the D, and the least-depleted area is between the G and the S.

How JFET Function

- Because the flow of current along the channel from the (+ve) drain to the (-ve) source is really a flow of free electrons from S to D in the n-type Si, the magnitude of this current will fall as more Si becomes depleted of free electrons.
- There is a limit to the drain current (I_D) which increased V_{DS} can drive through the channel.
- This limiting current is known as I_{DSS} (*Drain-to-Source current with the gate shorted to the source*).

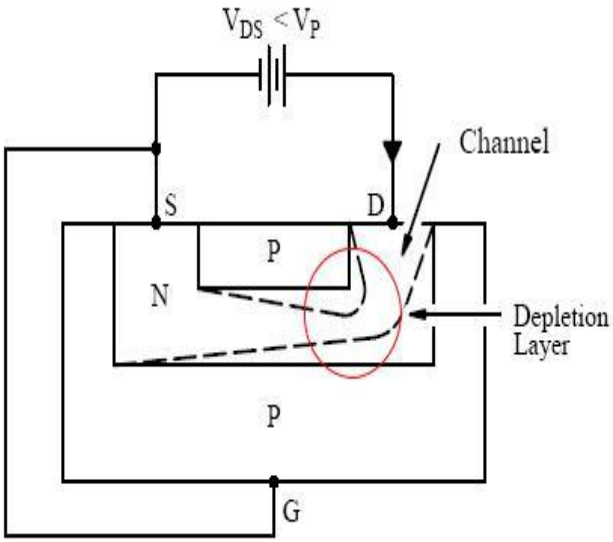

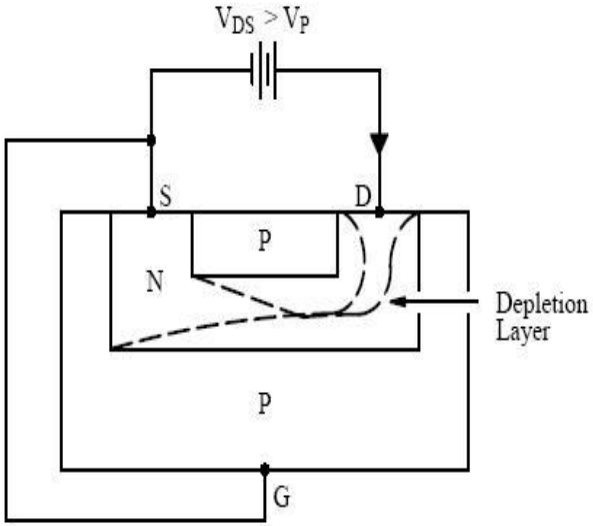

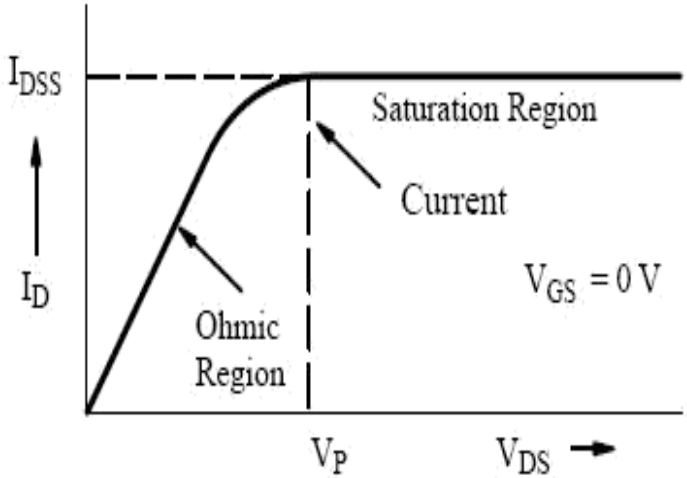

- The output characteristics of an n-channel JFET with the gate short-circuited to the source.
- The initial rise in I_D is related to the buildup of the depletion layer as V_{DS} increases.
- The curve approaches the level of the limiting current I_{DSS} when I_D begins to be pinched off.
- The physical meaning of this term leads to one definition of pinch-off voltage, V_P , which is the value of V_{DS} at which the maximum I_{DSS} flows.

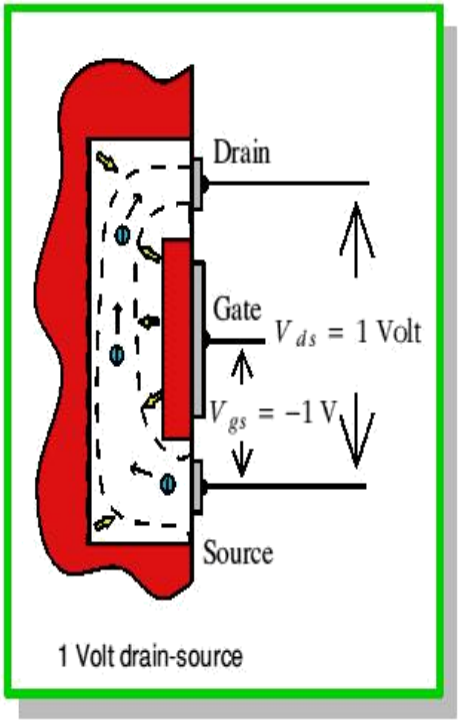

- With a steady gate-source voltage of 1 V there is always 1 V across the wall of the channel at the source end.
- A drain-source voltage of 1 V means that there will be 2 V across the wall at the drain end. (*The drain is 'up' 1V from the source potential and the gate is 1V 'down', hence the total difference is 2V.)*
- The higher voltage difference at the drain end means that the electron channel is squeezed down a bit more at this end.

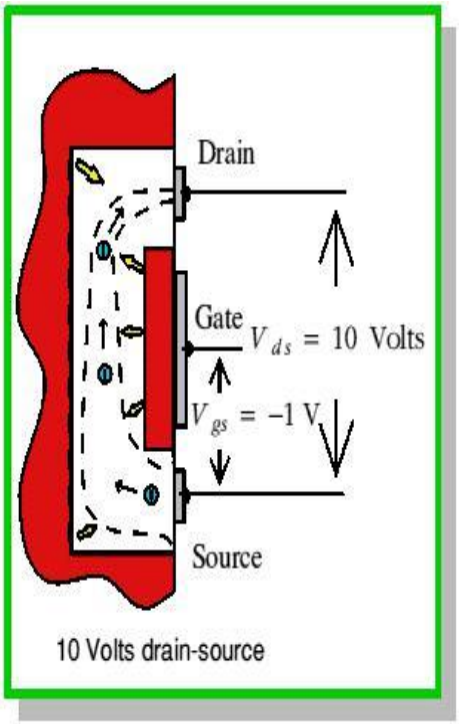

- When the drain-source voltage is increased to 10V the voltage across the channel walls at the drain end increases to 11V, but remains just 1V at the source end.
- The field across the walls near the drain end is now a lot larger than at the source end.
- As a result the channel near the drain is squeezed down quite a lot.

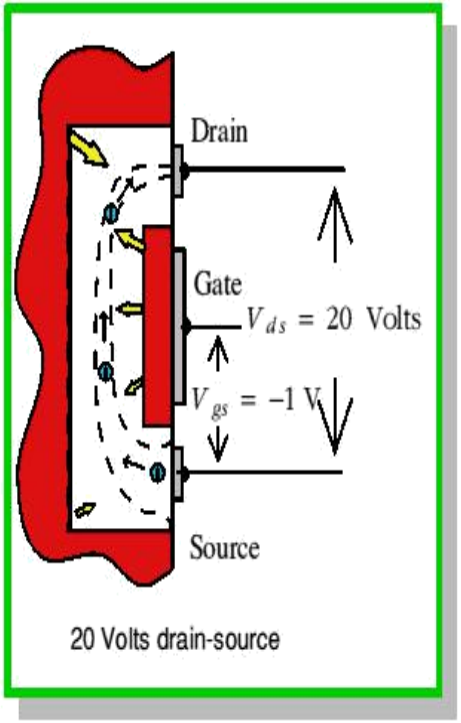

- Increasing the source-drain voltage to 20V squeezes down this end of the channel still more.
- As we increase this voltage we increase the electric field which drives electrons along the open part of the channel.
- However, also squeezes down the channel near the drain end.
- This reduction in the open channel width makes it harder for electrons to pass.
- As a result the drain-source current tends to remain constant when we increase the drain-source voltage.

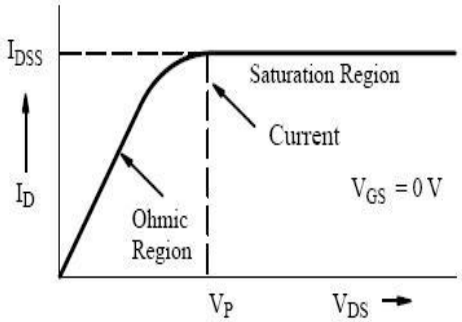

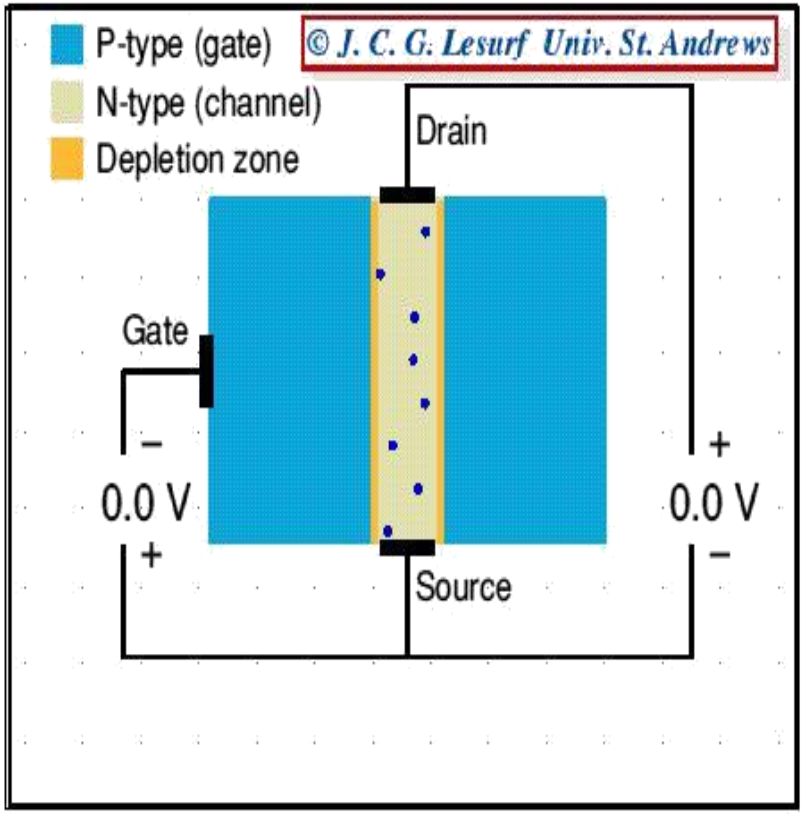
P-type (gate)
N-type (channel)
Depletion zone
© J. C. G. Lesurf Univ. St. Andrews
Drain
Gate
–
0.0 V
+
+
0.0 V
–
Source

- Increasing V_{DS} increases the widths of depletion layers, which penetrate more into channel and hence result in more channel narrowing toward the drain.
- The resistance of the n-channel, R_{AB} therefore increases with V_{DS}.
- The drain current: $I_{DS} = V_{DS}/R_{AB}$
- I_D versus V_{DS} exhibits a sub linear behavior, see figure for $V_{DS} < 5V$.
- The pinch-off voltage, V_P is the magnitude of reverse bias needed across the p^+n junction to make them just touch at the drain end.
- Since actual bias voltage across p^+n junction at drain end is V_{GD}, the pinch-off occur whenever: $V_{GD} = -V_P$.

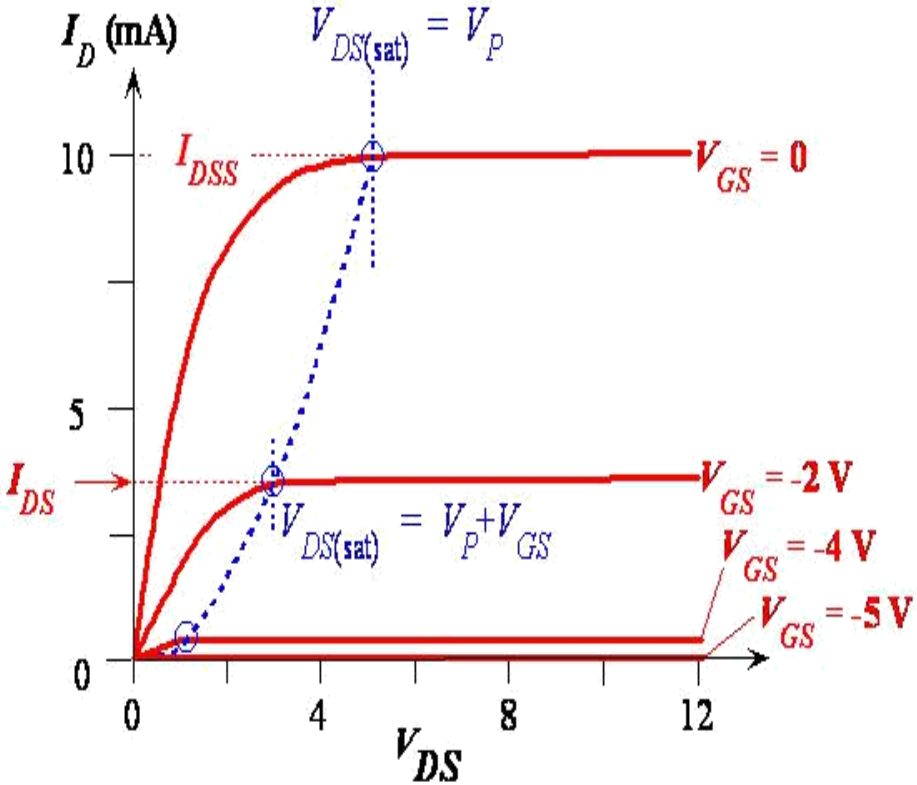

Typical I_D vs V_{DS} characteristics of a JFET for various fixed gate voltages V_{GS}.

- Beyond $V_{DS} = V_P$, there is a short pinch-off channel of length, ℓ_{po}.
- As V_{DS} increases, most of additional voltage simply drops across as this region is depleted of carriers and hence highly resistive.
- Voltage drop across channel length, L_{ch} remain as V_P.
- Beyond pinch-off then $I_D = V_P/R_{AP}$ ($V_{DS}>V_P$).

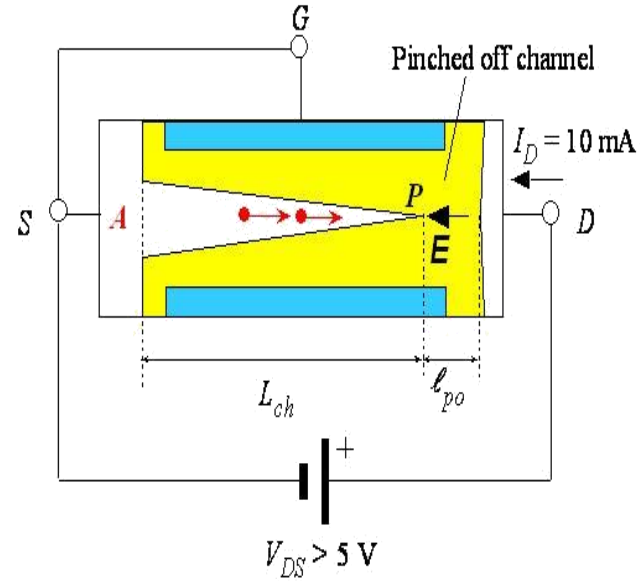

The pinched-off channel and conduction for $V_{DS} > V_P$ (=5 V).

- What happen when negative voltage, says V_{GS} = -2V, is applied to gate with respect to source (with V_{DS}=0).
- The p^+n junction are now reverse biased from the start, the channel is narrower, and channel resistance is now larger than in the V_{GS} = 0 case.

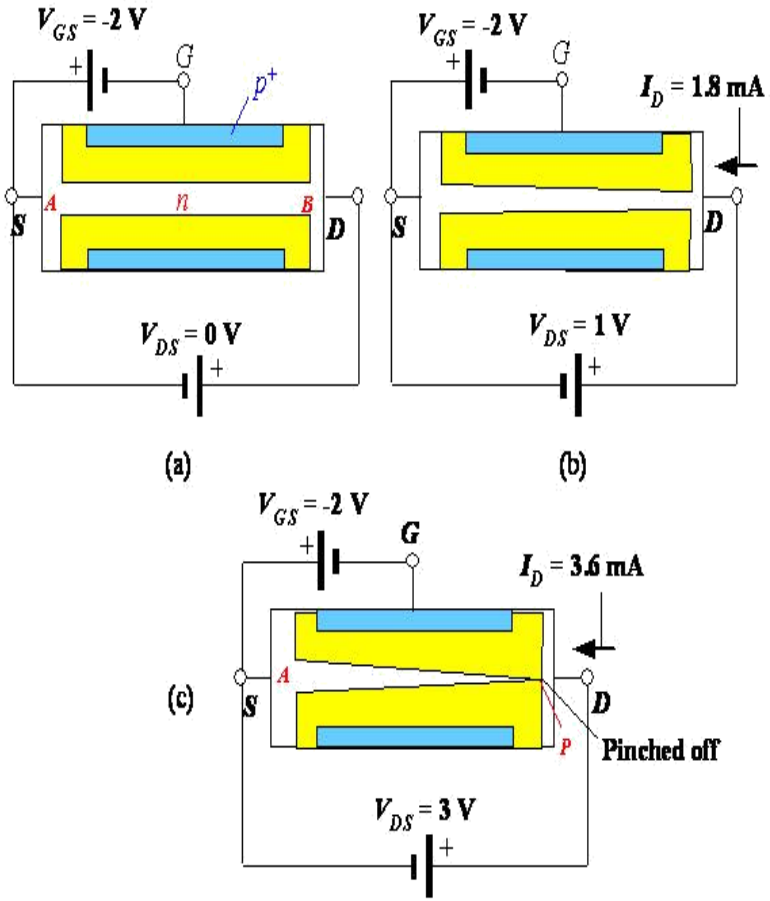

(a) The JFET with a negative V_{GS} voltage has a narrower n-channel at the start. (b) Compared to the V_{GS} = 0 case, the same V_{DS} gives less I_D as the channel is narrower. (c) The channel is pinched off at V_{DS} = 3 V sooner than the V_{GS} = 0 case where it was V_{DS} = 5 V.

- The drain current that flows when a small V_{DS} applied (Fig b) is now smaller than in V_{GS}= 0 case.
- Applied V_{DS}= 3 V to pinch-off the channel (Fig c).
- When V_{DS}= 3V, V_{GD} across p^+n junction at drain end is -5V, which is $-V_P$, so channel becomes pinch-off.
- Beyond pinch-off, I_D is nearly saturated just as in the V_{GS}=0 case.
- Pinch-off occurs at $V_{DS}= V_{DS(sat)}$, $V_{DS(sat)}= V_P+V_{GS}$, where V_{GS} is –ve voltage (reducing V_P).
- For $V_{DS}>V_{D(SAT)}$, I_D becomes nearly saturated at value as I_{DS}.

- Beyond pinch-of, with –ve V_{GS}, I_{DS} is

$$I_D \approx I_{DS} \approx \frac{V_{DS(sat)}}{R_{AP}(V_{GS})} = \frac{V_P + V_{GS}}{R_{AP}(V_{GS})}, \quad V_{DS} > V_{DS(sat)}$$

- Where $R_{AP}(V_{GS})$ is the effective resistance of the conducting n-channel from A to P, which depends on channel thickness and hence V_{GS}.
- When V_{GS}= -V_P= -5V with V_{DS}= 0, the two depletion layers touch over the entire channel length and the whole channel is closed.
- The channel said to be off.

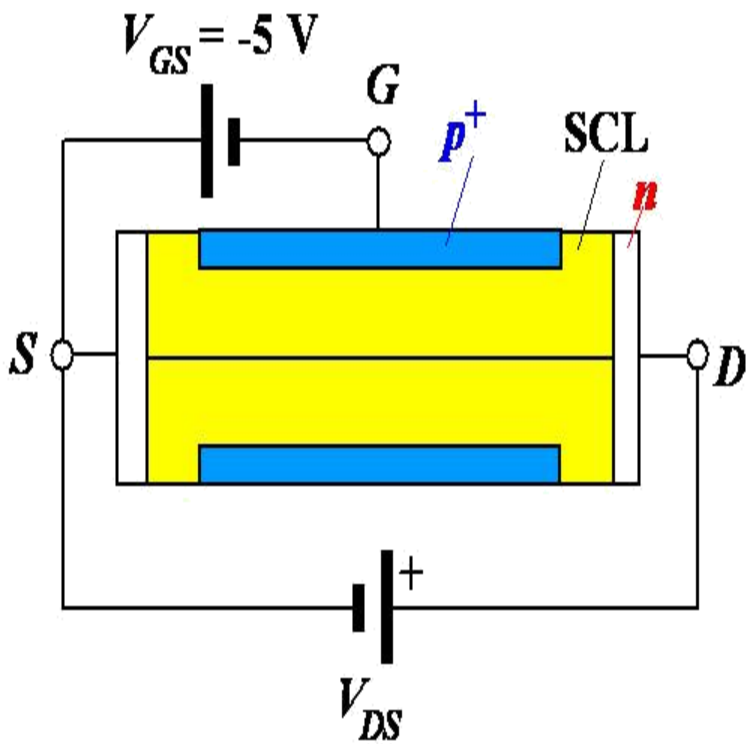

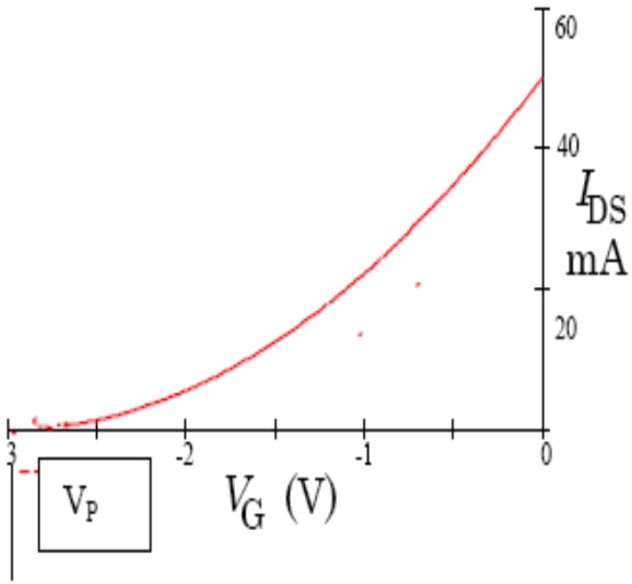

Figure 1: JFET Transfer Characteristic

When V_{GS} = -5 V the depletion layers close the whole channel from the start, at V_{DS} = 0. As V_{DS} is increased there is a very small drain current which is the small reverse leakage current due to thermal generation of carriers in the depletion layers.

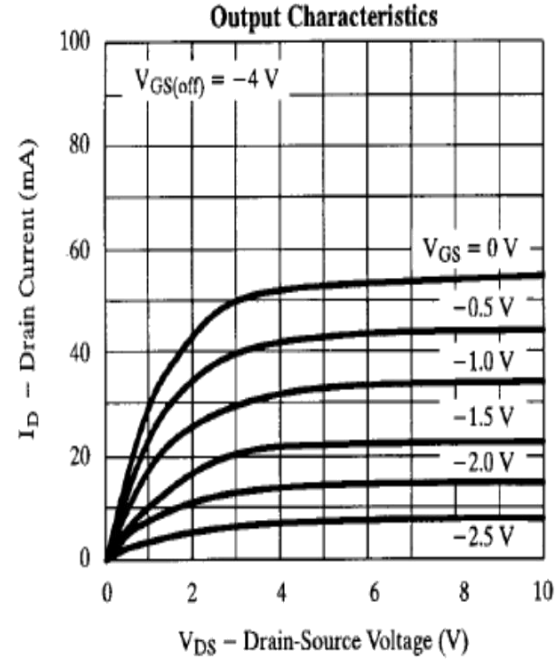

The source current also depends on the drain source voltage.

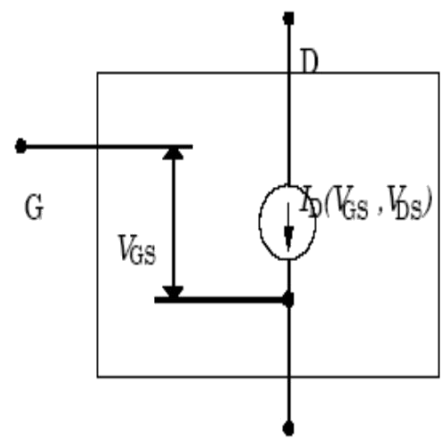

A more useful JFET model replaces the variable resistor with a variable current source whose current depends on the gate voltage V_{GS} and the drain-source voltage, V_{DS}.

The drain-source current is largest when the gate-source voltage V_{GS} is zero, typically about 50mA. As V_{GS} is made negative, the current decreases. When the gate-source voltage V_{GS} reaches a critical value called the gate-source pinch off voltage V_S, the drain current I_D is cutoff entirely; no current flows. The value of V_S depends on the particular type of JFET (and even varies substantially between JFETs of the same type), but is typically around −4V. As V_{GS} is raised towards 0V, current I_D starts to flow. A typical plot of the current vs. gate voltage is shown in Fig. 1 below. Simple models of JFET performance predict that the curve will be parabolic, but actual devices may differ substantially from this prediction.

- There is a convenient relationship between I_{DS} and V_{GS}.
- Beyond pinch-off

$$I_{DS} = I_{DSS}\left[1-\left(\frac{V_{GS}}{V_{GS(off)}}\right)\right]^2$$

- Where I_{DSS} is drain current when $V_{GS} = 0$ and $V_{GS(off)}$ is defined as $-V_P$, that is gate -source voltage that just pinches off the channel.
- The pinch off voltage V_P here is a +ve quantity because it was introduced through $V_{DS(sat)}$.
- $V_{GS(off)}$ however is negative, $-V_P$.

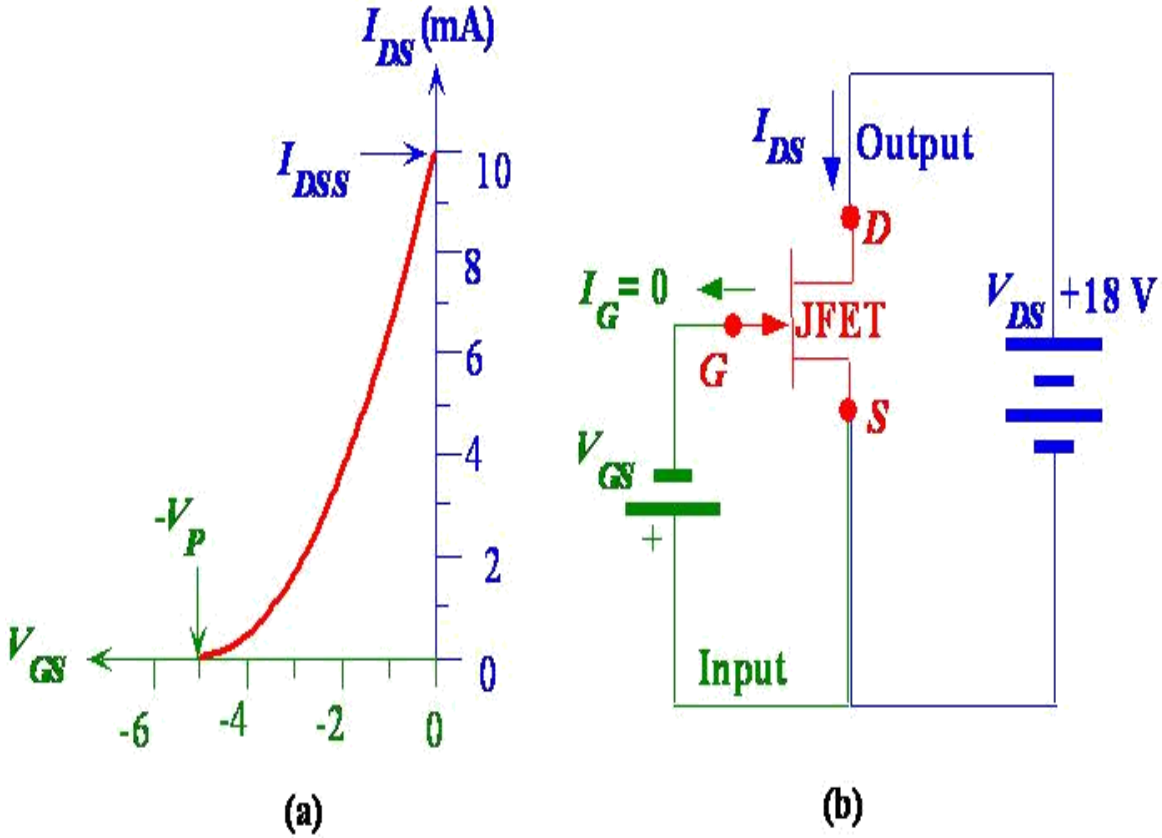

(a) Typical I_{DS} vs V_{GS} characteristics of a JFET (b).
The *DC* circuit in which V_{GS} in the gate-source circuit (input) controls the drain current I_{DS} in the drain-source (output) circuit in which V_{DS} is kept constant and large ($V_{DS} > V_P$).

I-V characteristics

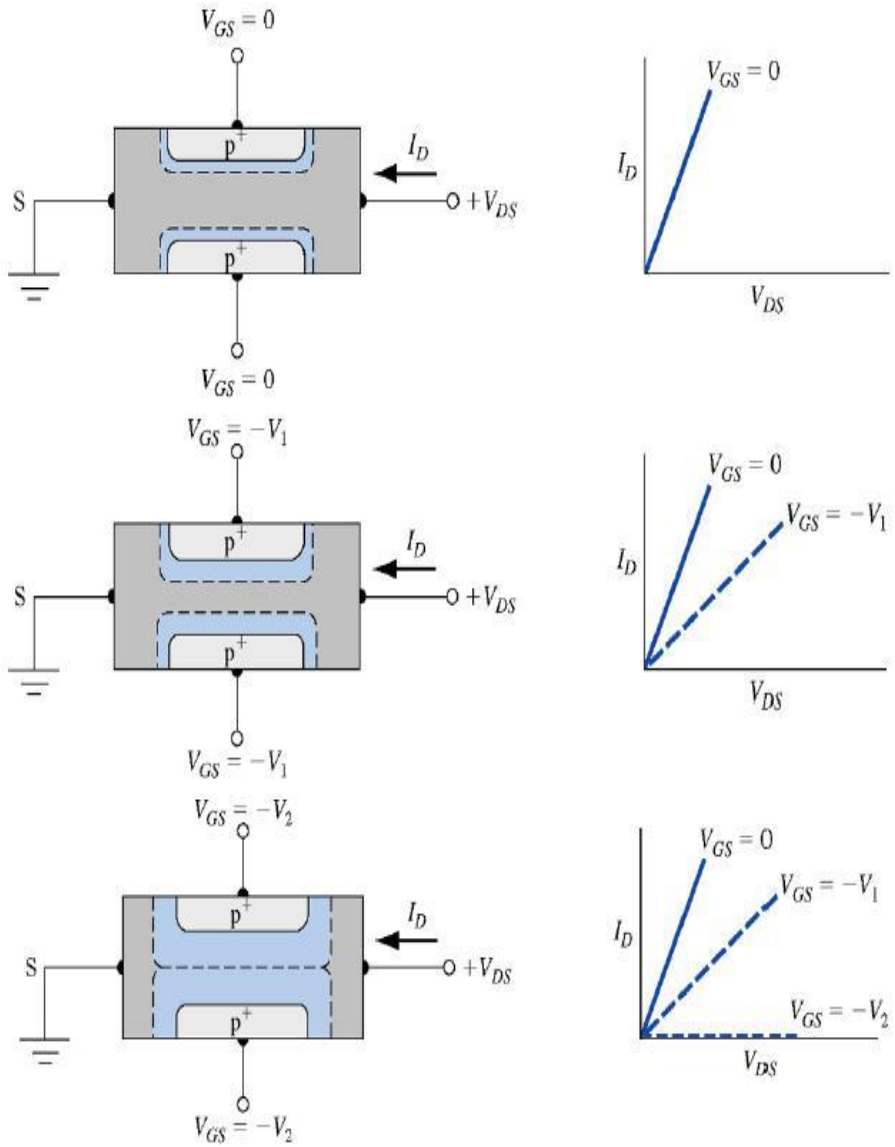

V_G controls the channel width → V_G control I_d

I-V characteristics

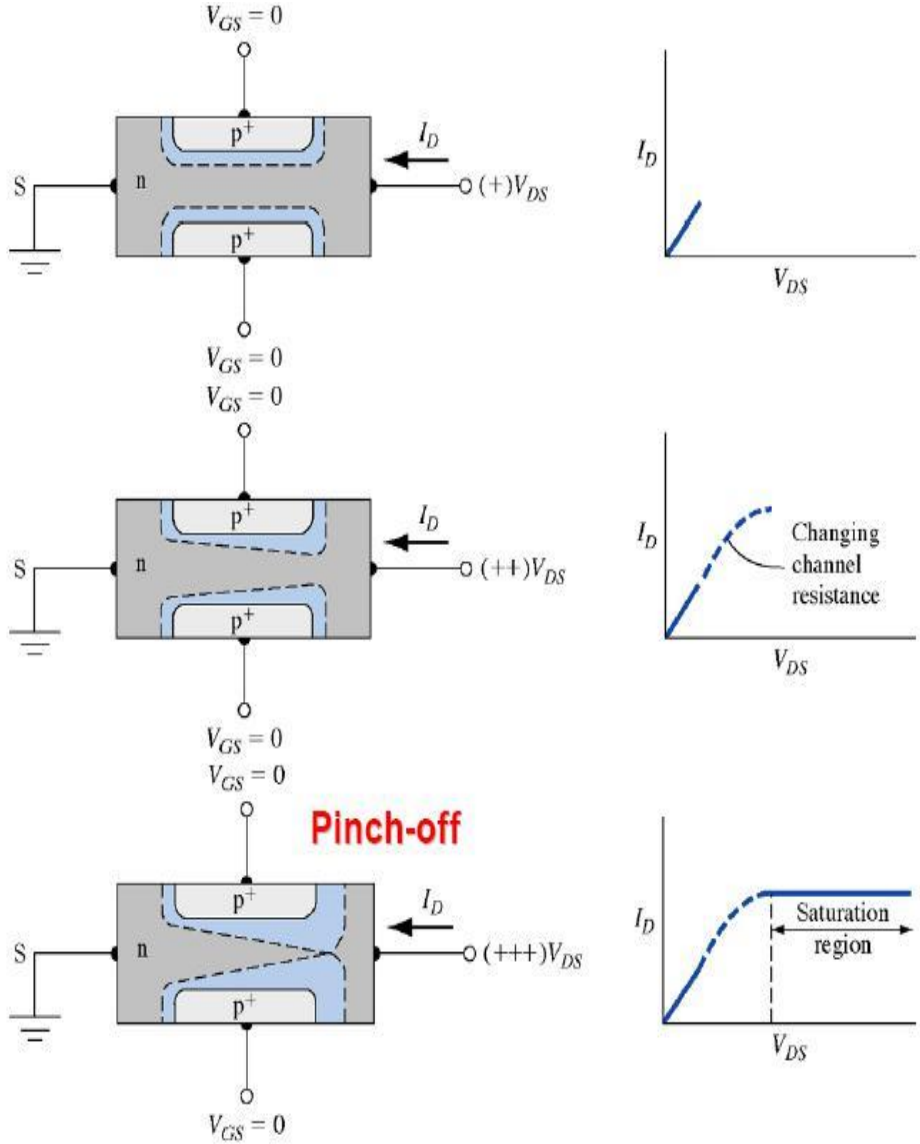

After pinch-off: $I_D \neq f(V_D)$; $I_D = f(V_G)$ - current source

JFET: I-V characteristics

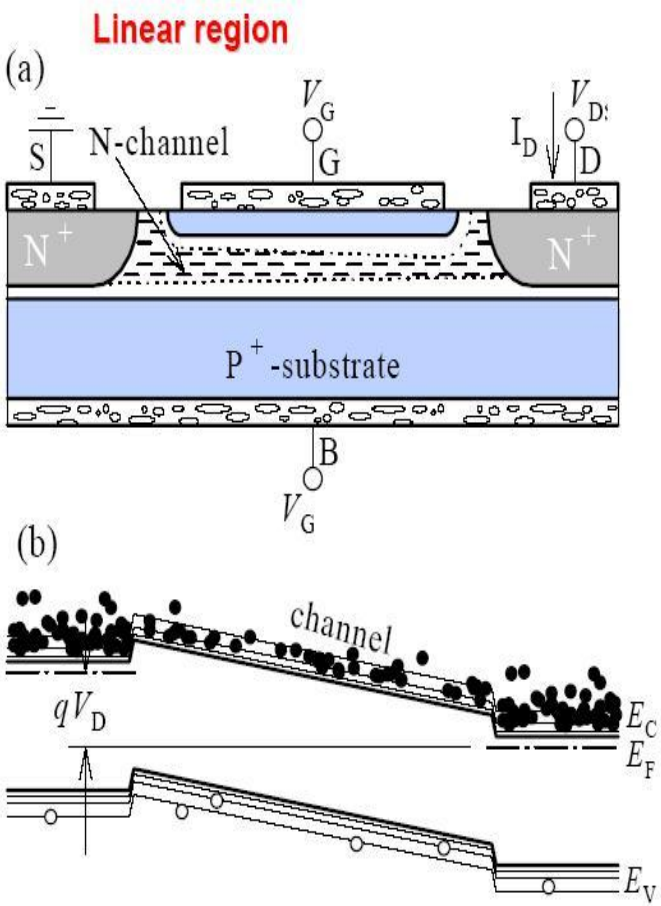

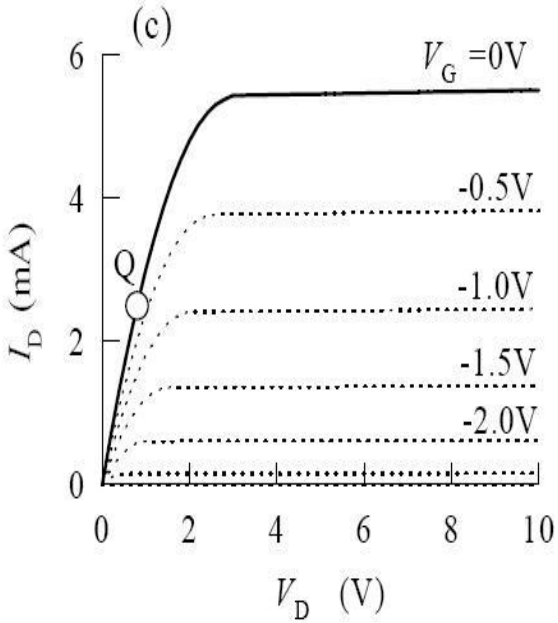

The transconductance curve

- The process for plotting transconductance curve for a given JFET:
- Plot a point that corresponds to value of $V_{GS(off)}$.
- Plot that corresponds to value of I_{DSS}.
- Select 3 or more values of V_{GS} between 0 V and $V_{GS(off)}$. For value of V_{GS}, determine the corresponding value of I_D from

$$I_D = I_{DSS}\left(1 - \frac{V_{GS}}{V_{GS(off)}}\right)^2$$

- Plot the point from (3) and connect all the plotted point with a smooth curve.

Example: Plot the transconductance curve for a JFET with $V_{GS(off)} = -6$ V and $I_{DSS} = 3$mA.

At $V_{GS(off)} = -6$ V , $I_D = 0$.

At $I_{DSS} = 3$ mA , $V_{GS} = 0$.

At $V_{GS} = -1$ V , $I_D = 2.08$ mA.

At $V_{GS} = -3$ V , $I_D = 0.75$ mA.

At $V_{GS} = -5$ V , $I_D = 0.083$ mA.

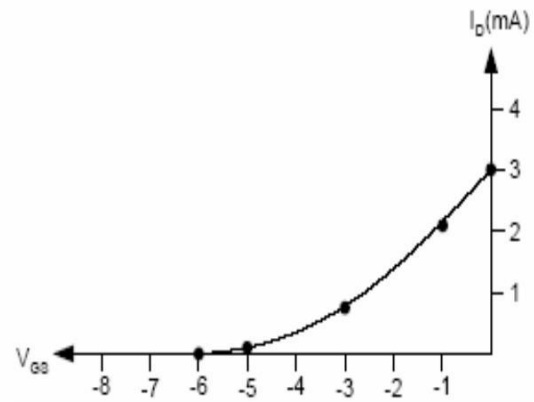

- The relationship between V_{GS}, V_{DS} and I_{DSS} is as shown below.

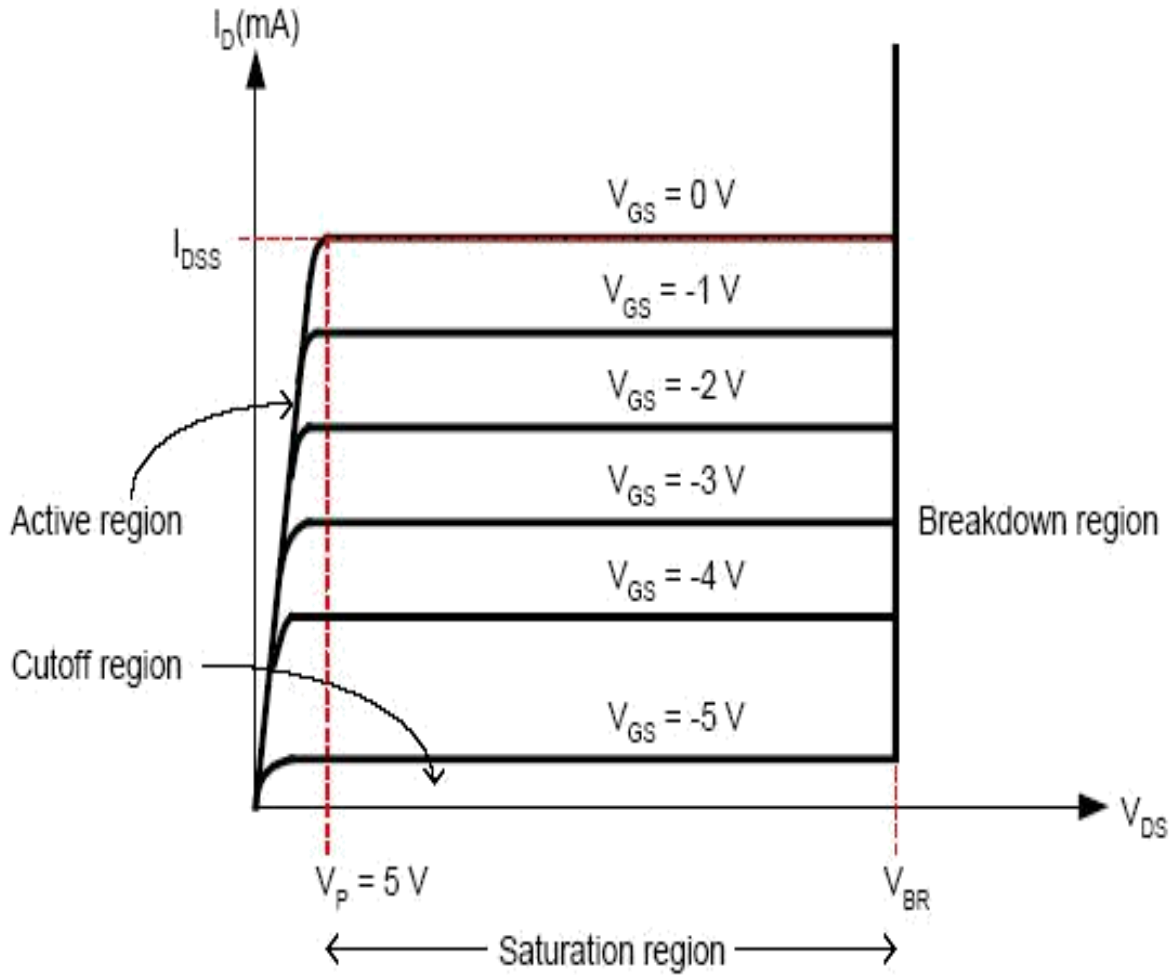

JFET drain curves

MOSFETs and Their Characteristics

- The **metal-oxide semiconductor** field effect transistor has a gate, source, and drain just like the JFET.
- The drain current in a MOSFET is controlled by the gate-source voltage V_{GS}.
- There are two basic types of MOSFETS: the enhancement-type and the depletion-type.
- The enhancement-type MOSFET is usually referred to as an E-MOSFET, and the depletion-type, a D-MOSFET.
- The MOSFET is also referred to as an IGFET because the gate is insulated from the channel.

MOSFETs and Their Characteristics

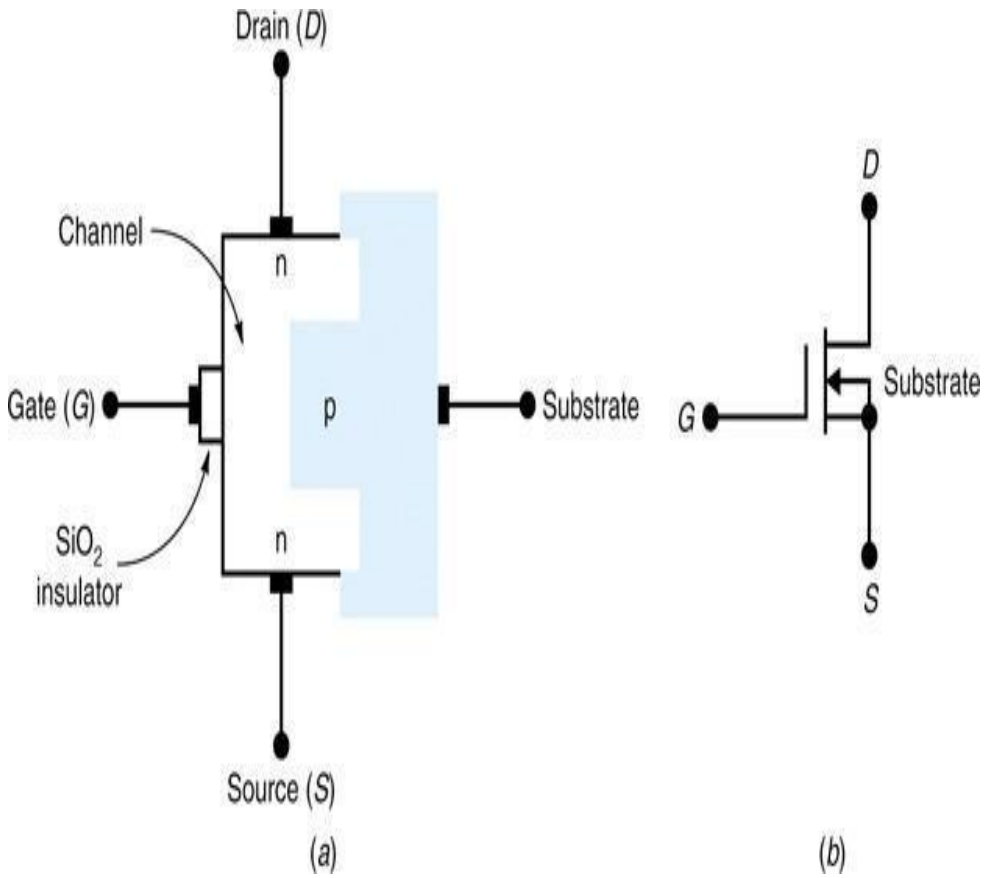

MOSFETs and Their Characteristics

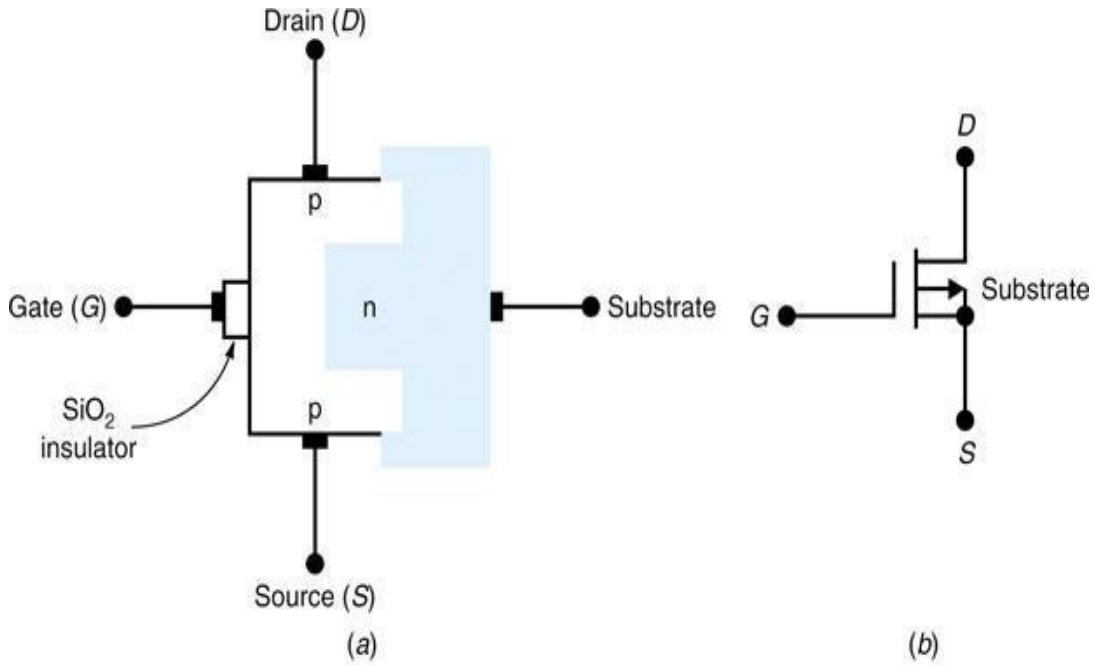

MOSFETs and Their Characteristics

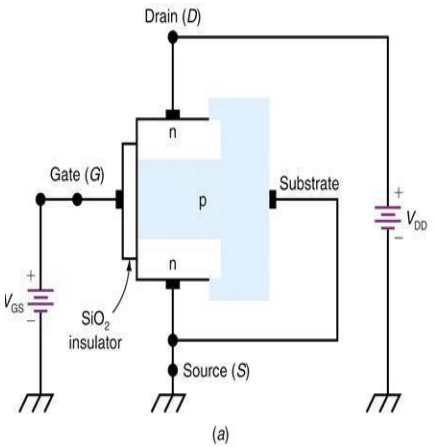

Fig. 30-20 (a) shows the construction of an n-channel, enhancement-type MOSFET. The p-type substrate makes contact with the SiO2 insulator. Because of this, there is no channel for conduction between the drain and source terminals.

Unijunction Transistor (UJT)

- Simple two layer transistor
- Operates using the principle of avalanche breakdown producing a saw tooth output
- Used to trigger an SCR or TRIAC
- Also used within pulse circuitry
- Output from photocells, thermistors, and other transducers can be used to trigger

Unijunction Transistor (UJT)

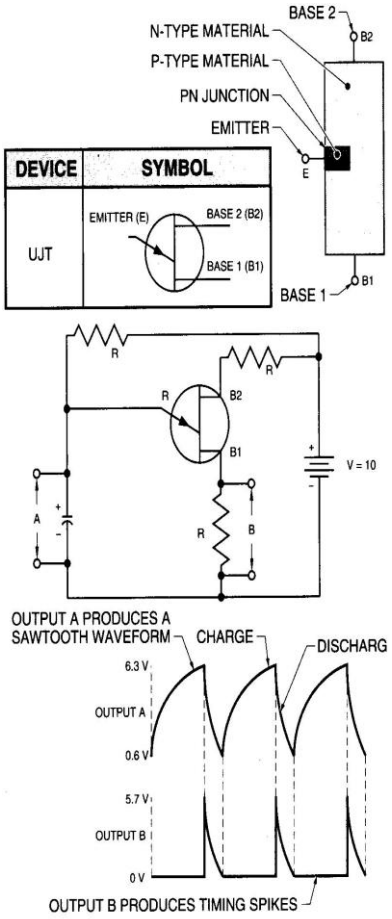

UJT APPLICATION

Silicon Controlled Rectifier (SCR)

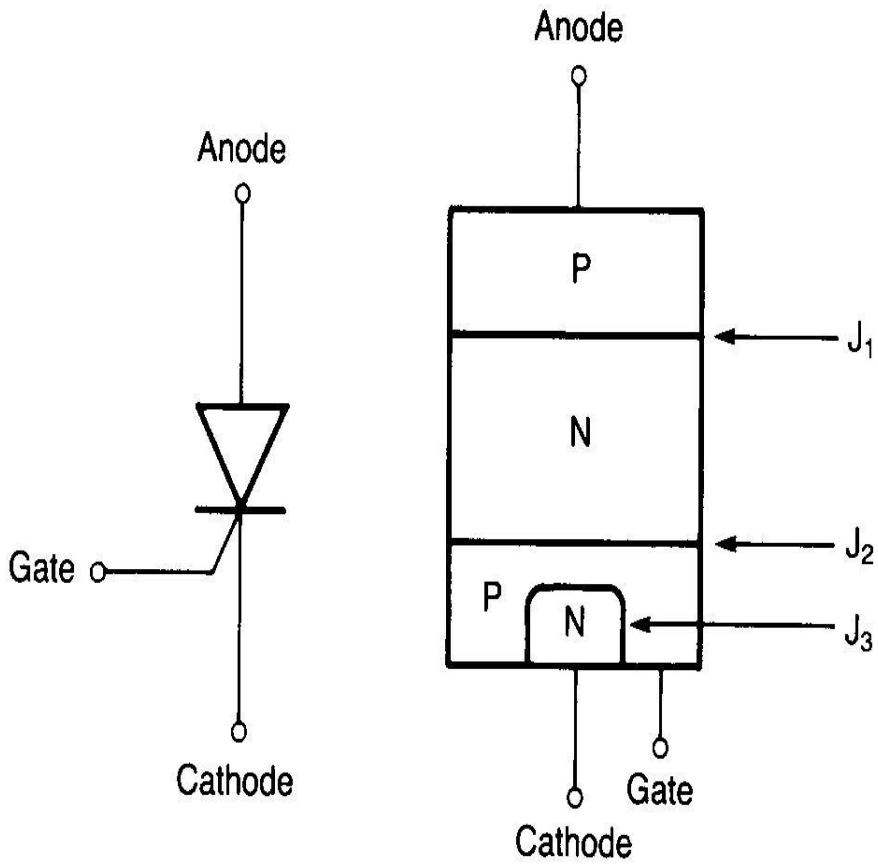

SCR - Continued

Three terminals

- **anode - P-layer**
- **cathode - N-layer (opposite end)**
- **gate - P-layer near the cathode**

Three junctions - four layers

Connect power such that the anode is positive with respect to the cathode - no current will flow

NOTE: Blocked by the reverse bias of junction 2

SCR - Continued

- Positive potential applied to the gate
  - Current will flow - TURNED-ON
  - Once turned on, gate potential can be removed and the SCR still conducts

CALLED LATCHING

- Holding current maintains latch

Silicon Controlled Rectifier

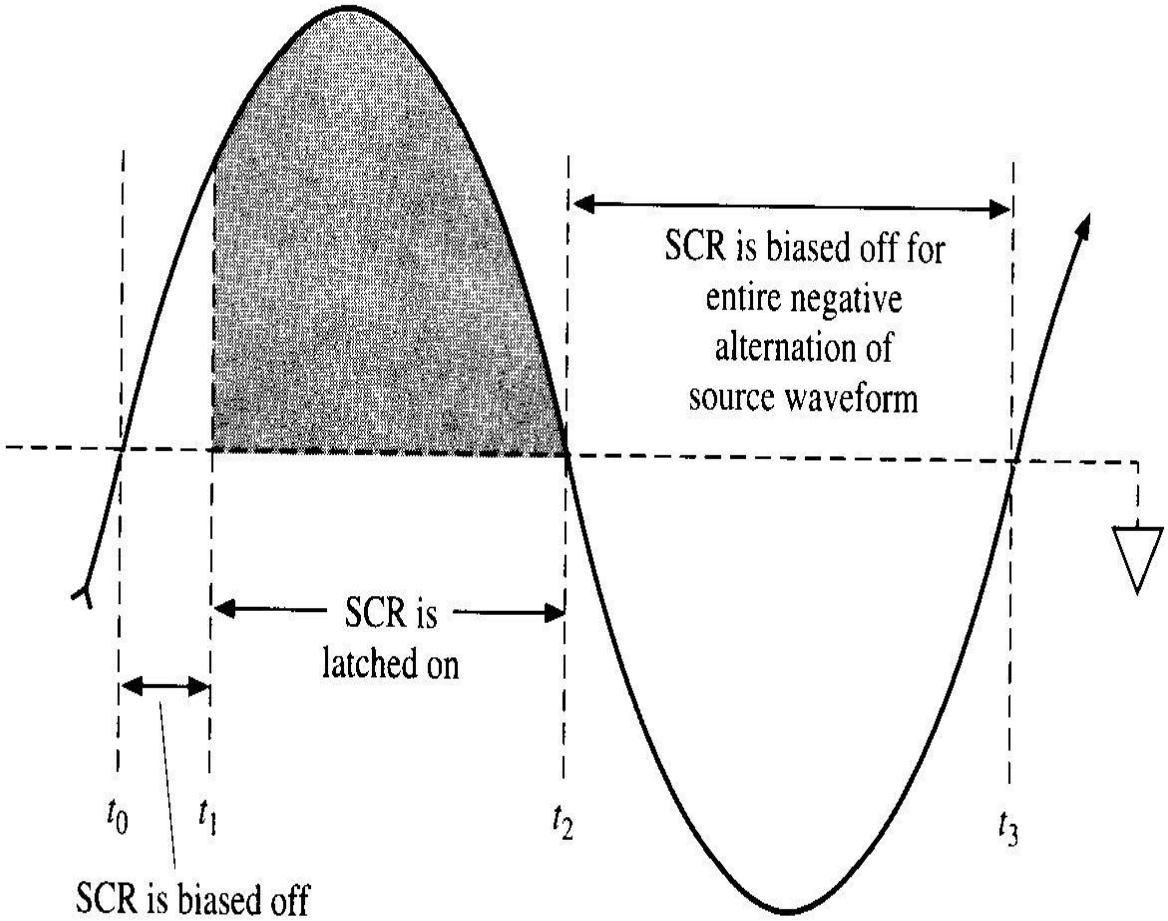