# THERMAL ENGINEERING LAB

## LAB MANUAL

| | |
|---|---|
| Subject Code: | A 50383 |
| Regulations: | R13 – JNTUH |
| Class: | III Year I Semester (MECH.) |

Mr.S.V.DURGA PRASAD
Asst.Professor(Mech)

Mrs.N.SANTHI SREE
Asst. Professor (Mech.)

IARE

Department of Mechanical Engineering

INSTITUTE OF AERONAUTICAL ENGINEERING

Dundigal – 500 043, Hyderabad

# INSTITUTE OF AERONAUTICAL ENGINEERING

**Dundigal, Hyderabad - 500 043**

## MECHANICAL ENGINEERING

| Program Outcomes | |
|---|---|
| PO1 | Capability to apply the knowledge of mathematics, science and engineering in the field of mechanical engineering. |
| PO2 | An ability to analyze complex engineering problems to arrive at relevant conclusion using knowledge of mathematics, science and engineering. |
| PO3 | Competence to design a system, component or process to meet societal needs within realistic constraints. |
| PO4 | To design and conduct research oriented experiments as well as to analyze and implement data using research methodologies. |
| PO5 | An ability to formulate solve complex engineering problem using modern engineering and information Technology tools. |
| PO6 | To utilize the engineering practices, techniques, skills to meet needs of the health, safety, legal, cultural and societal issues. |
| PO7 | To understand impact of engineering solutions in the societal context and demonstrate the knowledge for sustainable development. |
| PO8 | An understanding and implementation of professional and ethical responsibilities. |
| PO9 | To function as an effective individual and as a member or leader in multi disciplinary environment and adopt in diverse teams. |
| PO10 | An ability to assimilate, comprehend, communicate, give & receive instructions to present effectively with engineering community and society. |
| PO11 | An ability to provide leadership in managing complex engineering projects at multidisciplinary environment and to become a Technocrat. |
| PO12 | Recognition of the need and an ability to engage in lifelong learning to keep abreast with technological changes. |
| **Program Specific Outcomes** | |
| PSO1 | To produce engineering professional capable of synthesizing and analyzing mechanical systems including allied engineering streams. |
| PSO2 | An ability to adopt and integrate current technologies in the design and manufacturing domain to enhance the employability. |
| PSO3 | To build the nation, by imparting technological inputs and managerial skills to become technocrats. |

IARE

# THERMAL ENGINEERING LAB SYLLABUS


| Exp. No. | Experiment | Page | |
|---|---|---|---|
| 1 | VALVE TIMING DIAGRAM | 6 | |
| 2 | PORT TIMING DIAGRAM | 10 | |
| 3 | IC ENGINE PERFORMANCE TEST FOR 4 STROKE S I ENGINE | 14 | |
| 4 | IC ENGINEPERFORMANCE TEST FOR 2 STROKE S I ENGINE | 20 | |
| 5 | IC ENGINE MORSE REATRDATION MOTORING TESTS | 25 | |
| 6 | I C ENGINE HEAT BALANCE –S I ENGINE | 32 | |
| 7 | I C ENGINE ECONOMICAL SPEED TESTONS I ENGINE | 38 | |
| 8 | HEAT BALANCE TEST ON DIESEL ENGINE | 44 | |
| 9 | HEAT BALANCE TEST ON DIESEL ENGINE | 51 | |
| 10 | PERFORMANCE TEST ON VARIABLE COMPRESSION RATIO ENGINE | 56 | |
| 11 | VOLUMETRIC EFFICIENCY OF A RECIPROCATING AIR COMPRESSOR | 63 | |
| 12 | ASSEMBLYING AND DIS ASSEMBLYING IC ENGINE | 69 | |
| 13 | STUDY OF BOILERS | 74 | |
| **Content Beyond Syllabi** | | | |
| 1 | STUDY OF TURBO JET | | |
| 2 | PERFORMANCE OF CENTRIFUGAL AND AXIAL FLOW COMPRESSORS | | |


IARE

# ATTAINMENT OF PROGRAM OUTCOMES & PROGRAM SPECIFIC OUTCOMES

| Exp. No. | Experiment | Program Outcomes Attained | Program Specific Outcomes Attained |
|---|---|---|---|
| 1 | VALVE TIMING DIAGRAM | PO1, PO2, PO3, PO5 | PSO1, PSO2 |
| 2 | PORT TIMING DIAGRAM | PO1, PO2, PO3, PO5 | PSO1, PSO2 |
| 3 | IC ENGINE PERFORMANCE TEST FOR 4 STROKE S I ENGINE | PO1, PO2, PO3, PO5 | PSO1, PSO2 |
| 4 | IC ENGINEPERFORMANCE TEST FOR 2 STROKE S I ENGINE | PO1, PO2, PO3, PO5 | PSO1, PSO2 |
| 5 | IC ENGINE MORSE REATRDATION MOTORING TESTS | PO1, PO2, PO3, PO5 | PSO1, PSO2 |
| 6 | I C ENGINE HEAT BALANCE –S I ENGINE | PO1, PO2, PO3, PO5 | PSO1, PSO2 |
| 7 | I C ENGINE ECONOMICAL SPEED TESTONS I ENGINE | PO1, PO2, PO3, PO5 | PSO1, PSO2 |
| 8 | HEAT BALANCE TEST ON DIESEL ENGINE | PO1, PO2, PO3, PO5 | PSO1, PSO2 |
| 9 | HEAT BALANCE TEST ON DIESEL ENGINE | PO1, PO2, PO3, PO5 | PSO1, PSO2 |
| 10 | PERFORMANCE TEST ON VARIABLE COMPRESSION RATIO ENGINE | PO1, PO2, PO3, PO5 | PSO1, PSO2 |
| 11 | VOLUMETRIC EFFICIENCY OF A RECIPROCATING AIR COMPRESSOR | PO1, PO2, PO3, PO5 | PSO1, PSO2 |
| 12 | ASSEMBLYING AND DIS ASSEMBLYING IC ENGINE | PO1, PO2, PO3, PO5 | PSO1, PSO2 |
| 13 | STUDY OF BOILERS | PO1, PO2, PO3, PO5 | PSO1, PSO2 |
| **Content Beyond Syllabi** | | | |
| 1 | STUDY OF TURBO JET | PO1, PO2, PO3, PO5 | PSO1, PSO2 |
| 2 | PERFORMANCE OF CENTRIFUGAL AND AXIAL FLOW COMPRESSORS | | |

IARE

# THERMAL ENGINEERING LAB

## OBJECTIVE:

In this laboratory, students will have the opportunity to study the working principle of IC engines (both SI and CI engines), performance and characteristics in terms of heat balancing, economical speed variations, air fuel ratio influence on the engine to reinforce classroom theory by having the student perform required tests, analyze subsequent data, and present the results in a professionally prepared report.

The machines and equipment used to determine experimental data include cut models of 4stroke diesel engine, 2stroke petrol engine, 4stroke and two stroke petrol engines with required specifications, Multi cylinder SI engine, Single cylinder Diesel engine for performance and speed test which is suitable to tests on variable compression ratios.

## OUTCOMES:

Upon the completion of Mechanicsl of Solids practical course, the student will be able to:

1. **Determine** the valve timing diagram of SI engine & CI engine.
2. **Analyze** the influence of variations in TDC and BDC operations
3. **Calculate** the IP,BP, brake thermal efficiency.
4. **Calculate & Compare** the performance characteristics.
5. **Experiment** on IC engine load variations with Air fuel ratio.
6. **Apply** the concept of Morse test on SI engine.(multi cylinder).
7. **Analyse** the efficiency of reciprocating air compressor
8. **Determine** the principle of various parameters in boilers.

IARE

# EXPERIMENT NO: 1

# VALVE TIMING DIAGRAM

IARE

**AIM:**
The experiment is conducted to

- Determine the actual valve timing for a 4-stroke diesel engine and hence draw the diagram.

**DATA:***ENGINE- 4stroke, single cylinder, constant speed, and watercooled vertical diesel engine, 5BHP, and 1500rpm.*

**THEORY:**

In a four stroke engine opening and closing of valves and fuel injection do not take place exactly at the end of dead center positions. The valves open slightly earlier and close after that respective dead center position. The injection (ignition) also occurs prior to the full compression and the piston reaches the dead Centre position. All the valves operated at some degree on either side in terms of crank angles from dead center position.

**INLET VALVE:**

During the suction stroke the inlet valve must be open to admit charge into the cylinder, the inlet valve opens slightly before the piston starts downward on the suction stroke.

The reason that the inlet valve is open before the start of suction stroke is that the valve is necessary to permit this valve to be open and close slowly to provide quite operations under high speed condition.

**INLET VALVE OPENS (IVO):**

It is done at 10to $25^0$in advance of TDC position.

**INLET VALVE CLOSES (IVC):**

It is done at 25 to $50^0$after BDC position.

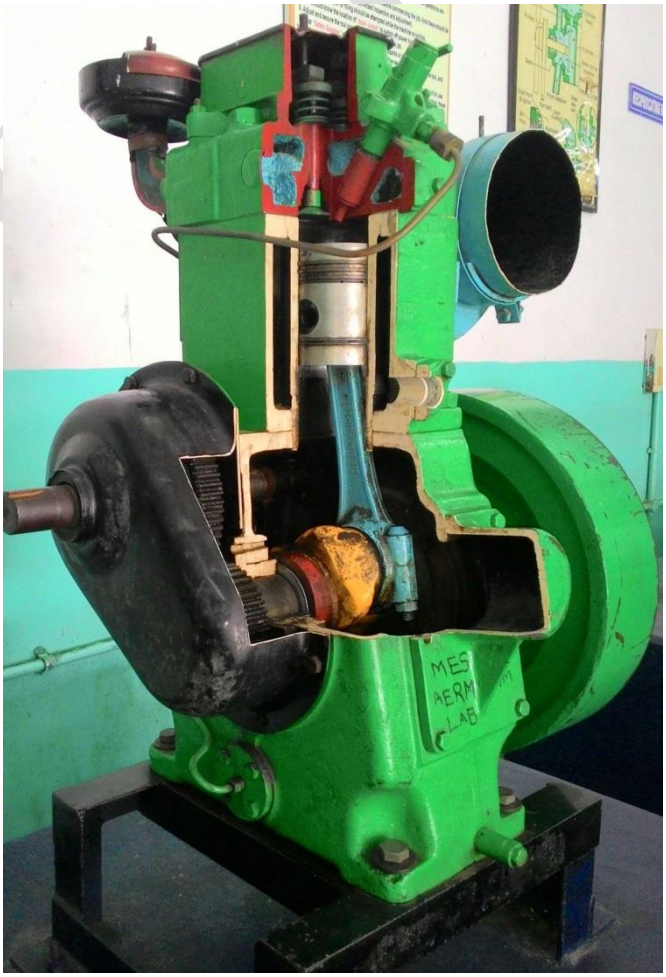

**EXHAUST VALVE:**

As the piston is forced out on the outstroke by the expanding gases, it has been found necessary to open the exhaust valve before the piston reaches the end of the stroke. By opening the exhaust valve before the piston reaches the end of its own power stroke, the gases have an outlet for expansion and begin to rush out of their own accord. This removes the greater part of the burnt gases reducing the amount of work to be done by the piston on its return stroke.

**EXHAUST VALVE OPENS (EVO):**
It is done at 30 to $50^0$ in advance of BDC position.
**EXHAUST VALVE CLOSES (EVC):**
It is done at 10 to $15^0$ after the TDC position.

**PROCEDURE:**

1. Keep the decompression lever in vertical position.
2. Bring the TDC mark to the pointer level closed.
3. Rotate the flywheel till the inlet valves moves down i.e., opened.
4. Draw a line on the flywheel in front of the pointer and take the reading.
5. Continue to rotate the flywheel till the inlet valve goes down and comes to horizontal position and take reading.
6. Continue to rotate the flywheel till the outlet valve opens, take the reading.
7. Continue to rotate the flywheel till the exhaust valve gets closed and take the reading.

**4 Stroke Diesel Engine**

## OBSERVATIONS:

| Sl. No. | Valve Position | Arc Length, S | | Angle 'θ'indegrees |
|---|---|---|---|---|
| | | cm | Mm | |
| 1 | TDC – Inlet Valveopen | | | |
| 2 | BDC – Inlet ValveClose | | | |
| 3 | TDC – ExhaustValve Open | | | |
| 4 | BDC – ExhaustValve Close | | | |

## CALCULATIONS:

1. Diameter of the flywheel, D
2. $$D = \frac{\text{Circumference of the flywheel}}{\pi}$$
2. Angle 'θ' in degrees,

$$\theta = \frac{S \times 360}{D \times \pi}$$

Where,

S = Arc length, mm

## RESULT:

Valve Timing diagram is drawn

**PRE LAB QUESTIONS**

1. Differentiate valve and port?
2. Define valve timing?.
3. Explain the importance of valve timing?
4. Define mechanism of valve operation?
5. Define the cam mechanism in IC engine?
6. Define crank mechanism?

**1.17 POST LAB QUESTIONS**

1. What are the position of inlet vale opening and closing?
2. What are the exhaust valve opening and closing positions?
3. Indicate the ignition period in the diagram?

IARE

# EXPERIMENT NO: 2

# PORT TIMING DIAGRAM

IARE

**AIM:**

The experiment is conducted to

- Determine the actual PORT timing for a 2-stroke Petrol engine and hence draw the diagram.

***DATA:****Engine: 2stroke single cylinder, constant speed, water cooled, vertical diesel engine, 5 BHP, 1500rpm.*

**THEORY:** Here in this type of engine ports which take charges and remove exhaust are in the cylinder itself. By virtue of piston when the piston moves inside the cylinder it closes and opens ports. Here in this type of engine (two strokes) one revolution of crank shaft complete one cycle.

**INLET PORT:**

1. It is uncovered 45 to $50^0$in advance of TDC.
2. It is covered 40 to $45^0$after BDC.

**EXHAUST PORT:**

1. It is uncovered 40 to $45^0$in advance of BDC.
2. It is covered 40 to $55^0$after the TDC.

**TRANSFER PORT:**

1. It is uncovered 35 to $45^0$ in advance of BDC.
2. It is covered 35 to $45^0$after the BDC.
3.

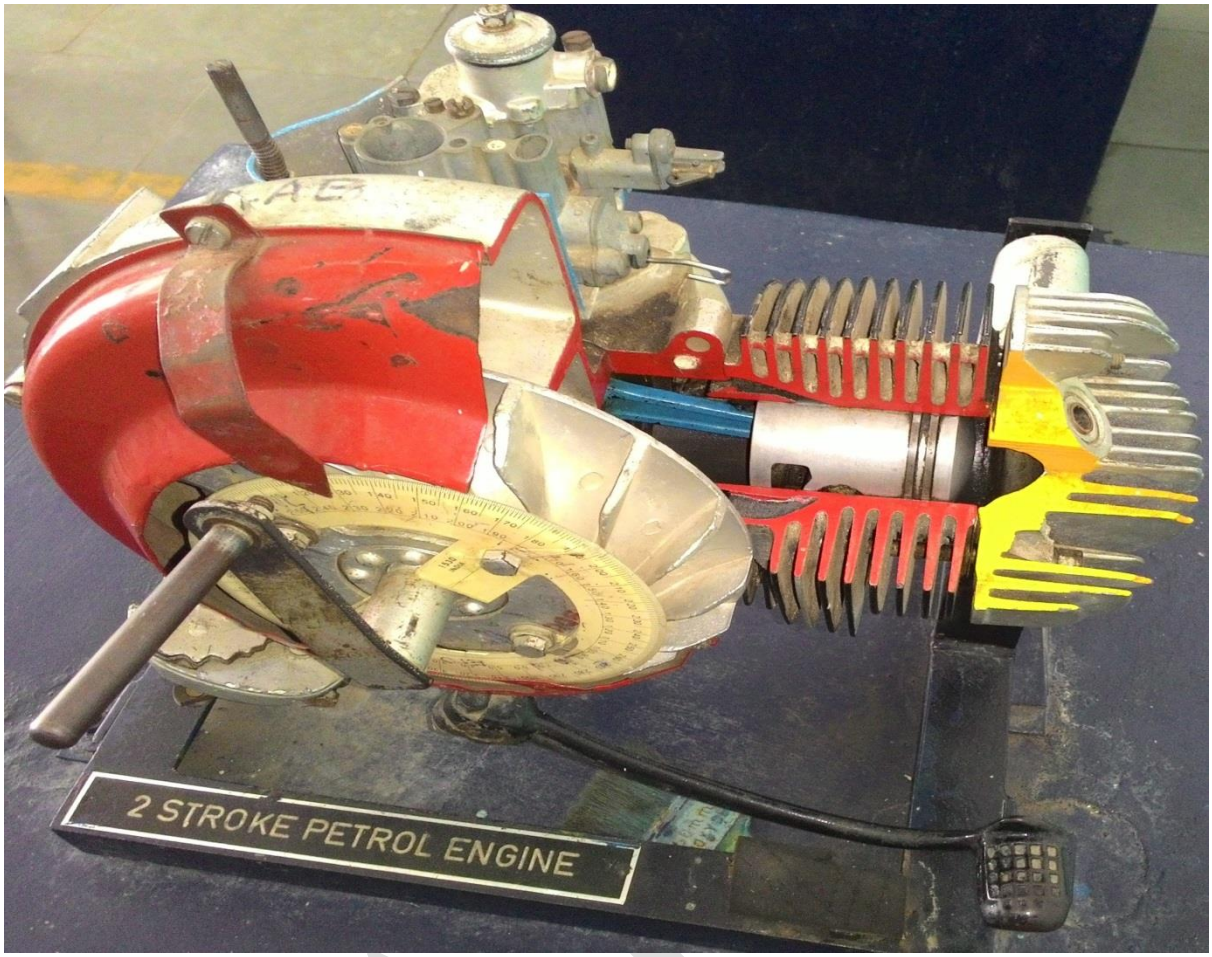

**PROCEDURE:**

1. Identify the ports.
2. Find out the direction of rotation of the crank shaft.
3. Mark the TDC and BDC positions on the flywheel.
4. Mark the openings and closings of the inlet exhaust and transverse ports.
5. Using a rope or thread and scale, find out the circumference of the flywheel.
6. Find out the arc lengths of the events IPO, IPC, EPO, EPC, TPO and TPC.
7. Let the arc length be Xcm.
   Then angle $q= 360\times X/2\pi R$
   Where R is the radius of the flywheel.
8. Draw the flywheel diagram with the help of four angles calculated from lengths.

**Port Timing Diagram**

## OBSERVATIONS:

| Sl. No | Event | Position of the crank | Arc distance from nearest dead center(cm) | Angle degree |
|---|---|---|---|---|
| 1 | IPO | BTDC | | |
| 2 | IPC | ATDC | | |
| 3 | TPO | BBDC | | |
| 4 | TPC | ABDC | | |
| 5 | EPO | BBDC | | |
| 6 | EPC | ABDC | | |

Circumference of the fly wheel= 53cm

## RESULT:

| Sl.no | Event | Position of the crank | Arc distance from nearest dead center (cm) | Angle degree |
|---|---|---|---|---|
| 1 | IPO | BTDC | | |
| 2 | IPC | ATDC | | |
| 3 | TPO | BBDC | | |
| 4 | TPC | ABDC | | |
| 5 | EPO | BBDC | | |
| 6 | EPC | ABDC | | |

**PRE LAB QUESTIONS**

1.Differentiate valve and port?
2.Define port timing?.
3.Explain the importance of port timing?
4.Define mechanism of port operation?
5.Define the air fuel mixing process in IC engine?
6.Define crank mechanism?

**1.17 POST LAB QUESTIONS**

1 .What are the position of inlet port opening and closing?
2.What are the transfer port opening and closing positions?
3Indicate the exhaust port opening and closing position?

IARE

# EXPERIMENT NO: 3

# PERFORMANCE TEST FOR 4 STROKE S I ENGINE

IARE

## INTRODUCTION:

The Test Rig is multicylinder petrol engine coupled to a hydraulic brake and complete with all measurement systems, auto electrical panel , self-starter assembly, Morse test setup,battery etc., Engine is with 4 cylinder water cooled radiator is provided. Engine cooling is done by through continuous flowing water.

*SPECIFICATIONS:*

1 Engine coupled to hydraulic brake
2.Clutch arrangement
3.Morse test setup
4.Stand,Panel with all measurements
5.Air tank, fuel tank
6.Auto electrical with battery

## DESCRIPTION OF THE APPARATUS:

Engine: Either PREMIERE / AMBASSODAR four cylinder four stroke water cooled automotive (reclaim) spark ignited with all accessories.

Make: PREMIERE

Speed: max 5000rpm

Power: 23 HP at max speed

No of cylinders: FOUR

Firing order: 1-3-4-2

Cylinder bore: 73mm

Stroke length: 70mm

Spark plug gap: 0.64mm

Other components include battery, starter motor, alternator/DC dynamo,ignition switch, solenoid, cables, accelerator assembly, radiator, valves etc.

## HYDRAULIC BRAKE:

It is a reaction type hydraulic dynamometer; a stator body can swing in its axis, depending upon the torque on the shaft. The shaft is extended at both ends and supported between two bearings. Rotor is coupled at one end to the engine shaft. Water is allowed inside through stator and flows inside pockets of rotor and comes out of rotor. Any closure of valve or any restriction of

IARE

flowing water, created breaking effect on the shaft, and which is reflected inopposition force of stator. Stator while reacting to proportional force pulls a spring balance, which is calibrated in kgs. Controlling all three valves enables to increase or decrease the load on the engine.

**CLUTCH ARRANGEMENT:**

A long lever with locking facility is provided. It helps to either couple engine to hydraulic brake or decouple both. Initially for no load do not couple these two and after increasing engine speed slowly engage same. Do not allow any water to dynamometer when engine is started. This is no load reading.

**OBSERVATIONS:**

1. Orifice diameter $d_0$ =25mm
2. Density of water $\rho_w$ =1000kg/m$^3$
3. Density of air $\rho_a$ =1.2kg/m$^3$
4. Density of Petrol $\rho_f$ =0.7kg/lit
5. Acceleration due to gravity g =9.81m/sec$^2$
6. Torque on length R =0.3mt
7. Calorific value of Petrol $C_v$ =43,210kJ/kg
8. Cd of orifice = 0.62
9. Cylinder bore D =73mm
10. Stroke length L =70mm

**AIM:**

The experiment is conducted to

a. To study and understand the performance characteristics of the engine.

b. To draw Performance curves and compare with standards.

**PROCEDURE:**

1. Check the lubricating oil level.
2. Check the fuel level.
3. Check and Release the load on the dynamometer if loaded.
4. Check the necessary electrical connections and switch on thePanel.
5. Provide the Battery Connections.
6. Open water valve for engine cooling and adjust flow rate , say 4to 6 LPM

**CONSTANT SPEED TEST:**

1. After engine picks up speed slowly, engage clutch, now engine is coupled with hydraulic dynamometer.

2. With the help of accelerator, increase engine to say 1500rpm.
3. Note down the time required for 10litres of water flow, time required for 10cc of fuel, manometer reading, spring balance reading, all temperatures.
4. For next load allow more water into dynamometer and also adjust throttle valve such that engine is loaded but with same RPM, 1500rpm.
5. Note down all readings.
6. Repeat experiment for next higher load, max 8kw.

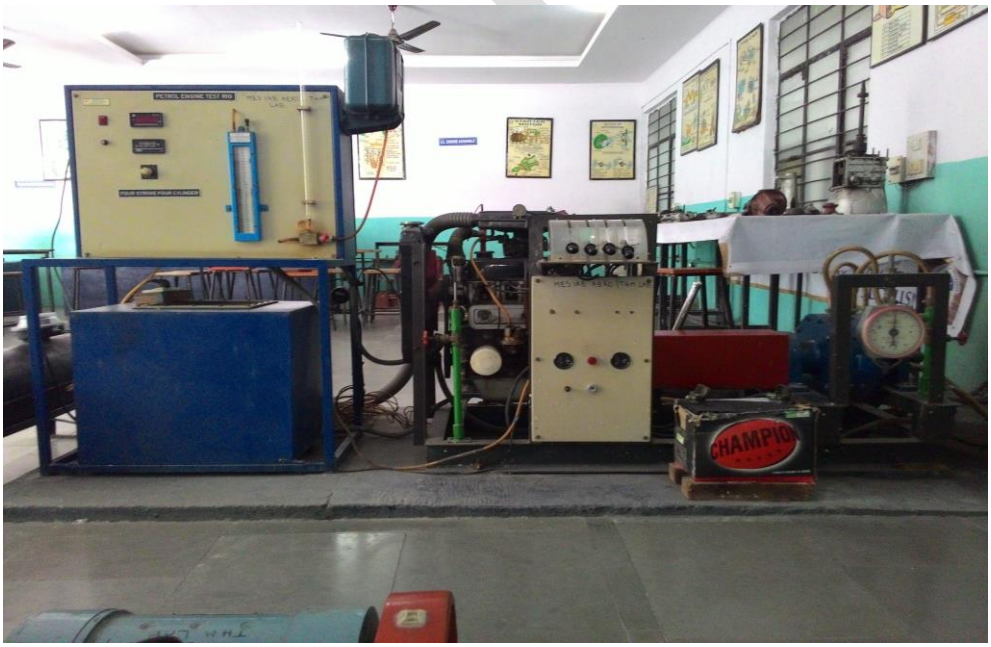

**OPERATING DYNAMOMETER:**

1. Inlet water Valveno1 (V1)-If knob is rotated clockwise LOAD is reduced, that means water entry is reduced.
2. If this V1 if rotated anticlock wise LOAD increased, here water is allowed into dynamometer-MORE the water into dynamometer MORE is LOAD.
3. Drain V2 if opened completely then load is reduced, if closed by rotating clockwise then LOAD is increased.
4. Overflow valve No.3(V3)-if closed then Load is increased, If opened then LOAD is reduced.
5. In this manner load has to be increased or decreased.

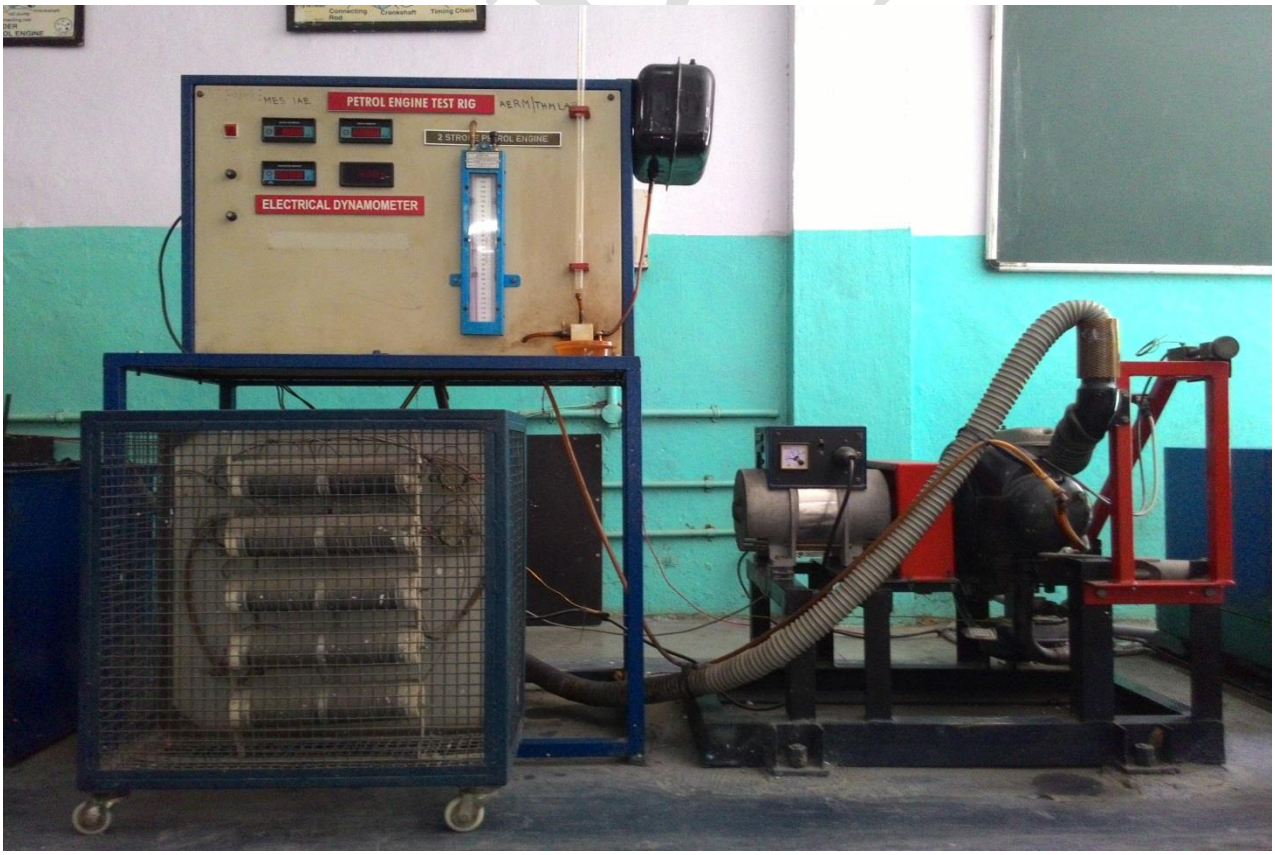

**I C Engines Performance Test For 4 Stroke S I Engine**

## TABULAR COLUMN:

| Sl. No. | Speed, rpm | Spring balance Wkg | Manometer Reading | | | Time for 10 cc of fuel collected,t sec |
|---|---|---|---|---|---|---|
| | | | $h_1$cm | $h_2$ cm | $H_w$=(h1~h2) | |
| | | | | | | |
| | | | | | | |
| | | | | | | |
| | | | | | | |
| | | | | | | |

## CALCULATIONS:

1. Area of Orifice $A_0$ =( π/4) $d_0^2$ sq.cm ($d_0$ is orifice diameter = 25mm=0.025m)
2. Head of Air $H_a = \frac{(h1-h2)x\rho w}{\rho a}$ in mts; $\rho_w$=1000kg/cm$^3$

   $\rho_a$=1.2kg/ cm$^3$, $h_1$ and $h_2$ in mts
3. Mass flow rate of Air Ma in kg/hr

   $Ma= A_0 \times C_d \times 3600 \times \rho_a \times \sqrt{2 \times g \times Ha}$ kg/hr
4. Total fuel consumption TFC : in kg/hr

   $TFC = \frac{10 \times 3600 \times \rho f}{t1 \times 1000}$
5. Brake Power BP in Kw
   a. With hydraulic brake dynamometer ( reaction type)
   b. BP= [ 2 x π x 9.81 x N x W x R]/60,000 kW
      i. Where R= Load arm length = 0.3mts
      ii. W= load shown on spring balance,kg
      iii. N= speed in rpm
6. Specific fuel consumption: SFC in Kg/Kw-hr
   1. SFC = TFC/BP
7. Air Fuel ratio : A/F

   A/F = $M_a$/TFC

8. Brake Thermal efficiency
9. $\eta_{bth}$ = [BP/TFC x CV ]x 100%,
10. Indicated Thermal efficiency
11. $\eta_{ith}$ = [IP/TFC x CV ]x 100%,

**GRAPHS:**

Plot curves of BP vs. TFC, SFC, and A/F.

PRE LAB QUESTIONS:

1.What are the 4strokes of SI engines?

2.What is the working cycle of SI Engine?

3.List out the performance parameters?

4.Indicate the different types of loads?

5.Differentiate SFC and TFC?

6.Concept of mass flow rate of air?

POST LAB QUESTIONS:

1.Dfifferentiate brake power and indicated power?

2.Define brake thermal efficiency?

3.Indicate mechanical efficiency in terms of BP and IP?

IARE

# EXPERIMENT NO:4

# IC ENGINES PERFORMANCE TEST FOR 2 STROKE S I ENGINE

IARE

**OBJECTIVE:** To conduct LOAD TEST
To calculate brake thermal efficiency
To determine A/F ratio.

**INTRODUCTION:**

Test rig is with two stroke Bajaj make Petrol engine, coupled to Electrical dynamometer. Engine is air cooled type, hence only load test can be conducted at a constant speed of 3000rpm. Test rig is complete with base, air measurement, fuel measurement and temperature measurement system. Thermocouple is employed tomeasure temperature digitally.

Two stroke engines are coupled with ports closing at inlet and exhaust. Hence when compared to four stroke engine, it has low fuel efficiency because scavenging effect. But its construction and maintenance is easy, and costs less.

**TEST SET UP:**

01. Main chassis, engine coupled to dynamometer
02. Control desk with all measurements
03. Hoses, cables, thermocouples, misc.

**CHASIS:**

It is made from strong MS channels, with foundation facility. Supportbracket, to hold by hand while kick starting the engine.

**Engine:**

Bajaj classic/Chetek
Two stroke, single cylinder, air cooled, petrol driven

| | |
|---|---|
| Compression Ratio | : 7.4:1 |
| Ignition timing | :Spark advance of 22 degree before TDC |
| Bore | :57 mm |
| Stroke length | :57 mm |
| Displacement | :145.45 cc |

**Observations:**

1. Orifice diameter $d_0$ =15.25mm
2. Density of water $\rho_w$ =1000kg/m$^3$
3. Density of air $\rho_a$ =1.2kg/m$^3$
4. Density of Petrol $\rho_f$ =0.7kg/lit
5. Acceleration due to gravity g =9.81m/sec$^2$
6. Alternator efficiency $\eta_g$ =70%
7. Calorific value of Petrol Cv =43,210kJ/kg

8. Cd of orifice = 0.62
9. Cylinder bore D =57mm
10. Stroke length L =57mm

**PROCEDURE:**

1. Fill up water in manometer to required level
2. Ensure petrol level in the fuel tank.
3. Ensure engine oil.
4. Put MCB of alternator to ON, switch of all load banks or bring aluminum conductor of water loading rheostat above water level.
5. Add water
6. Switch ON ignition
7. Fix accelerator at some setting
8. Now kick start the engine and when it pickups speed adjust at 3000 rpm
9. at this no load note down manometer, speed ,temperature, voltage current and time for 10 cc of fuel consumption.
10. Repeat for different loads.

**I C Engines Performance Test For 2 Stroke S I Engine**

## TABULAR COLUMN:

| Sl. No. | Speed, rpm | Spring balance Wkg | Manometer Reading | | | Time for 10 cc offuel collected, t sec |
|---|---|---|---|---|---|---|
| | | | $h_1$ cm | $h_2$ cm | $h_w$= (h1~h2) | |
| | | | | | | |
| | | | | | | |
| | | | | | | |
| | | | | | | |
| | | | | | | |
| | | | | | | |

## CALCULATIONS:

1. Area of Orifice $A_0 = (\pi/4)\, d_0^2$ sq.cm ( d0 is orifice diameter = mm)
2. Manometer Head Ha = $\frac{(h1-h2)x\rho w}{\rho a}$ ( in mts; $\rho w$=1000kg/cm$^3$

   $\rho_a$=1.2kg/ cm$^3$, $h_1$ and $h_2$ in mts
3. Mass flow rate of Air Ma in kg/hr

   Ma= $A_0$ x $C_d$ x3600 x $\rho a$ x $\sqrt{2 \times g \times Ha}$ kg/hr
4. Total fuel consumption TFC : in kg/hr

   TFC = $\frac{10 \times 3600 \times \rho f}{t1 \times 1000}$
5. Brake Power BP in Kw

   BP= $\frac{VI}{\eta g}$x1000 kW
6. Specific fuel consumption: SFC in Kg/Kw-hr

   SFC = TFC/BP
7. Air Fuel ratio : A/F

   A/F = Ma/TFC
8. Brake Thermal efficiency

   $\eta_{bth}$ = [BP/TFC x CV] x 100%,

## GRAPHS:

Plot curves of BP vs. TFC, SFC, A/F,

## PRECAUTIONS:

1. Do not allow speed above 3000 rpm

2. Don't increase load above 8 Amps
3. Don't run engine without engine oil
4. Mix petrol and 2T oil at 1 liter.

PRE LAB QUESTIONS:

1.What are the 2strokes of SI engines?

2.What is the working cycle of SI Engine?

3.List out the performance parameters?

4.Indicate the different types of loads?

5.Differentiate SFC and TFC?

6.Concept of mass flow rate of air?

POST LAB QUESTIONS:

1.Dfifferentiate brake power and indicated power?

2.Define brake thermal efficiency?

3.Indicate mechanical efficiency in terms of BP and IP?

IARE

# EXPIREMENT: 5

# IC ENGINE MORSE REATRDATION MOTORING TESTS

IARE

## INTRODUCTION:

The Test Rig is multi cylinder petrol engine coupled to a hydraulic brake and complete with all measurement systems, auto electrical panel , self-starter assembly, Morse test setup, battery etc., Engine is with 4 cylinder water cooled radiator is provided. Engine cooling is done by through continuous flowing water.

## SPECIFICATIONS:

1. Engine coupled to hydraulic brake
2. Clutch arrangement
3. Morse test setup
4. Stand, Panel with all measurements
5. Air tank, fuel tank
6. Auto electrical with battery

## DESCRIPTION OF THE APPARATUS:

| | |
|---|---|
| Engine | : Either PREMIERE / AMBASSODAR four cylinder four stroke water cooled automotive (reclaim) spark ignited with all accessories. |
| Make | : PREMIERE |
| Speed | : max 5000rpm |
| Power | : 23 HP at max speed |
| No of cylinders | : FOUR |
| Firing order | : 1-3-4-2 |
| Cylinder bore | : 73mm |
| Stroke length | : 70mm |
| Spark plug gap | : 0.64mm |

Other components include battery, starter motor, alternator/DC dynamo, ignition switch, solenoid, cables, accelerator assembly, radiator, valves etc.

## HYDRAULIC BRAKE:

It is a reaction type hydraulic dynamometer; a stator body can swing in its axis, depending upon the torque on the shaft. The shaft is extended at both ends and supported between two bearings. Rotor is coupled at one end to the engine shaft. Water is allowed inside through stator and flows inside pockets

IARE

of rotor and comes out of rotor. Any closure of valve or any restriction of flowing water, created breaking effect on the shaft, and which is reflected in opposition force of stator. Stator while reacting to proportional force pulls a spring balance, which is calibrated in kgs. Controlling all three valves enables to increase or decrease the load on the engine.

**CLUTCH ARRANGEMENT:**

A long lever with locking facility is provided. It helps to either couple engine to hydraulic brake or decouple both. Initially for no load do not couple these two and after increasing engine speed slowly engage same. Do not allow any water to dynamometer when engine is started. This is no load reading.

**OBSERVATIONS:**

1. Orifice diameter $d_0$ =25mm
2. Density of water $\rho_w$ =1000kg/m$^3$
3. Density of air $\rho_a$ =1.2kg/m$^3$
4. Density of Petrol $\rho_f$ =0.7kg/lit
5. Acceleration due to gravity g =9.81m/sec$^2$
6. Torque on length R =0.3mt
7. Calorific value of Petrol Cv =43,210kJ/kg
8. Cd of orifice = 0.62
9. Cylinder bore D =73mm
10. Stroke length L =70mm

**AIM:**

To Conduct Morse test to determine frictional power

To conduct motoring test

**CONSTANT SPEED TEST:**

1. After engine picks up speed slowly, engage clutch, now engine is coupled with hydraulic dynamometer.
2. With the help of accelerator, increase engine to say 1500rpm.
3. Note down the time required for 10litres of water flow, time required for 10cc of fuel, manometer reading, spring balance reading, all temperatures.
4. For next load allow more water into dynamometer and also adjust throttle valve such that engine is loaded but with same RPM, 1500rpm.
5. Note down all readings.
6. Repeat experiment for next higher load, max 8kw.

IARE

## OPERATING DYNAMOMETER:

1. Inlet water Valveno1 (V1)-If knob is rotated clockwise LOAD is reduced, that means water entry is reduced.
2. If this V1 if rotated anti clock wise LOAD increased, here water is allowed into dynamometer-MORE the water into dynamometer MORE is LOAD.
3. Drain V2 if opened completely then load is reduced, if closed by rotating clockwise then LOAD is increased.
4. Overflow valve No.3 (V3)-if closed then Load is increased, If opened then LOAD is reduced.
5. In this manner load has to be increased or decreased.

## MORSE TEST:

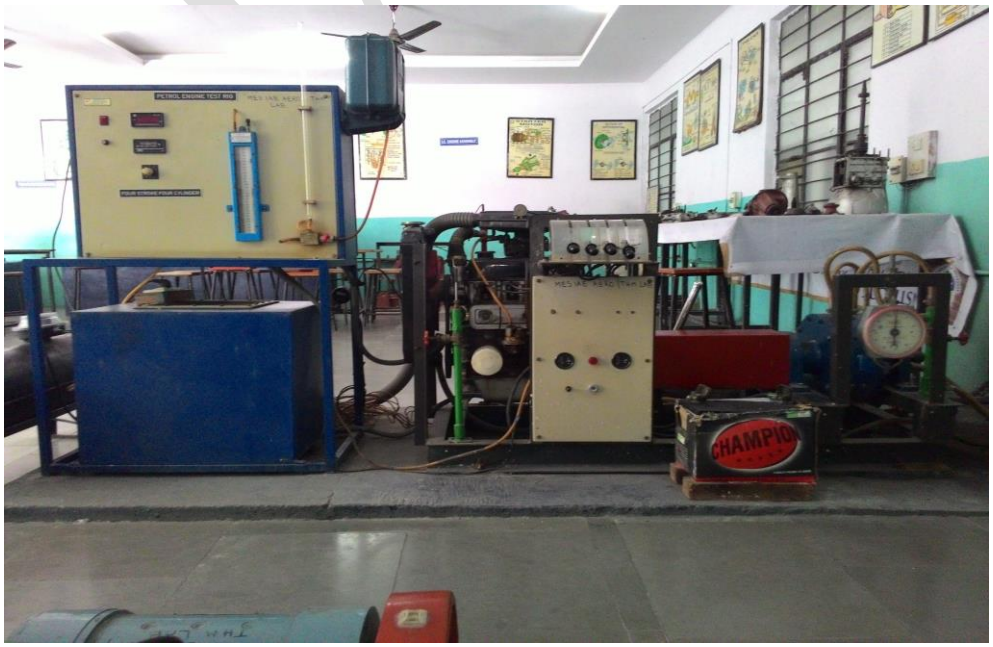

Above procedure is repeated, with some load and speed say 1500rpm note down spring balance reading and exact RPM.

1. Cut OFF switch No.1, now for the same load, engine speed drops, regains the set. Speed without altering throttle, decrease the load by dynamometer now note down spring balance and speed readings.
2. Put ON switch No.1, and put OFF No 2 and adjust load to bring same speed.
3. Put ON switch No.2 and put OFF switch 3, repeat above step.
4. Put ON switch No.3 and put OFF switch 4 and repeat above step
5. Care should be taken that at a time more than two switches should not be put off.

**I C Engine Morse Retardation Motoring Tests**

## TABULAR COLUMNS:

| Sl. No. | Speed,rpm | Spring balance Wkg | Manometer Reading | | | Time for 10 cc of fuel collected, t sec |
|---|---|---|---|---|---|---|
| | | | $h_1$ cm | $h_2$ cm | $h_w = (h1 \sim h2)$ | |
| | | | | | | |
| | | | | | | |
| | | | | | | |
| | | | | | | |
| | | | | | | |
| | | | | | | |

## *MORSE TEST:*

| Sl.No | Cylinders ON | Cylinders OFF | Load Kgs | Speed (N)rpm | BP |
|---|---|---|---|---|---|
| 1 | | | | | |
| 2 | | | | | |
| 3 | | | | | |
| 4 | | | | | |
| 5 | | | | | |

## CALCULATIONS:

1. Area of Orifice $A_0 = \frac{\pi}{4} d_0^2$ cm$^2$( $d_0$ is orifice diameter = 25mm=0.025m)

2. Head of Air $Ha = \frac{(h1-h2) x \rho w}{\rho a}$ ( in mts; $\rho w$=1000kg/cm$^3$

   $\rho_a$=1.2kg/ cm$^3$, $h_1$ and $h_2$ in mts

3. Mass flow rate of Air Ma in kg/hr

   $Ma = A_0 \times C_d \times 3600 \times \rho a \times \sqrt{2 \times g \times Ha}$ kg/hr

4. Total fuel consumption TFC : in kg/hr

   $TFC = \frac{10 \times 3600 \times \rho f}{t1 \times 1000}$

5. Brake Power BP in Kw
   a. With hydraulic brake dynamometer ( reaction type)

b. BP= [ 2 x π x 9.81 x N x W x R]/60,000 kW

Where R= Load arm length = 0.3mts
W= load shown on spring balance,kg
N= speed in rpm

6. Specific fuel consumption: SFC in Kg/Kw-hr
   1. SFC = TFC/BP

7. Air Fuel ratio : A/F
   A/F = Ma/TFC
8. Brake Thermal efficiency

$\eta_{bth}$ = [BP/TFC x CV] x 100%,

With MORSE TEST:
   a. Determine B, B1,B2,B3 and B4 – Brake powers as above
   b. Indicated Power in kW , IP = [ 4xB]-[B1+B2+B3+B4] kW
   c. Mechanical Efficiency $\eta_m$ = BP/IP

9. 9.Indicated Thermal efficiency

$\eta_{ith}$ = [IP/TFC x CV] x 100%.

**GRAPHS:**

Plot curves of BP vs. TFC, SFC, A/F, and Mechanical efficiency.

**MOTORING TEST:**

**CALCULATIONS:**

1. FRICTION POWER, FP

FP = (V*I) / 1000 KW

Where,
V= voltmeter reading on motoring side
I = ammeter reading on motoring side

PRE LAB QUESTIONS:

1.What are the 4strokes of SI engines?

2.What is the working cycle of SI Engine?

3.List out the performance parameters?

4.Indicate the different types of loads?

5.Differentiate SFC and TFC?

6.What are the different methods to find frictional power?

POST LAB QUESTIONS:

1.Dfifferentiate brake power and indicated power?

2.Define brake thermal efficiency?

3.Indicate mechanical efficiency in terms of BP and IP?

4.Explain the procedure for finding frictional power using Morse test?

IARE

# EXPERIMENT NO: 6

# I C ENGINE HEAT BALANCE –S I ENGINE

IARE

**AIM:** To conduct Heat Balance on S I Engine.

## INTRODUCTION:

The Test Rig is multi cylinder petrol engine coupled to a hydraulic brake and complete with all measurement systems, auto electrical panel , self-starter assembly, Morse test setup, battery etc., Engine is with 4 cylinder water cooled radiator is provided. Engine cooling is done by through continuous flowing water.

**Specifications:**

1. Engine coupled to hydraulic brake
2. Clutch arrangement
3. Morse test setup
4. Stand, Panel with all measurements
5. Air tank, fuel tank
6. Auto electrical with battery

## DESCRIPTION OF THE APPARATUS:

Engine: Either PREMIERE / AMBASSODAR four cylinder four stroke water cooled automotive (reclaim) spark ignited with all accessories.

| | |
|---|---|
| Make | : PREMIERE |
| Speed | : max 5000rpm |
| Power | : 23 HP at max speed |
| No of cylinders | : FOUR |
| Firing order | : 1-3-4-2 |
| Cylinder bore | : 73mm |
| Stroke length | : 70mm |
| Spark plug gap | : 0.64mm |

Other components include battery, starter motor, alternator/DC dynamo, ignition switch, solenoid, cables, accelerator assembly, radiator, valves etc.

**HYDRAULIC BRAKE:**

It is a reaction type hydraulic dynamometer; a stator body can swing in its axis, depending upon the torque on the shaft. The shaft is extended at both ends and supported between two bearings. Rotor is coupled at one end to the engine shaft. Water is allowed inside through stator and flows inside pockets of rotor and comes out of rotor. Any closure of valve or any restriction of flowing water, created breaking effect on the shaft, and which is reflected in opposition force of stator. Stator while reacting to proportional force pulls a

IARE

spring balance, which is calibrated in kgs. Controlling all three valves enables to increase or decrease the load on the engine.

CLUTCH ARRANGEMENT:

A long lever with locking facility is provided. It helps to either couple engine to hydraulic brake or decouple both. Initially for no load do not couple these two and after increasing engine speed slowly engage same. Do not allow any water to dynamometer when engine is started. This is no load reading.

**Observations:**

1. Orifice diameter $d_0$ =25mm
2. Density of water$\rho_w$ =1000kg/m$^3$
3. Density of air $\rho_a$ =1.2kg/m$^3$
4. Density of Petrol $\rho_f$ =0.7kg/lit
5. Acceleration due to gravity g =9.81m/sec$^2$
6. Torque on length R =0.3mt
7. Calorific value of Petrol Cv =43,210kJ/kg
8. Cd of orificeCd = 0.62
9. Cylinder bore D =73mm
10. Stroke length L =70mm

**OPERATING DYNAMOMETER:**

1. Inlet water Valveno1 (V1)-If knob is rotated clockwise LOAD is reduced, that means water entry is reduced.
2. If this V1 if rotated anti clock wise LOAD increased, here water is allowed into dynamometer-MORE the water into dynamometer MORE is LOAD.
3. Drain V2 if opened completely then load is reduced, if closed by rotating clockwise then LOAD is increased.
4. Overflow valve No.3 (V3)-if closed then Load is increased, If opened then LOAD is reduced.
5. In this manner load has to be increased or decreased.

IARE

## TABULAR COLUMN:

| Sl. No. | Speed,rpm | Spring balance Wkg | Manometer Reading | | | Time for 10 cc of fuel collected, t sec |
|---|---|---|---|---|---|---|
| | | | $h_1$ cm | $h_2$ cm | $h_w$ = (h1~h2) | |
| | | | | | | |
| | | | | | | |
| | | | | | | |
| | | | | | | |
| | | | | | | |
| | | | | | | |

## Temperature measurement:

| Sl. no | T1 room temp $^0$C | T2 inlet water $^0$C | T3 outlet water $^0$C | T4 exhaust gases $^0$C |
|---|---|---|---|---|
| | | | | |
| | | | | |
| | | | | |
| | | | | |
| | | | | |

## CALCULATIONS:

1. Area of Orifice $A_0 = \frac{\pi}{4} d_0^2$ cm$^2$( $d_0$ is orifice diameter = 25mm=0.025m)

2. Head of Air $Ha = \frac{(h1-h2) x \rho w}{\rho a}$ ( in mts; $\rho w$=1000kg/cm$^3$

   $\rho_a$=1.2kg/ cm$^3$, $h_1$ and $h_2$ in mts

3. Mass flow rate of Air Ma in kg/hr

   $Ma = A_0 \times C_d \times 3600 \times \rho a \times \sqrt{2 \times g \times Ha}$ kg/hr

4. Total fuel consumption TFC : in kg/hr

$$TFC = \frac{10 \times 3600 \times \rho f}{t1 \times 1000}$$

5. Brake Power BP in Kw
   a. With hydraulic brake dynamometer ( reaction type)
   b. BP= [ 2 x π x 9.81 x N x W x R]/60,000 kW

Where R= Load arm length = 0.3mts
W= load shown on spring balance,kg
N= speed in rpm

6. Specific fuel consumption: SFC in Kg/Kw-hr
   1. SFC = TFC/BP

7. Air Fuel ratio : A/F

   A/F = Ma/TFC

8. Brake Thermal efficiency

$\eta_{bth}$ = [BP/TFC x CV] x 100%,

*Heat Balance Sheet Calculations in MINUTES basis:*

A. Credit side:

Heat Input: $H_i$

$$H_i = \frac{TFC \times CV}{60} kJ/min$$

B. Debit Side:
   a. Heat converted into useful work Hb

      $H_b$ = BP x 60 kJ/min
   b. Heat carried away by engine cooling water Hw

      $$H_w = \frac{1 x Cpw \times (T3 - T2)}{t2} x60 kJ/min$$
   c. Heat carried away by exhaust gases

      $H_e$ = [$M_e$ x $C_{pg}$ x (T4-T1)] kJ/min

      $M_e$= mass flow rate of exhaust gas in Kg/min

      $C_{pg}$= specific heat of exhaust gas 1.005kJ/KgK

      $M_e$= Ma+ TFC in Kg/hr.
   d. Un accountable losses:

      Hu= [$H_i$]-{$H_b$+$H_w$+$H_e$} kJ/min

**HEAT BALANCE SHEET:**

| **Credit Side (Input)** | | | | **Debit Side(Out Put)** | | | |
|---|---|---|---|---|---|---|---|
| Sl. No. | Particulars | Heat, Kj/Min | % | Sl. No. | Particulars | Heat, Kj/Min | % |
| | Hi | | | | Hb | | |
| | | | | | Hw | | |
| | | | | | He | | |
| | | | | | Hu | | |
| Total: | | | 100 | | | | 100 |

**PRE LAB QUESTIONS:**

1.What are the 4strokes of SI engines?

2.What is the working cycle of SI Engine?

3.List out the performance parameters?

4.Indicate the different types of loads?

5.Differentiate SFC and TFC?

6.What are the different heat losses in SI engines?

**POST LAB QUESTIONS:**

1.Dfifferentiate brake power and indicated power?

2.Define brake thermal efficiency?

3.Explain different heat losses by using Sankey diagram?

IARE

# EXPERIMENT NO: 07

# I C ENGINE ECONOMICAL SPEED TESTONS I ENGINE

IARE

## INTRODUCTION:

The Test Rig is multi cylinder petrol engine coupled to a hydraulic brake and complete with all measurement systems, auto electrical panel , self-starter assembly, Morse test setup, battery etc., Engine is with 4 cylinder water cooled radiator is provided. Engine cooling is done by through continuous flowing water.

## SPECIFICATIONS:

- Engine coupled to hydraulic brake
- Clutch arrangement
- Morse test setup
- Stand, Panel with all measurements
- Air tank, fuel tank
- Auto electrical with battery

## DESCRIPTION OF THE APPARATUS:

Engine : Either PREMIERE / AMBASSODAR four cylinder four stroke water cooled automotive (reclaim) spark ignited with all accessories.

Make : PREMIERE
Speed : max 5000rpm
Power : 23 HP at max speed
No of cylinders : FOUR
Firing order : 1-3-4-2
Cylinder bore : 73mm
Stroke length : 70mm
Spark plug gap : 0.64mm

Other components include battery, starter motor, alternator/DC dynamo, ignition switch, solenoid, cables, accelerator assembly, radiator, valves etc.

## HYDRAULIC BRAKE:

It is a reaction type hydraulic dynamometer; a stator body can swing in its axis, depending upon the torque on the shaft. The shaft is extended at both ends and supported between two bearings. Rotor is coupled at one end to the engine shaft. Water is allowed inside through stator and flows inside pockets of rotor and comes out of rotor. Any closure of valve or any restriction of flowing water, created breaking effect on the shaft, and which is reflected in opposition force of stator. Stator while reacting to proportional force pulls a spring balance,

which is calibrated in kgs. Controlling all three valves enables to increase or decrease the load on the engine.

**CLUTCH ARRANGEMENT:**

A long lever with locking facility is provided. It helps to either couple engine to hydraulic brake or decouple both. Initially for no load do not couple these two and after increasing engine speed slowly engage same. Do not allow any water to dynamometer when engine is started. This is no load reading.

**OBSERVATIONS:**

11. Orifice diameter $d_0$ =25mm
12. Density of water $\rho_w$ =1000kg/m$^3$
13. Density of air $\rho_a$ =1.2kg/m$^3$
14. Density of Petrol $\rho_f$ =0.7kg/lit
15. Acceleration due to gravity g =9.81m/sec$^2$
16. Torque on length R =0.3mt
17. Calorific value of Petrol Cv =43,210kJ/kg
18. Cd of orifice = 0.62
19. Cylinder bore D =73mm
20. Stroke length L =70mm

**AIM:**

To Conduct Economical speed test on SI engine

**CONSTANT SPEED TEST:**

1. After engine picks up speed slowly, engage clutch, now engine is coupled with hydraulic dynamometer.
2. With the help of accelerator, increase engine to say 1500rpm.
3. Note down the time required for 10litres of water flow, time required for 10cc of fuel, manometer reading, spring balance reading, all temperatures.
4. For next load allow more water into dynamometer and also adjust throttle valve such that engine is loaded but with same RPM, 1500rpm.
5. Note down all readings.
6. Repeat experiment for next higher load, max 8kw.

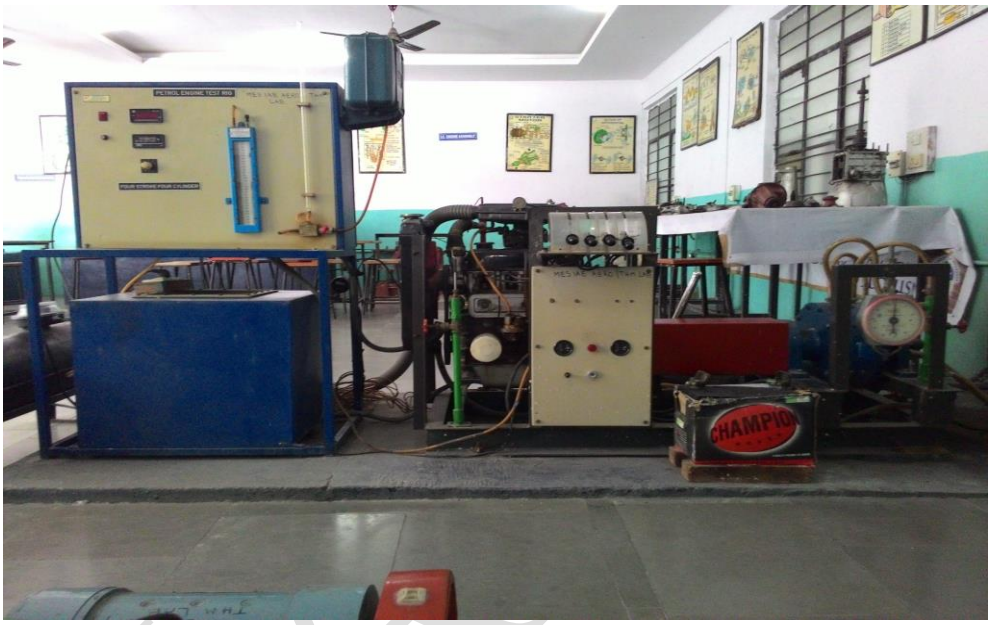

**OPERATING DYNAMOMETER:**

6. Inlet water Valveno1 (V1)-If knob is rotated clockwise LOAD is reduced, that means water entry is reduced.

7. If this V1 if rotated anti clock wise LOAD increased, here water is allowed into dynamometer-MORE the water into dynamometer MORE is LOAD.
8. Drain V2 if opened completely then load is reduced, if closed by rotating clockwise then LOAD is increased.
9. Overflow valve No.3 (V3)-if closed then Load is increased, If opened then LOAD is reduced.
10. In this manner load has to be increased or decreased.

**TABULAR COLUMN:**

| Sl. No. | Speed,rpm | Spring balance Wkg | Manometer Reading | | | Time for 10 cc of fuel collected, t sec |
|---|---|---|---|---|---|---|
| | | | $h_1$ cm | $h_2$ cm | $h_w = (h1 \sim h2)$ | |
| | | | | | | |
| | | | | | | |
| | | | | | | |
| | | | | | | |
| | | | | | | |
| | | | | | | |

## CALCULATIONS:

1. Area of Orifice $A_0 = \frac{\pi}{4} d_0^2$ $cm^2$( $d_0$ is orifice diameter = 25mm=0.025m)

2. Head of Air Ha = $\frac{(h1-h2) x \rho w}{\rho a}$ ( in mts; ρw=1000kg/$cm^3$

   $\rho_a$=1.2kg/ $cm^3$, $h_1$ and $h_2$ in mts

3. Mass flow rate of Air Ma in kg/hr

   Ma= $A_0$ x $C_d$ x3600 x ρa x $\sqrt{2 \times g \times Ha}$ kg/hr

4. Total fuel consumption TFC : in kg/hr

   TFC = $\frac{10 \times 3600 \times \rho f}{t1 \times 1000}$

5. Brake Power BP in Kw
   a. With hydraulic brake dynamometer ( reaction type)
   b. BP= [ 2 x π x 9.81 x N x W x R]/60,000 kW

Where R= Load arm length = 0.3mts
W= load shown on spring balance,kg
N= speed in rpm

6. Specific fuel consumption: SFC in Kg/Kw-hr
   1. SFC = TFC/BP

7. Air Fuel ratio : A/F

   A/F = Ma/TFC

8. Brake Thermal efficiency

   $\eta_{bth}$ = [BP/TFC x CV] x 100%,

Graphs:
Draw graph BP vs $\eta_{bth}$,load,A/F.

**PRE LAB QUESTIONS:**

1.What are the 4strokes of SI engines?

2.What is the working cycle of SI Engine?

3.List out the performance parameters?

4.Indicate the different types of loads?

5.Differentiate SFC and TFC?

6.Concept of mass flow rate of air?

**POST LAB QUESTIONS:**

1.Dfifferentiate brake power and indicated power?

2.Define brake thermal efficiency?

3.Indicate mechanical efficiency in terms of BP and IP?

IARE

# EXPERIMENT 8

# HEAT BALANCE TEST ON DIESEL ENGINE

IARE

## INTRODUCTION

A machine, which uses heat energy obtained from combustion of fuel and converts it into mechanical energy, is known as a Heat Engine. They are classified as External and Internal Combustion Engine. In an External Combustion Engine, combustion takes place outside the cylinder and the heat generated from the combustion of the fuel is transferred to the working fluid which is then expanded to develop the power. An Internal Combustion Engine is one where combustion of the fuel takes place inside the cylinder and converts heat energy into mechanical energy. IC engines may be classified based on the working cycle, thermodynamic cycle, speed, fuel, cooling, method of ignition, mounting of engine cylinder and application.

Diesel Engine is an internal combustion engine, which uses heavy oil or diesel oil as a fuel and operates on two or four stroke. In a 4-stroke Diesel engine, the working cycle takes place in two revolutions of the crankshaft or 4 strokes of the piston. In this engine, pure air is sucked to the engine and the fuel is injected with the combustion taking place at the end of the compression stroke. The power developed and the performance of the engine depends on the condition of operation. So it is necessary to test an engine for different conditions based on the requirement.

## DESCRIPTION OF THE APPARATUS:

### a. Electrical Loading (Water cooled)

1. The equipment consists of **KIRLOSKAR** Diesel Engine (Crank started) of **5hp (3.7kW)** capacity and is Water cooled.
2. The Engine is coupled to a same capacity DC alternator with resistance heaters to dissipate the energy.
3. Thermocouples are provided at appropriate positions and are read by a digital temperature indicator with channel selector to select the position.
4. Rota meters of range 15LPM & 10LPM are used for direct measurement of water flow rate to the engine and calorimeter respectively.
5. Engine Speed and the load applied at various conditions is determined by a Digital RPM Indicator and spring balance reading.

6. A separate air box with orifice assembly is provided for regularizing and measuring the flow rate of air. The pressure difference at the orifice is measured by means of Manometer.
7. A volumetric flask with a fuel distributor is provided for measurement and directing the fuel to the engine respectively.

**EXPERIMENTATION:**

**AIM:** The experiment is conducted to

a) To study and understand the performance characteristics of the engine.
b) To draw Performance curves and compare with standards.

**PROCEDURE:**

1. Give the necessary electrical connections to the panel.
2. Check the lubricating oil level in the engine.
3. Check the fuel level in the tank.
4. Allow the water to flow to the engine and the calorimeter and adjust the flow rate to 6lpm & 3lpm respectively.
5. Release the load if any on the dynamometer.
6. Open the three-way cock so that fuel flows to the engine.
7. Start the engine by cranking.
8. Allow to attain the steady state.
9. Load the engine by slowly tightening the yoke rod handle of the Rope brake drum.
10. Note the following readings for particular condition,
    a. Engine Speed
    b. Time taken for ____cc of diesel consumption
    c. Rota meter reading.
    d. Manometer readings, in cm of water &
    e. Temperatures at different locations.
11. Repeat the experiment for different loads and note down the above readings.
12. After the completion release the load and then switch of the engine.
13. Allow the water to flow for few minutes and then turn it off.

IARE

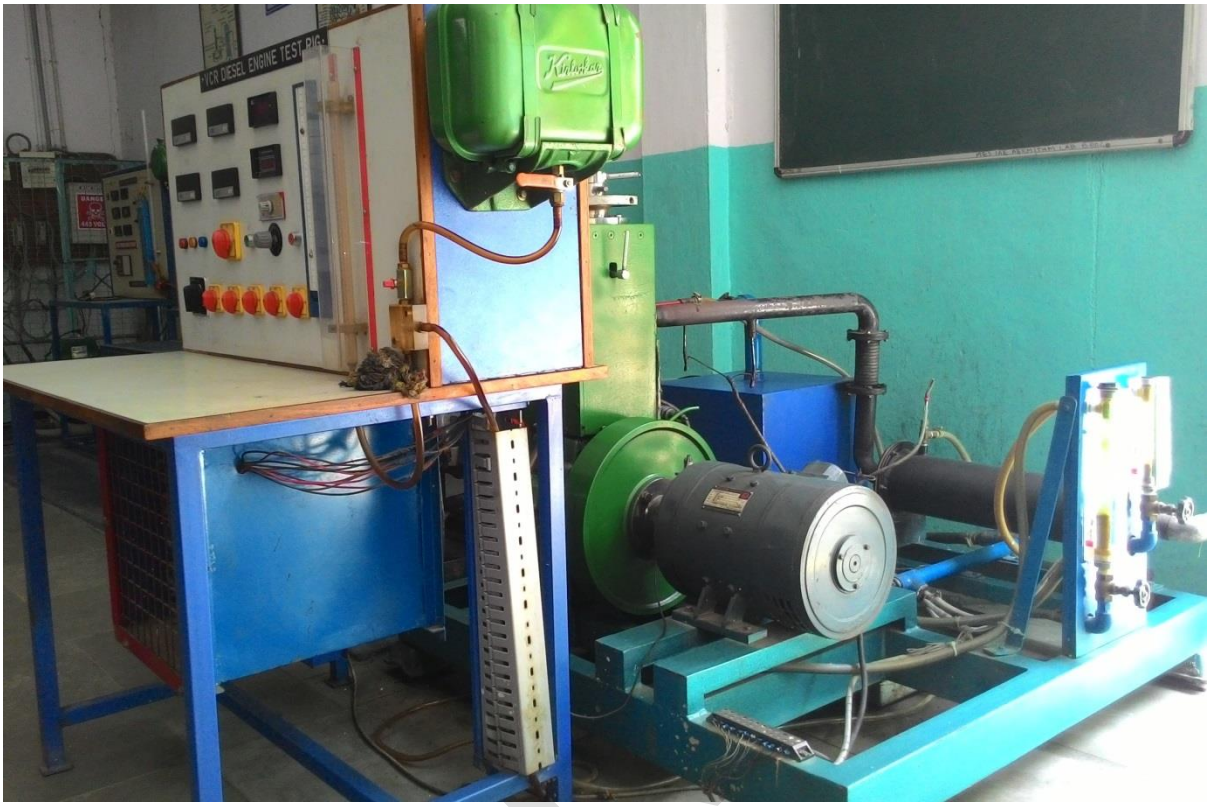


**TABULAR COLUMN:**

| Sl. No. | Speed, rpm | Spring balance W kg | Manometer Reading | | | Time for 10 cc of fuel collected, t sec | Voltmeter reading | Ammeter reading |
|---|---|---|---|---|---|---|---|---|
| | | | $h_1$ cm | $h_2$ cm | $h_w$ = (h1~h2) | | | |
| | | | | | | | | |
| | | | | | | | | |
| | | | | | | | | |
| | | | | | | | | |
| | | | | | | | | |
| | | | | | | | | |

**CALCULATIONS:**

1. Mass of fuel consumed, mf

$M_f$= ($X_{cc}$ x Specific gravity of the fuel) 1000 x t kg/sec

Where,
$S_g$ of Diesel is = 0.827
Xcc is the volume of fuel consumed = 10ml
t is time taken in seconds

2. Heat Input, $H_I$

$H_I = m_f$ x Calorific Value of Fuel kW

Where, Calorific value of diesel =44631.96 kj/kg

3. Output Or Brake Power, Bp

BP=(Vx I)/1000KW
Where,
V= Voltmeter reading in volts
I= Ammeter reading in Amps

IARE

Tabular column for temperatures

| SNO | T1 | T2 | T3 | T4 | T5 | T6 |
|---|---|---|---|---|---|---|
| | | | | | | |
| | | | | | | |
| | | | | | | |
| | | | | | | |
| | | | | | | |
| | | | | | | |

*Heat Balance Sheet Calculations:*

C. Credit side:

Heat Input: $H_i$

$H_i = \frac{TFC \times CV}{60}$ kJ/min

D. Debit Side:

e. Heat converted into useful work Hb

$H_b = BP \times 60$ kJ/min

f. Heat carried away by engine cooling water Hw

$H_w = \frac{1 \times Cpw \times (T3 - T2)}{t2} \times 60$ kJ/min

g. Heat carried away by exhaust gases

$H_e = [M_e \times C_{pg} \times (T4-T1)]$ kJ/min

$M_e$= mass flow rate of exhaust gas in Kg/min

$C_{pg}$= specific heat of exhaust gas 1.005kJ/KgK

$M_e$= Ma+ TFC in Kg/hr.

h. Un accountable losses:

$Hu = [H_i]-\{H_b+H_w+H_e\}$ kJ/min

IARE

**HEAT BALANCE SHEET:**

| **Credit Side (Input)** | | | | **Debit Side(Out Put)** | | | |
|---|---|---|---|---|---|---|---|
| Sl. No. | Particulars | Heat, Kj/Min | % | Sl. No. | Particulars | Heat, Kj/Min | % |
| | Hi | | | | Hb | | |
| | | | | | Hw | | |
| | | | | | He | | |
| | | | | | Hu | | |
| Total: | | | 100 | | | | 100 |

**PRE LAB QUESTIONS:**

1.What are the 4strokes of CI engines?

2.What is the working cycle of CI Engine?

3.List out the performance parameters?

4.Indicate the different types of loads?

5.Differentiate SFC and TFC?

6.Describe different heat losses in CI engines?

**POST LAB QUESTIONS:**

1.Dfifferentiate brake power and indicated power?

2.Define brake thermal efficiency?

3.Explain the heat balancing of Diesel engine?

IARE

# EXPERIMENT NO: 9

# I C ENGINES AFFECT OF AIR FUEL RATIO IN A S I ENGINE

IARE

**OBJECTIVE**: To determine the effect of A/F ratio on S I Engine.

## INTRODUCTION

Test rig is with two stroke Bajaj make Petrol engine, coupled to Electrical dynamometer. Engine is air cooled type, hence only load test can be conducted at a constant speed of 3000rpm. Test rig is complete with base, air measurement, fuel measurement and temperature measurement system. Thermocouple is employed to measure temperature digitally.

Two stroke engines are coupled with ports closing at inlet and exhaust. Hence when compared to four stroke engine, it has low fuel efficiency because scavenging effect. But its construction and maintenance is easy, and costs less.

**TEST SET UP:**

01. Main chassis, engine coupled to dynamometer
02. Control desk with all measurements
03. Hoses, cables, thermocouples, misc.

**CHASIS:**

It is made from strong MS channels, with foundation facility. Supportbracket, to hold by hand while kick starting the engine.

Engine:

Bajaj classic/Chetek

Two stroke,single cylinder, air cooled, petrol driven

| | |
|---|---|
| Compression Ratio | : 7.4:1 |
| Ignition timing | : Spark advance of 22 degree before TDC |
| Bore | : 57 mm |
| Stroke length | : 57 mm |
| Displacement | : 145.45 cc |

**Observations:**

1. Orifice diameter $d_0$ =15.25mm
2. Density of water $\rho_w$ =1000kg/m$^3$
3. Density of air $\rho_a$ =1.2kg/m$^3$
4. Density of Petrol $\rho_f$ =0.7kg/lit
5. Acceleration due to gravity g =9.81m/sec$^2$
6. Alternator efficiency $\eta_g$ =70%
7. Calorific value of Petrol $C_v$ =43,210kJ/kg
8. Cd of orifice $C_d$ = 0.62

9. Cylinder bore D =57mm
10. Stroke length L =57mm

**TABULAR COLUMN:**

| Sl. No. | Speed,rpm | Spring balance Wkg | Manometer Reading | | | Time for 10 cc of fuel collected, t sec |
|---|---|---|---|---|---|---|
| | | | $h_1$ cm | $h_2$ cm | $h_w$ = (h1~h2) | |
| | | | | | | |
| | | | | | | |
| | | | | | | |
| | | | | | | |
| | | | | | | |
| | | | | | | |

**PROCEDURE:**

1. Fill up water in manometer to required level
2. Ensure petrol level in the fuel tank.
3. Ensure engine oil.
4. Put MCB of alternator to ON,switch of all load bank or bring aluminium conductor of water loading rheostat above water level.
5. Add water
6. Switch ON ignition
7. Fix accelelrator at some setting
8. Now kick start the engine and when it pickups speed adjust at 3000 rpm
9. at this no load note down manometer,speed ,temperature,voltage current and time for 10 cc of fuel consumption.
10. Repeat for different loads.

**CALCULATIONS:**

1. Area of Orifice $A_0 = \frac{\pi}{4} d_0^2$sq.cm ( $d_0$ is orifice diameter = mm)
2. Manometer Head Ha =( $h_1$-$h_2$) x$\frac{\rho w}{\rho a}$ m ($\rho_w$=1000kg/m$^3$)
   1. $\rho_a$=1.2kg/m$^3$
   2. $h_1$ and $h_2$ in m
3. Mass flow rate of Air $M_a$ in kg/hr

$$Ma = A_0 \times C_d \times 3600 \times \rho_a \times \sqrt{2 \times g \times Ha} \text{ kg/hr}$$

4. Total fuel consumption TFC : in kg/hr

$$TFC = \frac{10 \times 3600 \times \rho f}{t1 \times 1000}$$

5. Brake Power BP in Kw

$$BP = \frac{VI}{\eta g \times 1000} \text{ kW}$$

6. Specific fuel consumption: SFC in Kg/Kw-hr

SFC = TFC/BP

7. Air Fuel ratio : A/F

A/F = Ma/TFC

**GRAPHS:**

Plot curves of BP vs. TFC, SFC, A/F,

**PRECAUTIONS:**

1. Do not allow speed above 3000 rpm
2. Don't increase load above 8 Amps
3. Don't run engine without engine oil
4. Mix petrol and 2T oil at 1 liter.

PRE LAB QUESTIONS:

1.What are the 4strokes of SI engines?

2.What is the working cycle of SI Engine?

3.List out the performance parameters?

4.Indicate the different types of loads?

5.Differentiate SFC and TFC?

IARE

6.Define Air –Fuel ratio?

POST LAB QUESTIONS:

1.Dfifferentiate brake power and indicated power?

2.Define brake thermal efficiency?

3.Indicate mechanical efficiency in terms of BP and IP?

4.How the Air-fuel ratio effects the brake thermal efficiency?

IARE

# EXPERIMENT NO: 10

# PERFORMANCE TEST ON VARIABLE COMPRESSION RATIO ENGINE

IARE

## INTRODUCTION

A machine, which uses heat energy obtained from combustion of fuel and converts it into mechanical energy, is known as a Heat Engine. They are classified as External and Internal Combustion Engine. In an External Combustion Engine, combustion takes place outside the cylinder and the heat generated from the combustion of the fuel is transferred to the working fluid which is then expanded to develop the power. An Internal Combustion Engine is one where combustion of the fuel takes place inside the cylinder and converts heat energy into mechanical energy. IC engines may be classified based on the working cycle, thermodynamic cycle, speed, fuel, cooling, method of ignition, mounting of engine cylinder and application.

Diesel Engine is an internal combustion engine, which uses heavy oil or diesel oil as a fuel and operates on two or four stroke. In a 4-stroke Diesel engine, the working cycle takes place in two revolutions of the crankshaft or 4 strokes of the piston. In this engine, pure air is sucked to the engine and the fuel is injected with the combustion taking place at the end of the compression stroke. The power developed and the performance of the engine depends on the condition of operation. So it is necessary to test an engine for different conditions based on the requirement.

## DESCRIPTION OF THE APPARATUS:

**b. Electrical Loading (Water cooled)**

8. The equipment consists of **KIRLOSKAR** Diesel Engine (Crank started) of **5hp (3.7kW)** capacity and is Water cooled.
9. The Engine is coupled to a same capacity DC alternator with resistance heaters to dissipate the energy.
10. Thermocouples are provided at appropriate positions and are read by a digital temperature indicator with channel selector to select the position.
11. Rota meters of range 15LPM & 10LPM are used for direct measurement of water flow rate to the engine and calorimeter respectively.
12. Engine Speed and the load applied at various conditions is

determined by a Digital RPM Indicator and spring balance reading.

13. A separate air box with orifice assembly is provided for regularizing and measuring the flow rate of air. The pressure difference at the orifice is measured by means of Manometer.
14. A volumetric flask with a fuel distributor is provided for measurement and directing the fuel to the engine respectively.

**EXPERIMENTATION:**

**AIM:** The experiment is conducted to

c) To study and understand the performance characteristics of the engine.
d) To draw Performance curves and compare with standards.

**PROCEDURE:**

14. Give the necessary electrical connections to the panel.
15. Check the lubricating oil level in the engine.
16. Check the fuel level in the tank.
17. Allow the water to flow to the engine and the calorimeter and adjust the flow rate to 6lpm & 3lpm respectively.
18. Release the load if any on the dynamometer.
19. Open the three-way cock so that fuel flows to the engine.
20. Start the engine by cranking.
21. Allow to attain the steady state.
22. Load the engine by slowly tightening the yoke rod handle of the Rope brake drum.
23. Note the following readings for particular condition,
    a. Engine Speed
    b. Time taken for ____cc of diesel consumption
    c. Rota meter reading.
    d. Manometer readings, in cm of water &
    e. Temperatures at different locations.
24. Repeat the experiment for different loads and note down the above readings.
25. After the completion release the load and then switch of the engine.
26. Allow the water to flow for few minutes and then turn it off.

IARE

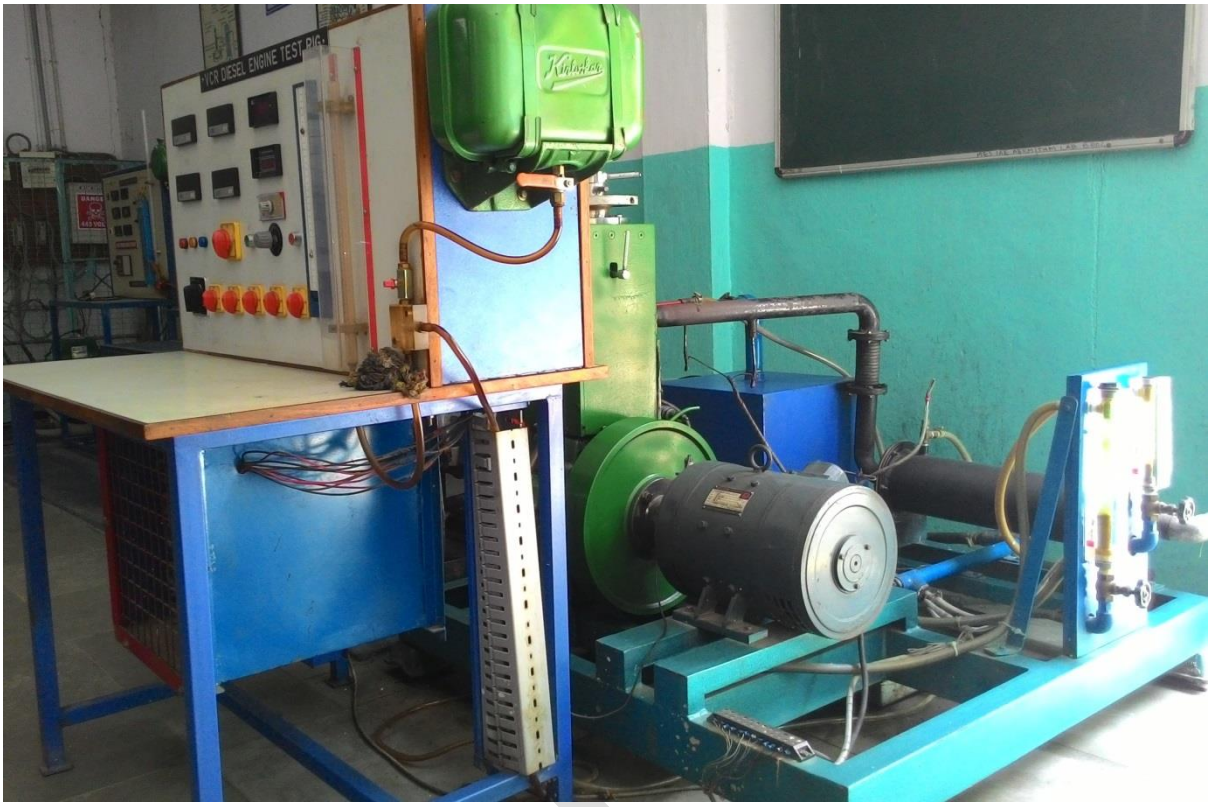


**Performance Test on Variable Compression Ratio Engine**

## TABULAR COLUMN:

| Sl. No. | Speed, rpm | Spring balance W kg | Manometer Reading | | | Time for 10 cc of fuel collected, t sec | Voltmeter reading | Ammeter reading |
|---|---|---|---|---|---|---|---|---|
| | | | $h_1$ cm | $h_2$ cm | $h_w = (h1 \sim h2)$ | | | |
| | | | | | | | | |
| | | | | | | | | |
| | | | | | | | | |
| | | | | | | | | |
| | | | | | | | | |
| | | | | | | | | |

## CALCULATIONS:

4. Mass of fuel consumed, mf

$M_{f=}$ ($X_{cc}$ x Specific gravity of the fuel) 1000 x t kg/sec

Where,
$S_g$ of Diesel is = 0.827
Xcc is the volume of fuel consumed = 10ml
t is time taken in seconds

5. Heat Input, $H_I$

$H_I = m_f$ x Calorific Value of Fuel kW

Where, Calorific value of diesel =44631.96 kj/kg

6. Output Or Brake Power, Bp

BP=(Vx I)/1000KW
Where,
V= Voltmeter reading in volts
I= Ammeter reading in Amps

7. Specific Fuel Consumption,Sfc

SFC= $m_f$x 3600/BP kg/KW-hr

8. Brake Thermal Efficiency$\eta_{bth}$%

$\eta_{bth}$% = (3600x 100)/ (SFCx CV)

9. Mechanical Efficiency$\eta_{mech}$%

$\eta_{mech}$% = (BP/IP)x 100

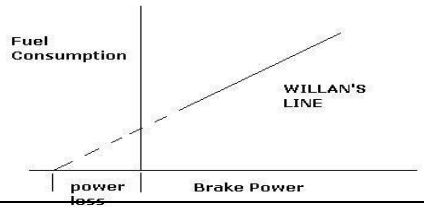

Determine the IP = Indicated power, using WILLAN'S LINE method and yhe procedure is as below:

- Draw the graph of Fuel consumption Vs. Brake power.
- Extend the line obtained tillit cuts the brake power axis.
- The point where it cuts the brake power axis till the zero point will give the power losses(Friction Power loss)
- With this IP can be found using the relation:

IP = BP+ FP

10. Calculation Of Head Of Air,Ha

$Ha = h_w \times (\rho_w/\rho_a)$

Where;

$\rho_w = 1000\ kg/m^3$

$\rho_a = 1.2\ kg/m^3$

$h_w$ is the head in water column in 'm' of water

11. Volumetric Efficiency , $\eta_{vol}\%$

$$\eta_{vol}\% = (Q_a/Q_{th}) \times 100$$

where,

Qa = actual volume of air taken = $C_d x a x \sqrt{2gHa}$

Where $C_d$= Coefficient of discharge of orifice=0.62

a=area of the orifice= $[(\pi(0.02)^2)/4]$

$H_a$ =head in air column, m of air.

$Q_{th}$= theoretical volume of air taken

$Q_{th} = \frac{L x A x N}{60 x 2}$ $[A = (\pi x D^2)/4$

Where D= Bore diameter of the engine = 0.08m

L= Length of the stroke =0.110m

N is speed of the engine in rpm

**TABULATIONS:**

| Sl. No | Input Power | Output Power | SFC | Brake Thermal Efficiency | Mechanical Efficiency | Volumetric efficiency |
|---|---|---|---|---|---|---|
| | | | | | | |
| | | | | | | |
| | | | | | | |
| | | | | | | |
| | | | | | | |

**CALCULATIONS:**

2. FRICTION POWER, FP

FP = (V*I) / 1000 KW

Where,

V= voltmeter reading on motoring side

I = ammeter reading on motoring side

**Graphs to be plotted:** 1) SFC v/s BP

2) ηbth v/s BP

3)$\eta_{mech}$ v/s BP

4) $\eta_{vol}$ v/s BP

**RESULT:**

**PRE LAB QUESTIONS:**

1.What are the 4strokes of CI engines?

2.What is the working cycle of CI Engine?

3.List out the performance parameters?

4.Indicate the different types of loads?

5.Differentiate SFC and TFC?

6.Concept of mass flow rate of air?

**POST LAB QUESTIONS:**

1.Dfifferentiate brake power and indicated power?

2.Define brake thermal efficiency?

3.Indicate mechanical efficiency in terms of BP and IP?

4.Determine frictional power by using wilson's line?

IARE

# EXPERIMENT NO: 11

# VOLUMETRIC EFFICIENCY OF A RECIPROCATING AIR COMPRESSOR

IARE

## INTRODUCTION

A COMPRESSOR is a device, which sucks in air at atmospheric pressure & increases its pressure by compressing it. If the air is compressed in a single cylinder it is called as a Single Stage Compressor. If the air is compressed in two or more cylinders it is called as a Multi Stage Compressor.

In a Two Stage Compressor the air is sucked from atmosphere & compressed in the first cylinder called the low-pressure cylinder. The compressed air then passes through an inter cooler where its temperature is reduced. The air is then passed into the second cylinder where it is further compressed. The air further goes to the air reservoir where it is stored.

**DESCRIPTION OF THE APPARATUS:**

1. Consists of Two Stage Reciprocating air compressor of 3hp capacity. The compressor is fitted with similar capacity Motor as a driver and 160lt capacity reservoir tank.
2. Air tank with orifice plate assembly is provided to measure the volume of air taken and is done using the Manometer provided.
3. Compressed air is stored in an air reservoir, which is provided with a pressure gauge and automatic cut-off.
4. Necessary Pressure and Temperature tapings are made on the compressor for making different measurements
5. Temperature is read using the Digital temperature indicator and speed by Digital RPM indicator.

**EXPERIMENTATION:**

**AIM:** The experiment is conducted at various pressures to

a. Determine the Volumetric efficiency.
b. Determine the Isothermal efficiency.

**PROCEDURE:**

1. Check the necessary electrical connections and also for the direction of the motor.
2. Check the lubricating oil level in the compressor.
3. Start the compressor by switching on the motor.

4. The slow increase of the pressure inside the air reservoir in observed.
5. Maintain the required pressure by slowly operating the discharge valve (open/close). (Note there may be slight variations in the pressure readings since it is a dynamic process and the reservoir will be filled continuously till the cut-off.)
6. Now note down the following readings in the respective units,

   Speed of the compressor. Manometer readings.
   Delivery pressure. Temperatures.
   Energy meter reading.
7. Repeat the experiment for different delivery pressures.
8. Once the set of readings are taken switch of the compressor.
9. The air stored in the tank is discharged. Be careful while doing so, because the compressed air passing through the small area also acts as a air jet which may damage you or your surroundings.
10. Repeat the above two steps after every experiment.

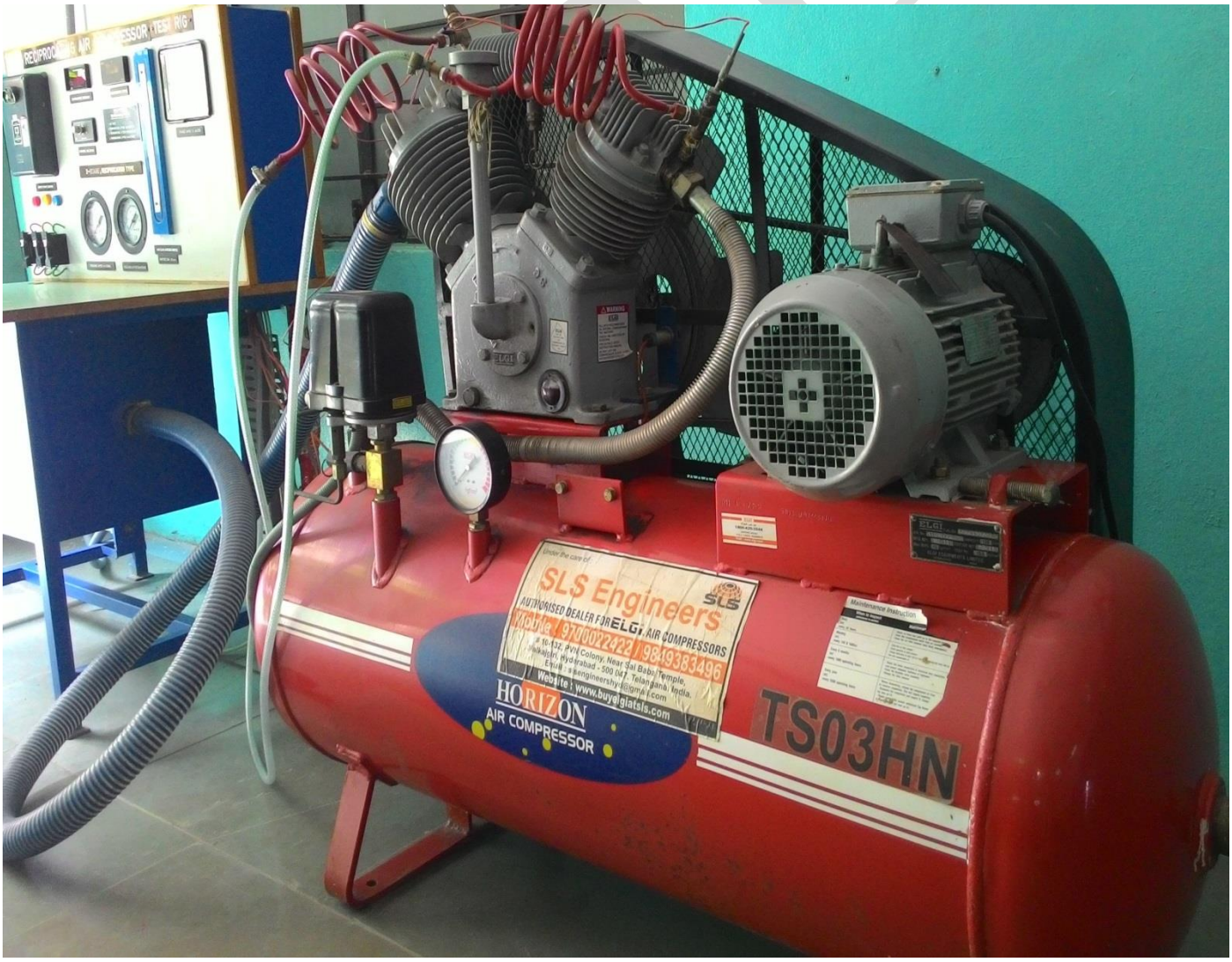

**Volumetric Efficiency of a Reciprocating Air Compressor**

## OBSERVATIONS:

| Sl. No. | Compressor Speed, rpm | Delivery Pressure, 'P' kg/cm² | Manometer Reading | | | Time for 'n' revolutions of energy meter, 'T' sec |
|---|---|---|---|---|---|---|
| | | | $h_1$ cm | $h_2$ cm | $h_w$ = (h1~h2) | |
| | | | | | | |
| | | | | | | |
| | | | | | | |
| | | | | | | |
| | | | | | | |
| | | | | | | |

## CALCULATIONS:

1. Air head causing flow,ha

   Manometer Head Ha =( $h_1$-$h_2$) x $\frac{\rho w}{\rho a}$ m

   $\rho_w$=1000kg/m$^3$

   $\rho_a$=1.293 kg/m$^3$, $h_1$ and $h_2$ in m

2. Actual vol. of air compressed at RTP,

   Where,

   **$h_a$**is air head causing the flow in **m** of air.

   $C_d$ = coefficient of discharge of orifice = 0.62

   a = Area of orifice = $\frac{\pi}{4}$ d $^2$

   Where,

   d = diameter of orifice = 0.02m

3. Theoretical volume of air compressed $Q_{th}$,

   Where,

   **D** is the diameter of the LP cylinder = 0.07m.

   **L** is Stroke Length = 0.085m

   Is speed of the compressor in rpm

4. Input Power, **IP**

**$3600*n*\eta_m$ /(KxT)……..kW**

Where,

n = No. of revolutions of energy meter (Say 5)

K = Energy meter constant revs/kW-hr

T = time for 5 rev. of energy meter in seconds

$\eta_m$ = efficiency of belt transmission = 75%

5. Isothermal Work done,**WD**

**WD = ρa x Qalnr**kW

Where,

$\rho_a$= is the density of the air = 1.293 kg/m$^3$ $Q_a$ = Actual volume of air compressed.

r = Compression ratio

r = Delivery gauge pressure + Atmospheric pressure Atmospheric pressure

Where Atmospheric pressure = 101.325 kPa

**NOTE**: To convert delivery pressure fromkg/cm[ to kPa multiply by 98.1

6. **Volumetric efficiency, ηvol**

$$\eta_{vol} = Qa/Qth \times 100$$

7. **Isothermal efficiency, ηiso**

$$\eta_{iso} = \frac{\text{Isothermal work done}}{IP} \times 100$$

**TABULATIONS:**

| S. No | Head of Air $h_a$, m | Actual volume of air compressed $Q_a$, m$^3$/s | Theoretical vol of air compressed $Q_{th}$, m$^3$/s | Isothermal work done Kw | Iso thermal efficiency $\eta_{iso}$, % | Volumetric Efficiency $\eta_{vol}$,% |
|---|---|---|---|---|---|---|
| | | | | | | |
| | | | | | | |
| | | | | | | |
| | | | | | | |
| | | | | | | |

**GRAPHS TO BE PLOTTED:**

1. Delivery Pressure vs. ηvol
2. Delivery Pressure vs. ηiso

**PRECAUTIONS:**

1. Do not run the blower if supply voltage is less than 380V
2. Check the direction of the motor, if the motor runs in opposite direction change the phase line of the motor to run in appropriate direction.
3. Do not forget to give electrical earth and neutral connections correctly.

**RESULT:**

PRE LAB QUESTIONS:

1.What is the principle of compressor?
2.Differentiate various types of compressors?
3.Explain concept of multi staging?

POST LAB QUESTIONS?

1. Differentiate single stage and multistage compressor?
2. Define isothermal work done?
3.What is isothermal efficiency?

IARE

# EXPERIMENT NO:12

# DIS-ASSEMBLY/ASSEMBLY OF I.C. ENGINE

IARE

**AIM:**

Dismantling and reassembling of a 4 stroke petrol engine.

**Apparatus:**

Spanner set, Work bench, screw driver, spark plug spanner, spark plug cleaner, tray, kerosene oil, cotton waste, hammer, oil can etc.

**Theory:**

In 1878, a British engineer introduced a cycle which could be completed in two strokes of piston rather than four strokes as is the case with the four-stroke cycle engines.

In this engine suction and exhaust strokes are eliminated. Here instead of valves, ports are used. The exhaust gases are driven out from engine cylinder by the fresh charge of fuel entering the cylinder nearly at the end of the working stroke.

A two-stroke petrol engine is generally used in scooters, motor cycles etc. The cylinder L is connected to a closed crank chamber C.C. During the upward stroke of the piston M, the gases in L are compressed and at the same time fresh air and fuel (petrol) mixture enters the crank chamber through the valve.

**Different Parts of I.C. Engine**

Cylinder, Cylinder head, Piston, Piston rings, Gudgeon pin, Connecting rod, Crankshaft, Crank, Engine bearing, Crank case, Flywheel etc.

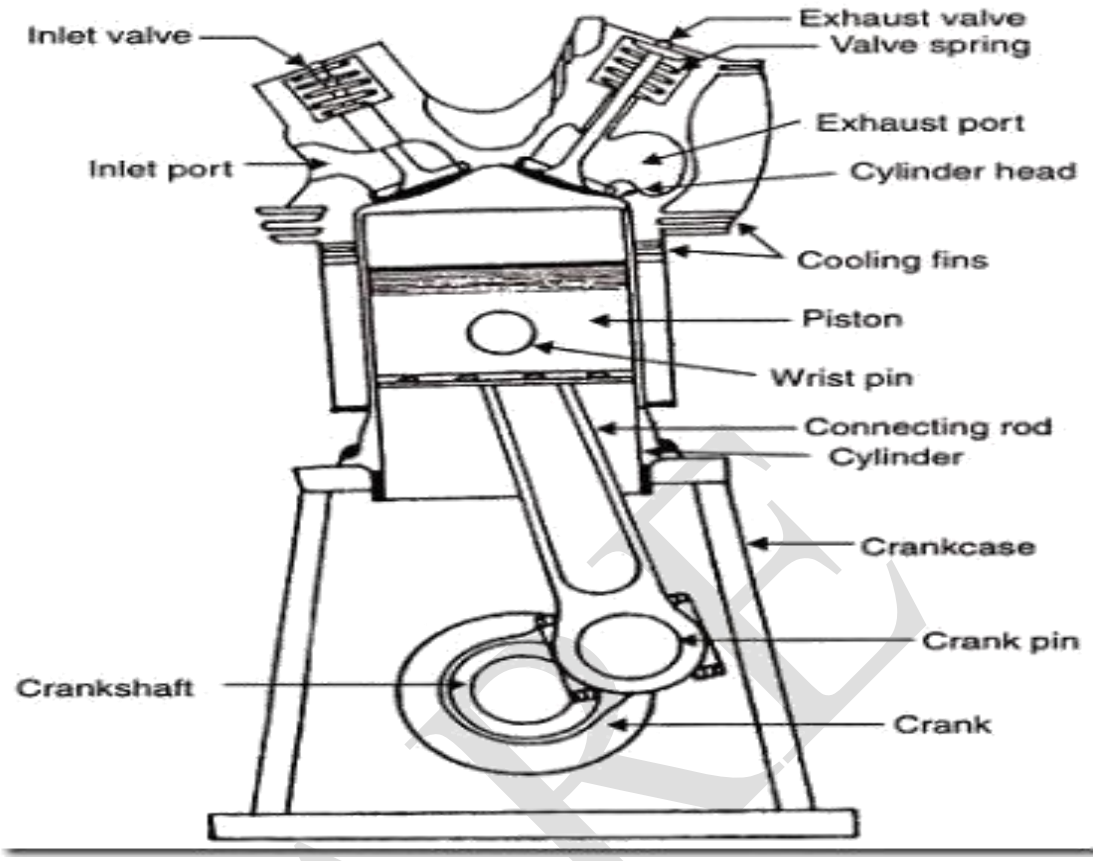

**Parts of a 2 Stroke Petrol Engine**

**Cylinder Head**

Also referred to as the top end, the cylinder head houses the pistons, valves, rocker arms and camshafts.

**Valves**

A pair of valves, used for controlling fuel intake and exhaust, is controlled by a set of fingers on the camshaft called lobes. As the intake valve opens, a mixture of fuel and air from the carburetor is pulled into the cylinder. The exhaust valve expels the spent air/fuel mixture after combustion.

IARE

Inlet valve
Exhaust valve
Valve spring
Exhaust port
Inlet port
Cylinder head
Cooling fins
Piston
Wrist pin
Connecting rod
Cylinder
Crankcase
Crank pin
Crankshaft
Crank

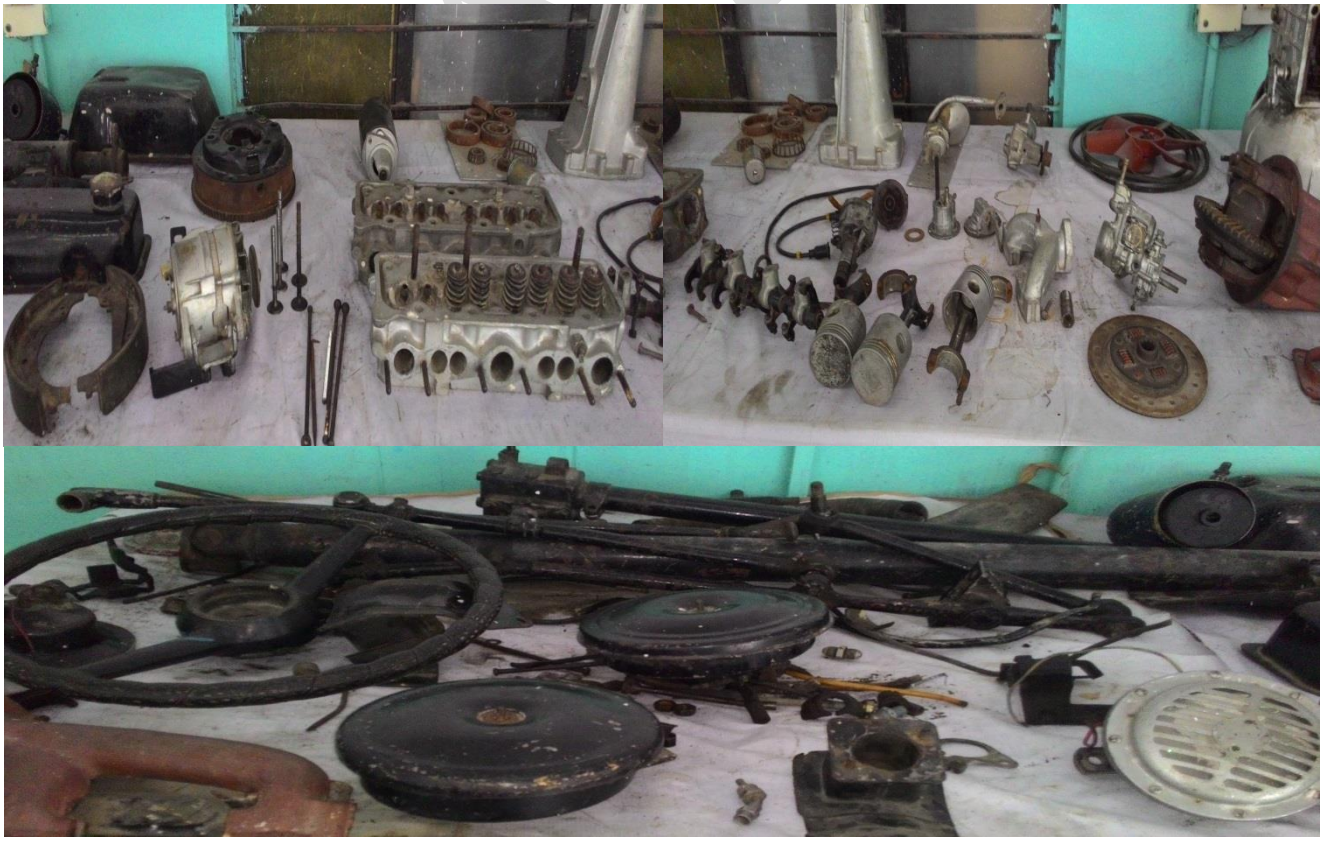

**Dis-Assembly/Assembly of I.C. Engine**

**Camshaft**

Usually chain or gear-driven, the camshaft spins, using its lobes to actuate the rocker arms. These open the intake and exhaust valves at preset intervals.

**The Piston**

The piston travels up and down within the cylinder and compresses the air/fuel mixture to be ignited by a spark plug. The combustive force propels the piston downward. The piston is attached to a connecting rod by a wrist pin.

**Piston rings**:

These are circular rings which seal the gaps made between the piston and the cylinder, their object being to prevent gas escaping and to control the amount of lubricant which is allowed to reach the top of the cylinder.

**Gudgeon-pin**:

This pin transfers the thrust from the piston to the connecting-rod small-end while permitting the rod to rock to and fro as the crankshaft rotates.

**Connecting-rod:**

This acts as both a strut and a tie link-rod. It transmits the linear pressure impulses acting on the piston to the crankshaft big-end journal, where theyare converted into turning-effort.

**Crankshaft**

The crankshaft is made up of a left and right flywheel connected to the piston's connecting rod by a crank pin, which rotates to create the piston's up-and-down motion. The cam chain sprocket is mounted on the crankshaft, which controls the chain that drives the camshaft.

**The CARBURETTOR**

The carburetor is the control for the engine. It feeds the engine with a mixture of air and petrol in a controlled volume that determines the speed, acceleration and deceleration of the engine. The carburetor is controlled by a slide connected to the throttle cable from the handlebar twist grip which adjusts the volume of air drawn into the engine.

**Procedure:**

1) Dismantle the following system

a) Fuel supply system

b) Electrical system

2) Remove the spark plug from the cylinder head.
3) Remove the cylinder head nut and bolts.
4) Separate the cylinder head from the engine block.
5) Remove the carburetor from the engine.
6) Open the crank case.
7) Remove piston rings from the piston.
8) Clean the combustion chamber.
9) Reassemble the components vice versa.

**Precautions:**

* Don't use loose handle of hammer.
* Care must be taken while removing the components.

**Result:**

A 2 – stroke petrol engine has been dismantled and reassembled.

PRE LAB QUESTIONS:

1.List the various components of IC Engine?
2.Describe different materials used for different components?
3.What is the function of carburetor?

POST LAB QUESTIONS:

1.Identifying the different components in IC Engine?
2.Explain working of different parts?

IARE

# EXPERIMENT NO:13

# STUDY OF BOILERS

IARE

## STUDY OF BABCOCK-WILCOX BOILER

**Aim:** To study Babcock-Wilcox boiler.

**Theory**: Evaporating the water at appropriate temperatures and pressures in boilers does the generation of steam. A boiler is defined as a set of units, combined together consisting of an apparatus for producing and recovering heat by igniting certain fuel, together with arrangement for transferring heat so as to make it available to water, which could be heated and vaporized to steam form. One of the important types of boilers is Babcock-Wilcox boiler.

**Observation**: In thermal powerhouses, Babcock Wilcox boilers degeneration of steam in large quantities.

The boiler consists essentially of three parts.

1. **A number of inclined water tubes**: They extend all over the furnace.Water circulates through them and is heated.
2. **A horizontal stream and water drum**: Here steam separate from thewater which is kept circulating through the tubes and drum.
3. **Combustion chambers**: The whole of space where water tubes are laid is divided into three separate chambers, connected to each other so that hot gases pass from one to the other and give out heat in each chamber gradually. Thus the first chamber is the hottest and the last one is at the lowest temperature. All of these constituents have been shown as in fig.

The Water tubes 76.2 to 109 mm in diameter are connected with each other and with the drum by vertical passages at each end called **Headers**. Tubes are inclined in such a way that they slope down towards theback. The rear header is called the **down-take header** and the front header is called the **uptake header** has been represented in the fig as DC and VH respectively.

Whole of the assembly of tubes is hung along with the drum in a room made of masonry work, lined with fire bricks. This room is divided into **threecompartments A, B, and C** as shown in fig, so that first of all, the hotgases rise in A and go down in B, again rises up in C, and then the led to the chimney through the smoke chamber C. A **mud collector M** is attached to the rear and lowest point of the boiler into which the sediment i.e. suspended impurities of water are collected due to gravity, during its passage through the down take header.

Below the front uptake header is situated the grate of the furnace,

either automatically or manually fired depending upon the size of the boiler. The direction of hot gases is maintained upwards by the **baffles L.**

In the steam and water drum the steam is separated from the water and the remaining water travels to the back end of the drum and descends through the down take header where it is subjected to the action of fire of which the temperature goes on increasing towards the uptake header. Then it enters the drum where the separation occurs and similar process continuous further.

For the purpose of super heating the stream addition sets of **tubesof U-shape** fixed horizontally, are fitted in the chamber between the watertubes and the drum. The steam passes from the steam face of the drum downwards into the super heater entering at its upper part, and spreads towards the bottom .Finally the steam enters the **water box W,** at the bottom in a super-heated condition from where it is taken out through the outlet pipes.

The boiler is fitted with the usual mountings like **main stop valve M, safety valve S, and feed valve F,** and **pressure gauge P.**

Main stop valve is used to regulate flow of steam from the boiler, to steam pipe or from one steam one steam pipe to other.

The function of safety valve is used to safe guard the boiler from the hazard of pressures higher than the design value. They automatically discharge steam from the boiler if inside pressure exceeds design-specified limit.

Feed check valve is used to control the supply of water to the boiler and to prevent the escaping of water from boiler due to high pressure inside.

Pressure gauge is an instrument, which record the inside pressure of the boiler.

When steam is raised from a cold boiler, an arrangement is provided for flooding the super heater. By this arrangement the super heater is filled with the water up to the level. Any steam is formed while the super heater is flooded is delivered to the drum ultimately when it is raised to the working pressure. Now the water is drained off from the super heater through the cock provided for this purpose, and then steam is let in for super heating purposes.

**Result**: The Babcock – Wilcox boiler is studied.

# STUDY OF LANCASHIRE BOILER

**AIM:**To study Lancashire boiler.

**Theory:** Evaporating the water at appropriate temperatures and pressuresin boilers does the generation of system. A boiler is defined as a set of units, combined together consisting of an apparatus for producing and recovering heat by igniting certain fuel, together with arrangement for transferring heat so as to make it available to water, which could be heated and vaporized to steam form. One of the important types of boilers is Lancashire boiler.

**Observation:** Lancashire boiler has two large diameter tubes called **flues**,through which the hot gases pass. The water filled in the main shell is heated from within around the flues and also from bottom and sides of the shell, with the help of other masonry ducts constructed in the boiler as described below.

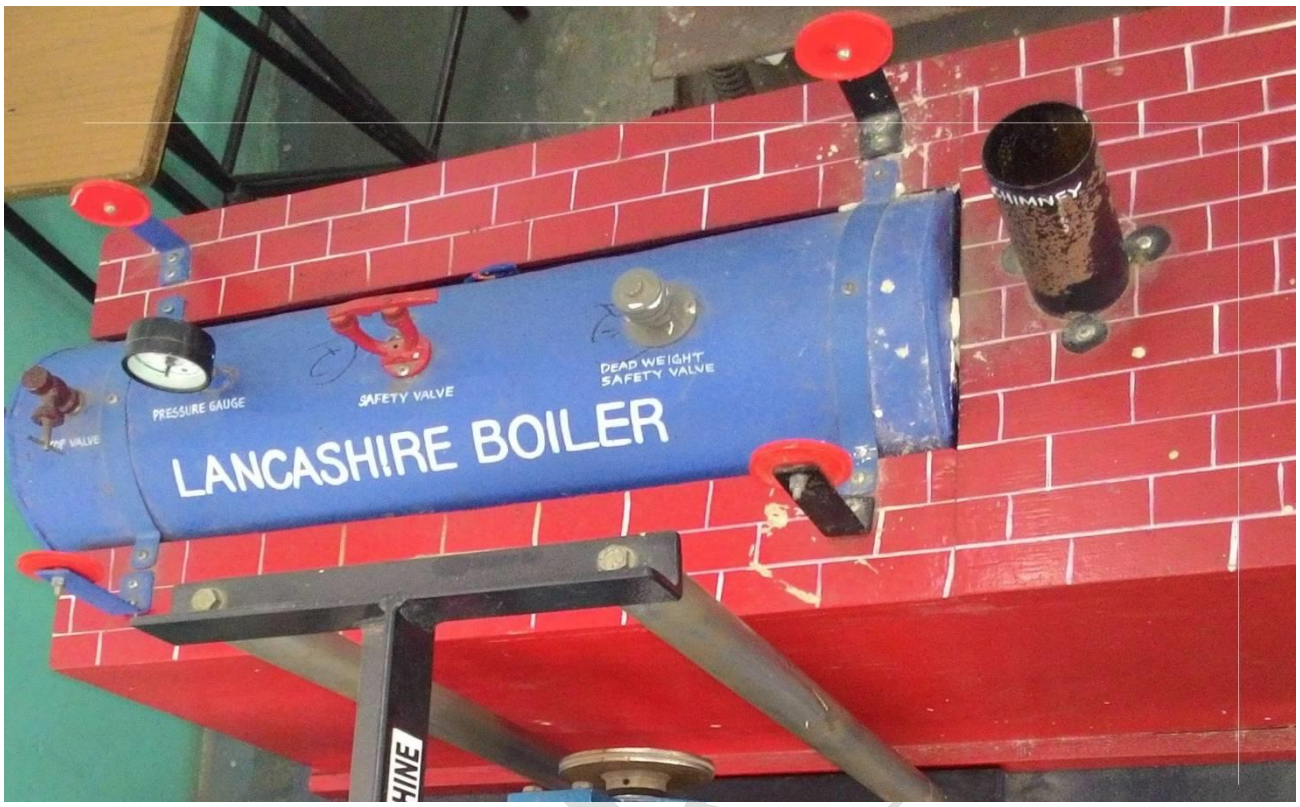

The main boiler shell is of about 1.85 to 2.75 m in diameter and about 8 m long. Two large tubes of 75 to 105 cm diameter pass from end to end through this shell. These are called **flues.** Each flue is proved with a **firedoor**and a **grate** on the front end. The shell is placed in a placed in amasonry structure which forms the external flues through which, also, hot gases pass and thus the boiler shell also forms a part of the heating surface. The whole arrangement of the brickwork and placing of boiler shell and flues is as shown in fig.

SS is the boiler **shell** enclosing the main **flue tubes**. SF is the **side flues** running along the length of the shell and BF is the **bottom flue**.Side and bottom flues are the ducts, which are provided in masonry itself.

The draught in this boiler is produced by chimney. The hot gases starting from the grate travel all along the flues tubes; and thus transmits heat through the surface of the flues. On reaching at the back end of the boiler they go down through a passage, they heat water through the lower portion of the main water shell. On reaching again at front end they bifurcate to the side flues and travel in the forward direction till finally they reach in the smoke chamber from where they pass onto chimney.

During passage through the side flues also they provide heat to the water through a part of the main shell. Thus it will be seen that sufficient amount of area is provided as heating surface by the flue tubes and by a large portion of the shell

Operating the dampers L placed at the exit of the flues may regulate the flow of the gases. Suitable firebricks line the flues. The boiler is equipped with suitable

**Study of Lancashire Boiler**

Firebricks line the flues. The boiler is equipped with suitable mountings and accessories.

There is a special advantage possessed by such types of boilers. The products of combustion are carried through the bottom flues only after they have passed through the main flue tubes, hence the hottest portion does not lie in the bottom of the boiler, where the sediment contained in water as impurities is likely to fall. Therefore there are less chances of unduly heating the plates at the bottom due to these sediments.

**Result**: The Lancashire boiler is studied.

PRE LAB QUESTIONS:

1.What is the function of boiler?

2.What are the different types of boilers?

3.Explain the terms used for boilers?

4.Differentiate water tube and fire tube boilers?

POST LAB QUESTIONS:

1.Explain the working principles of various boilers?

2.Advantages of high pressure boilers?

IARE